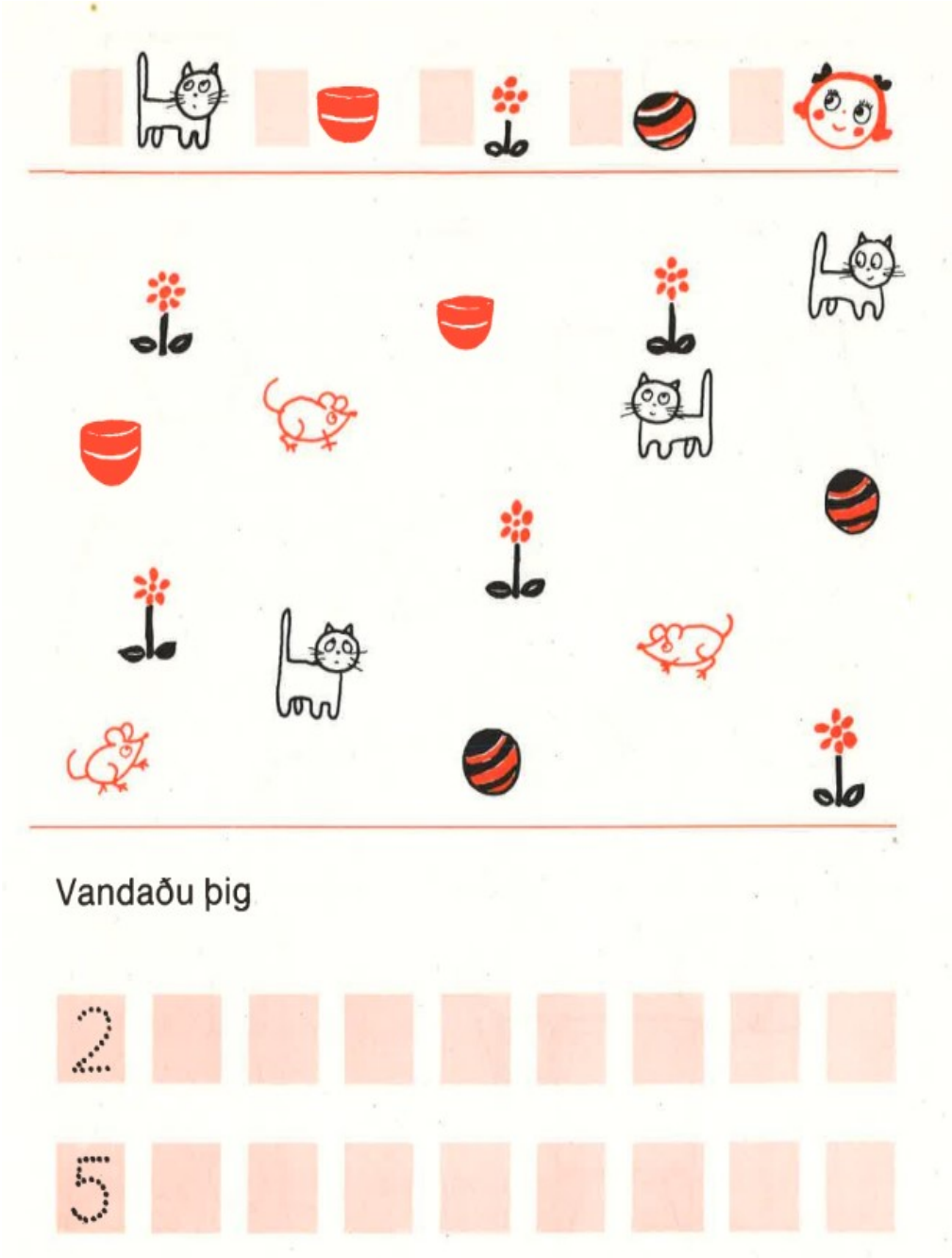

Stærðfræði

Satt, ósatt, talning og skrift

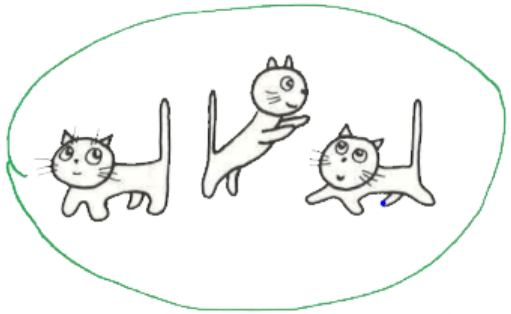

S eða ó

2

3

5

Nafn: _____

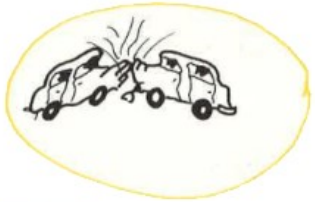

S eða ó

2 4 3 1

1 3 0 5

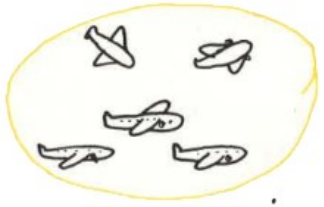

2 5 4 3

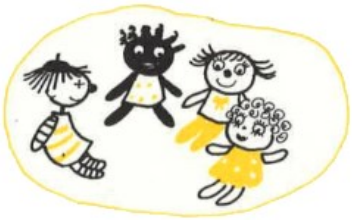

0 1 4 2

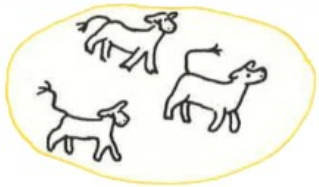

3 5 2 4

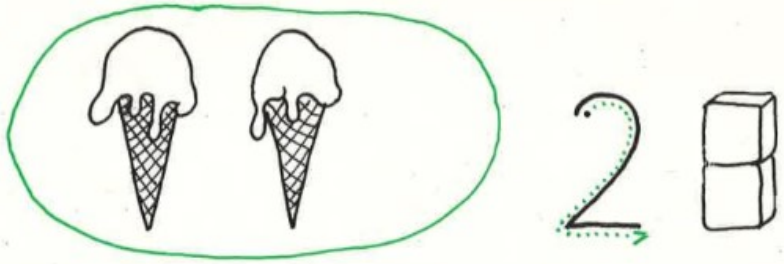

Vandaðu þig

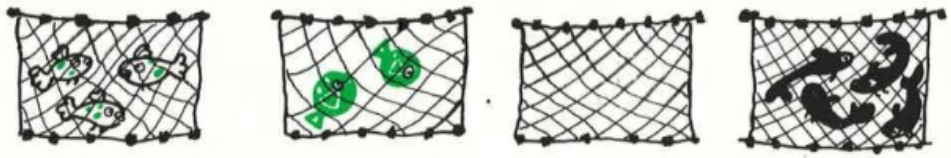

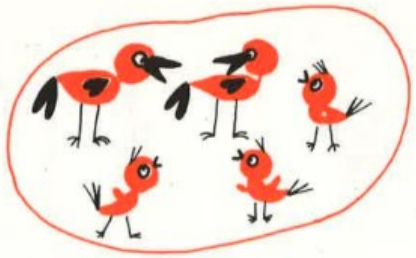

Hve margir fiskar eru í hverju neti?

5

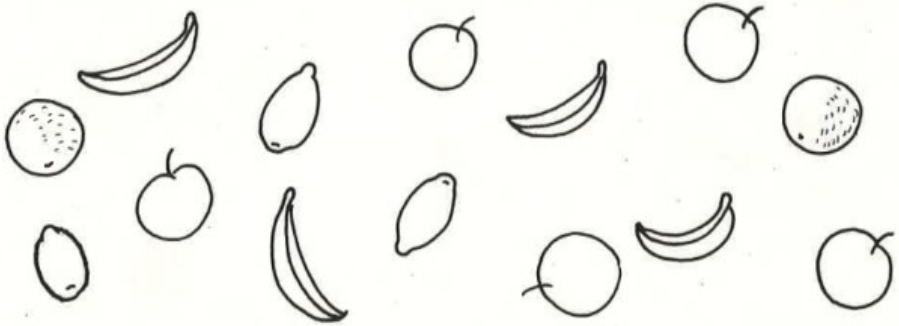

Vandaðu þig

5 5

Litaðu 3 5 2 1

Vandaðu þig

0 0

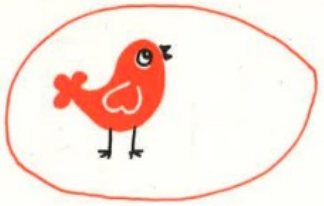

1

Vandaðu þig

1 1

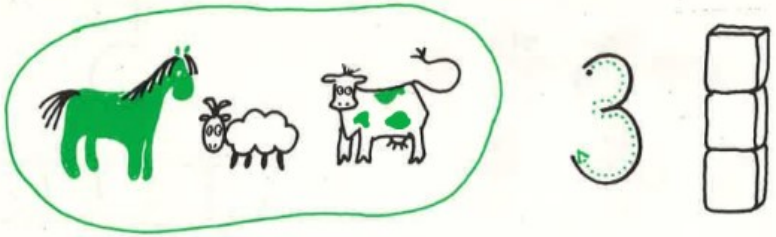

3

Vandaðu þig

3 3

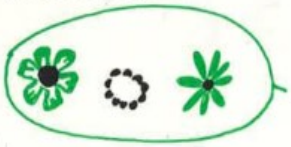

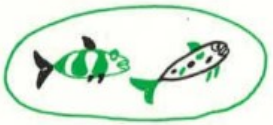

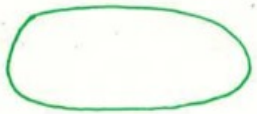

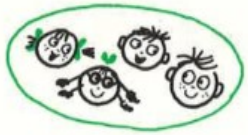

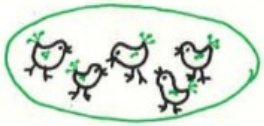

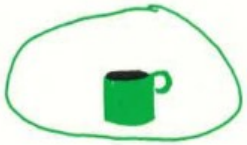

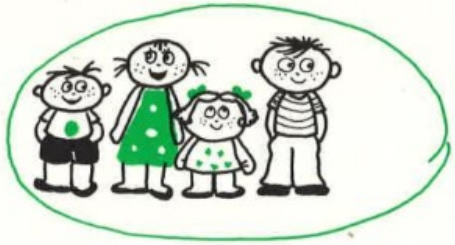

Paraðu saman

5
3
2
4
0
1

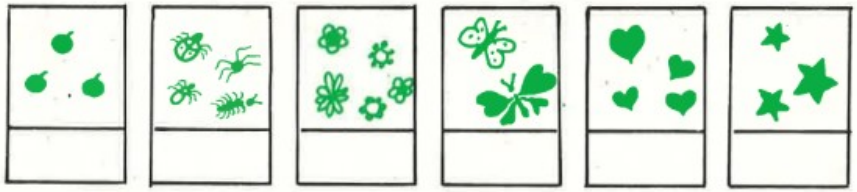

4

Vandaðu þig

4 4

Hér eru fjögur stök S eða Ó

Finndu regluna og teiknaðu áfram

△ ○ ○ △