Stærðfræði
Talning

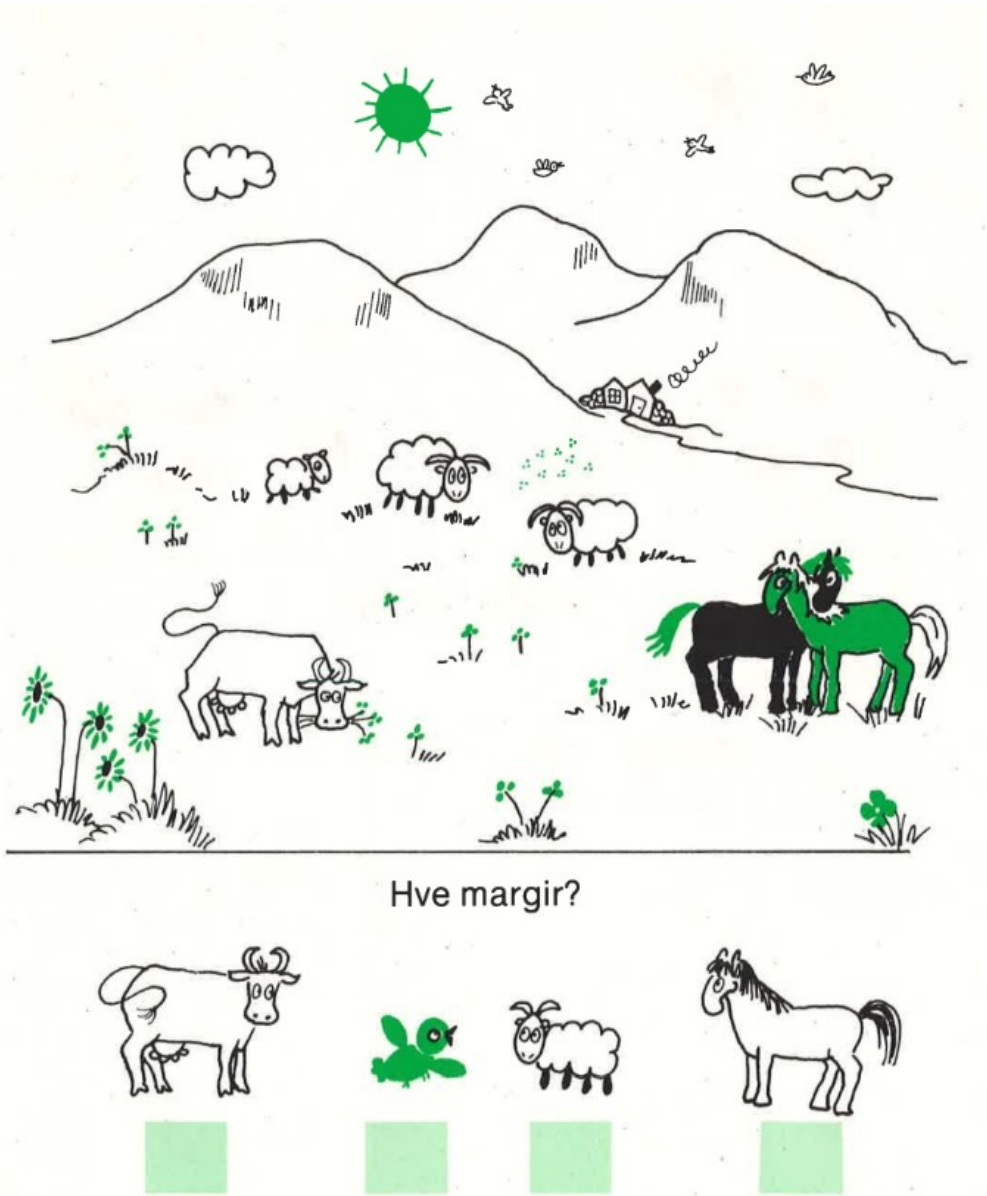

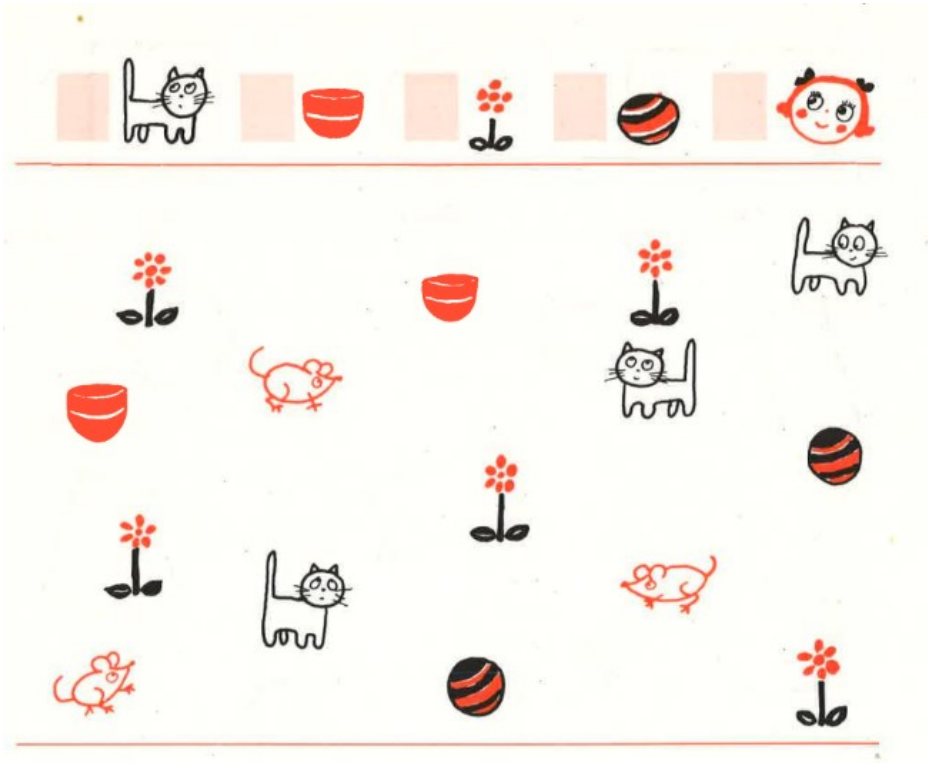

Nafn: _____

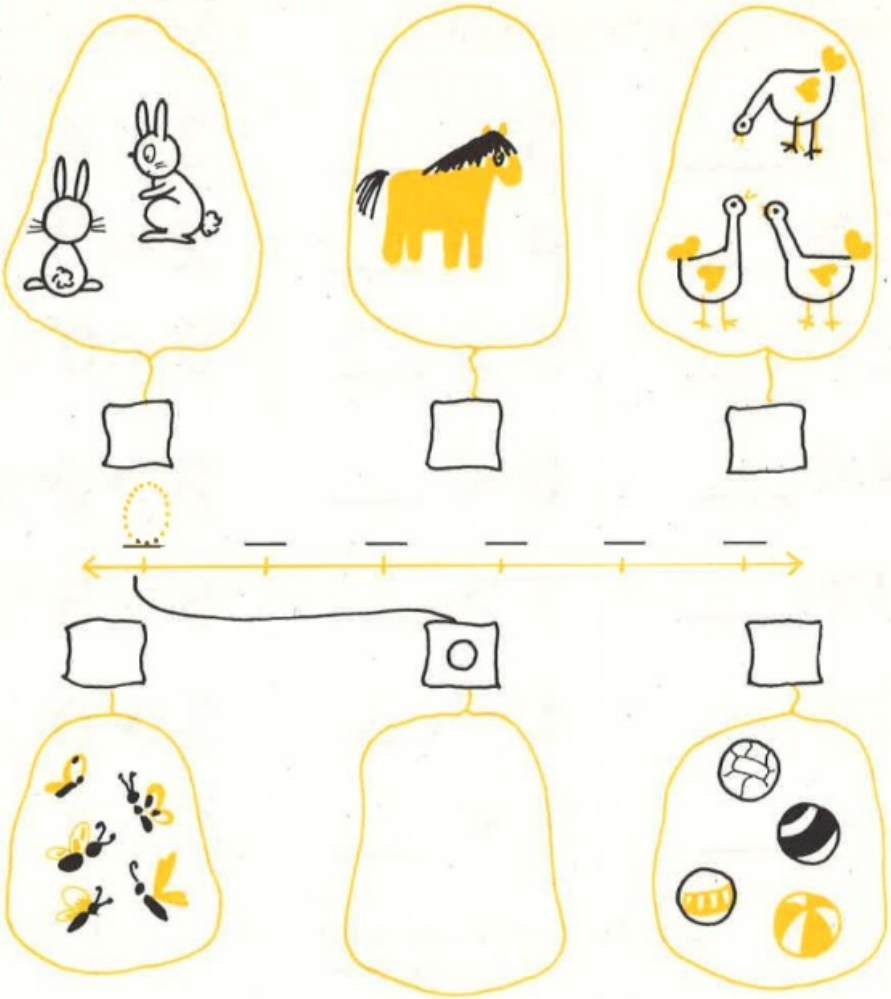

Talnalína

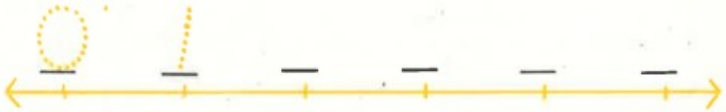

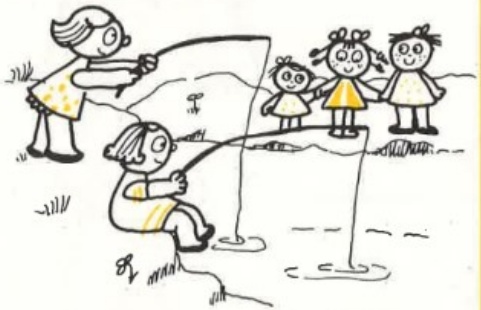

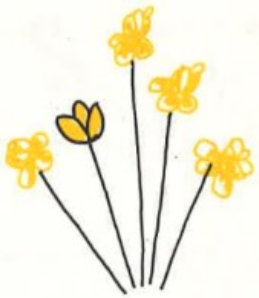

___ telpur veiða

___ telpur horfa á

___ börn á myndinni

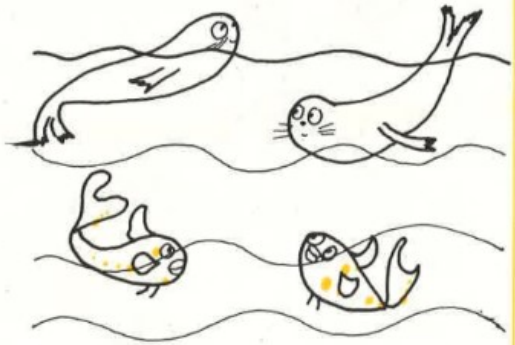

___ rósir

___ túlípani

___ blóm

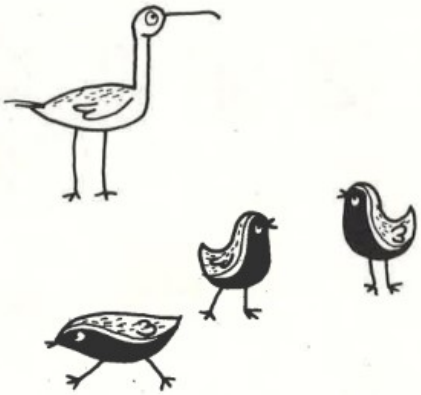

___ fiskar

___ selir

___ dýr

___ spói

___ lóur

___ fuglar

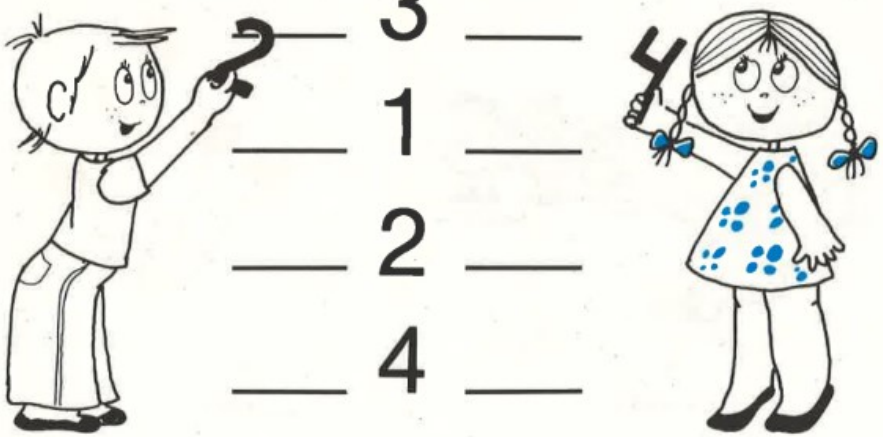

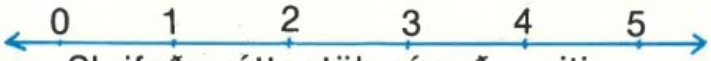

Skrifaðu réttar tölur í auðu reitina

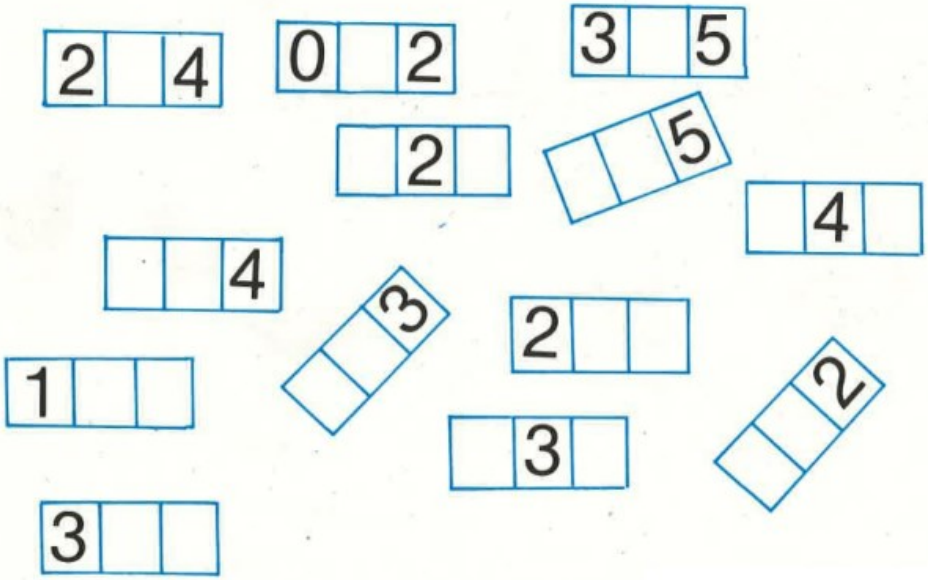

Skráðu fjöldann

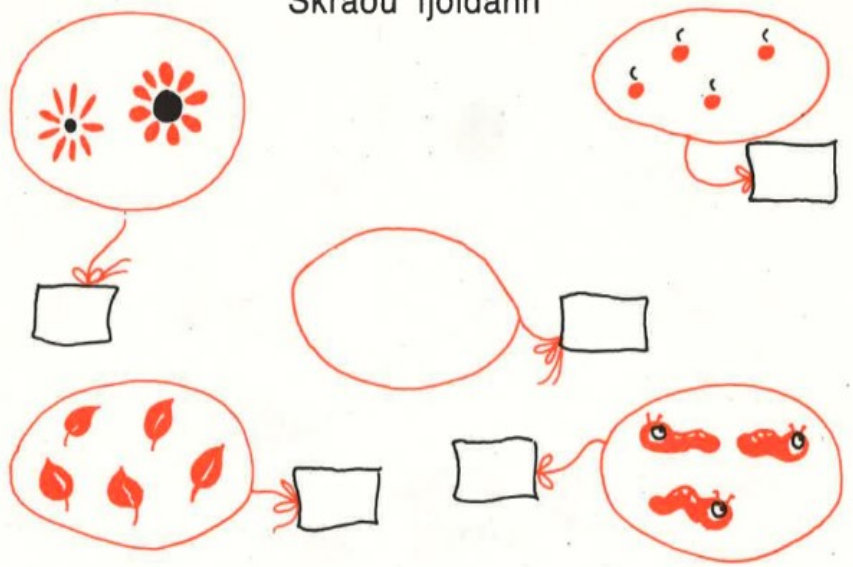

Skráðu fjöldann

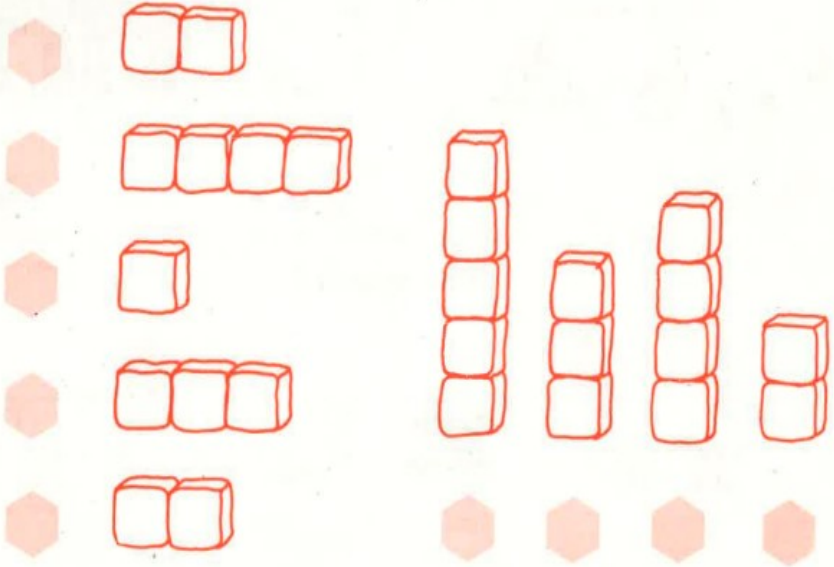

Litaðu svona marga reiti

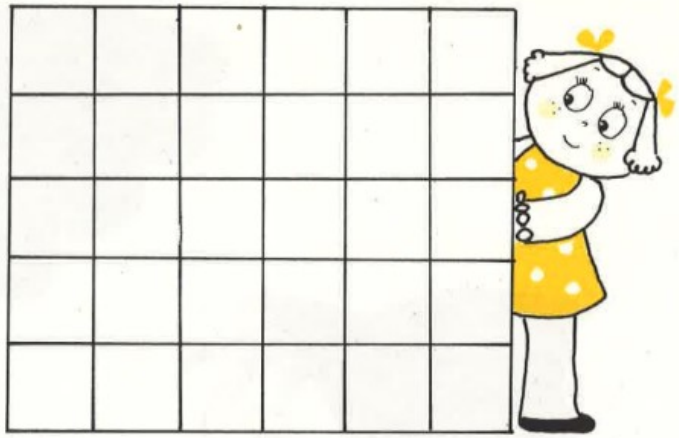

0 1 2 3 4 5

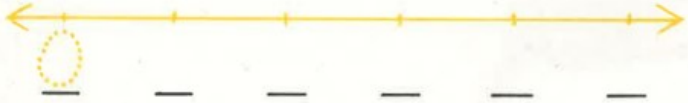

_ _ _ _ _ _

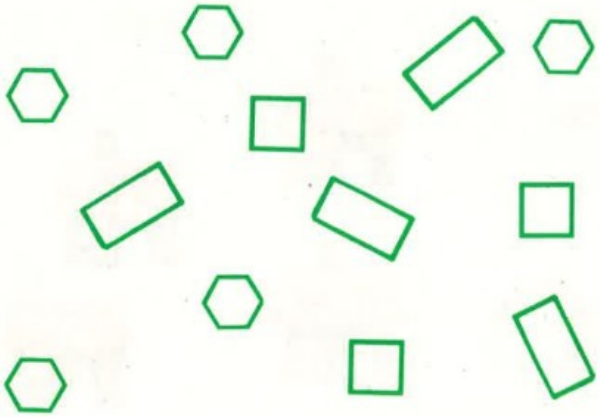

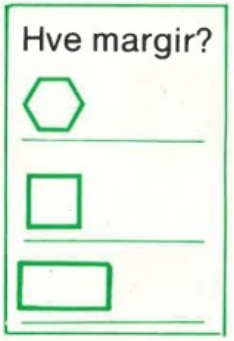

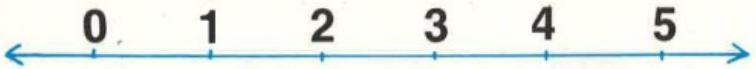

Hve margir?

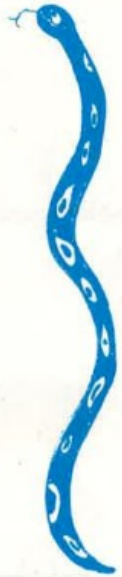

Hvaða tala er næst á eftir? Hvaða tala er næst á undan?

2	___	___	2
0	___	___	5
4	___	___	4
3	___	___	1
1	___	___	3

Talnaröð

	1		3		
		2			5
				4	