Sudoku

☀			☆
✕			
18			

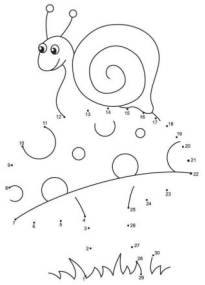

16	19	15	17

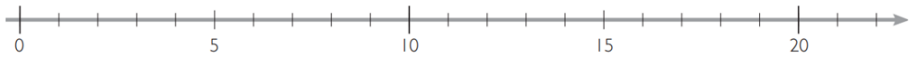

18	13	20

Stærðfræði
11-20

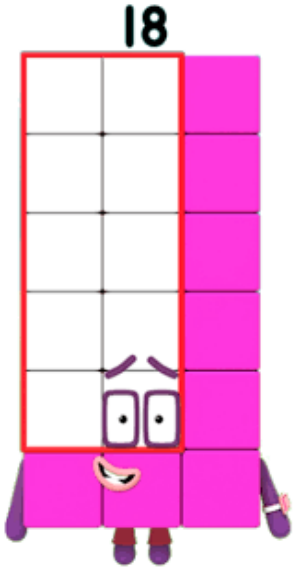

tugur

einingar

Nafn: _____

átján

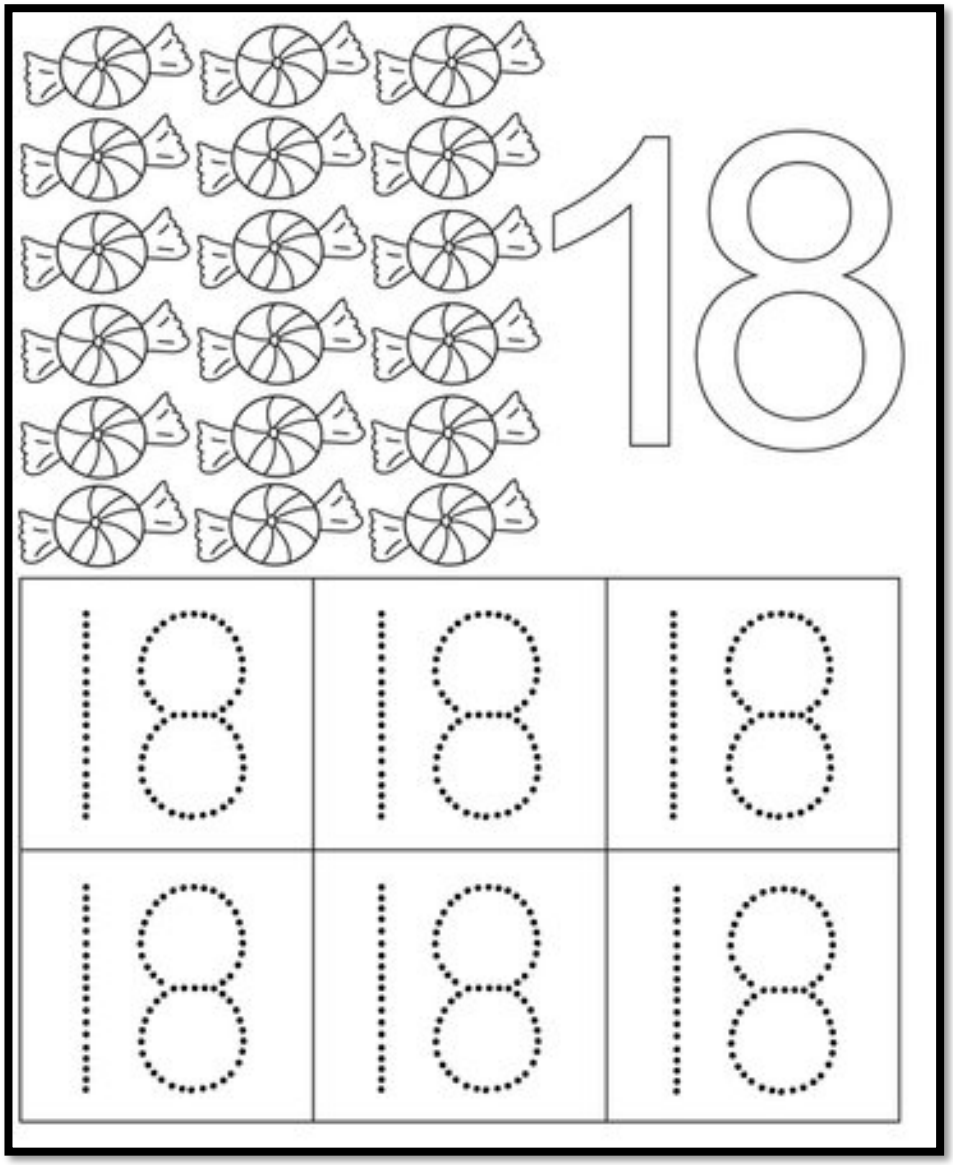

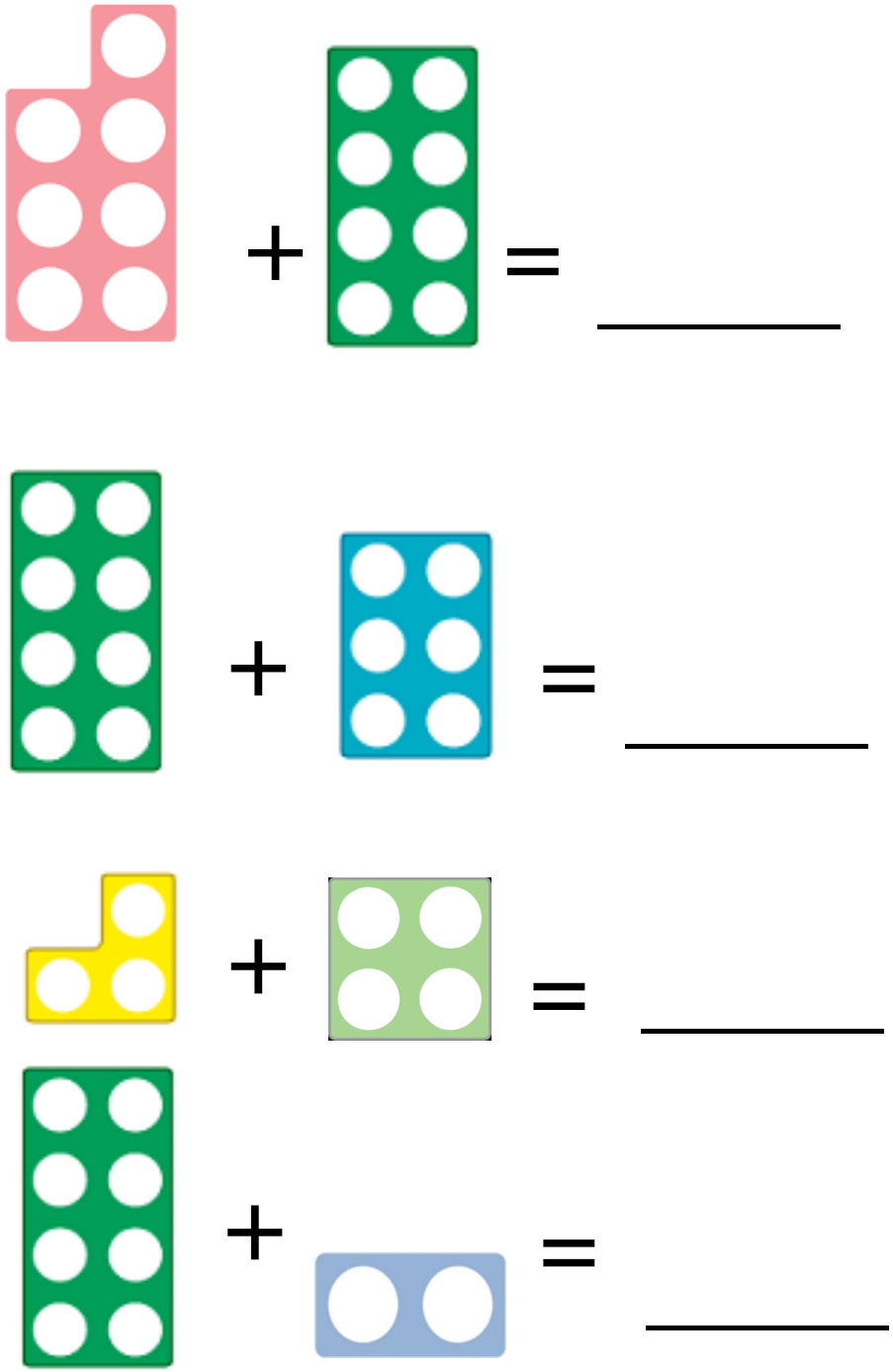

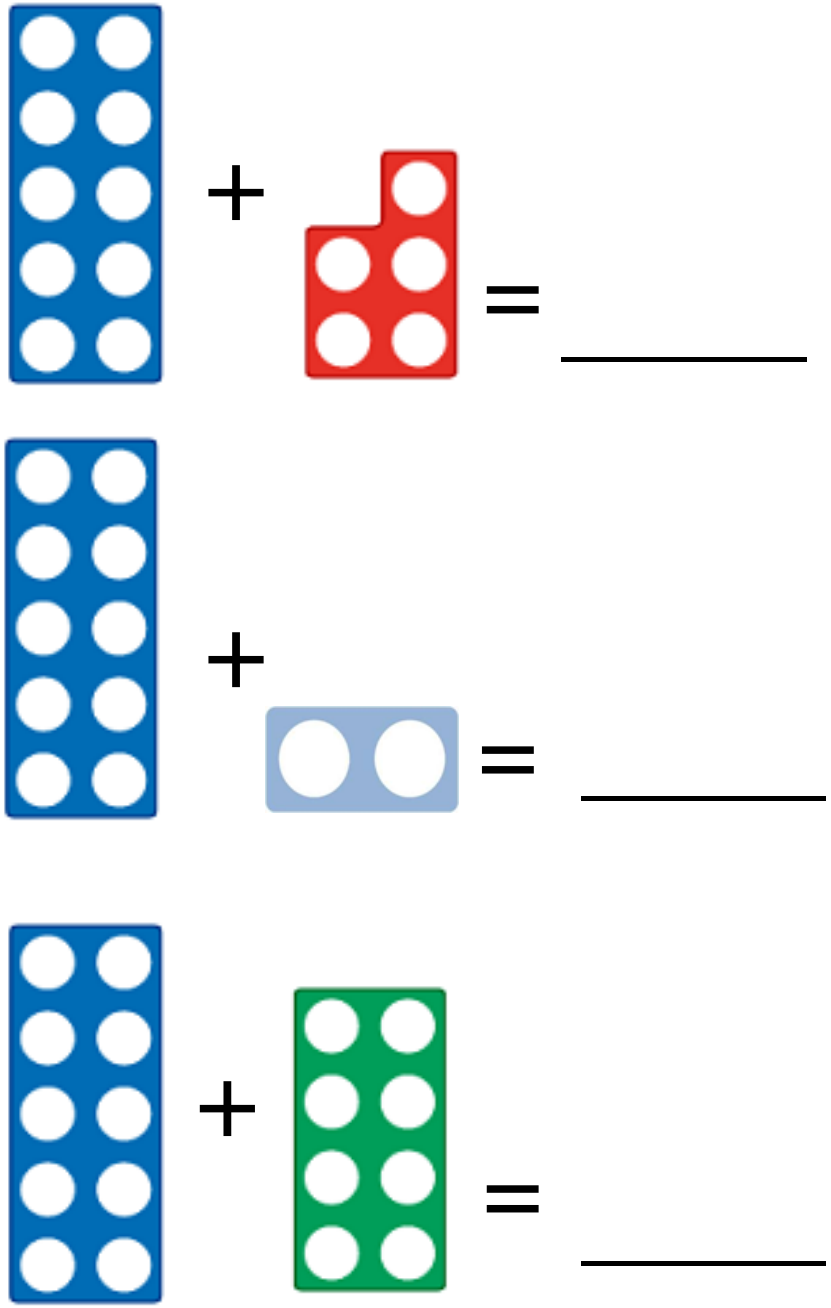

10 + 8 = _____ 9 + 9 = _____

8 + 10 = _____ 5 + 8 = _____

Settu ◯ utan um 18

18		15		20
	19		14	
18		10		18
	16			
15		12		13
	17			
10		14		11
	8			
18		13		18
	11		20	

Settu tölurnar sem vantar

10 ____ 12	17 ____ 19
16 ____ 18	13 ____ 15
12 ____ 14	18 ____ 20
15 ____ 17	14 ____ 16

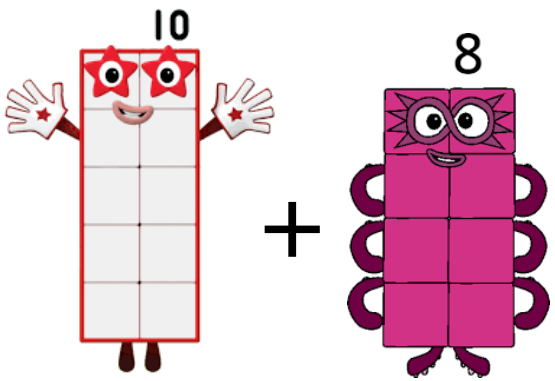

+ = _____

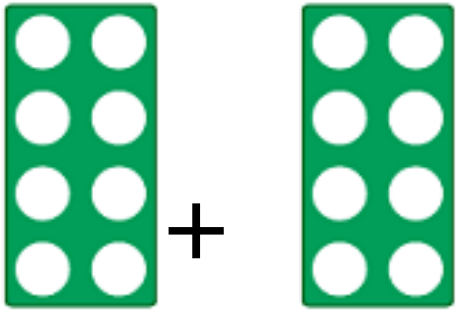

+ = _____

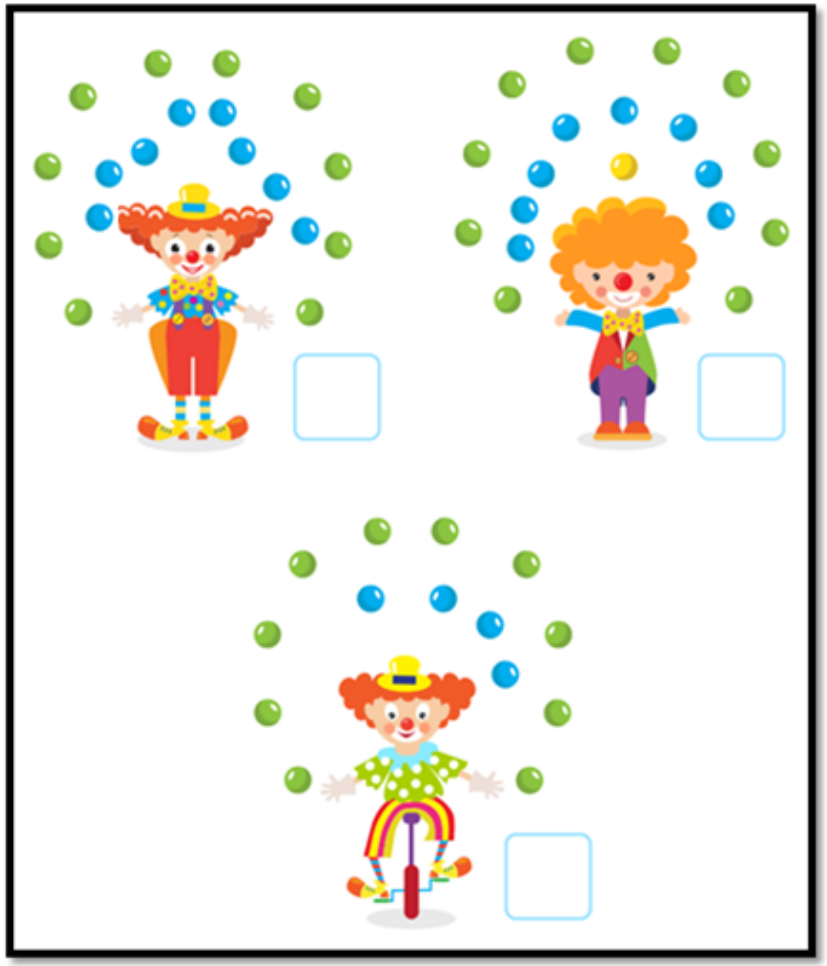