Sudoku

	20	☀	
	✕		☆

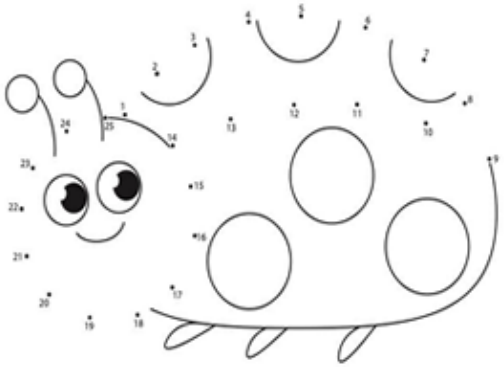

3	11	17	13

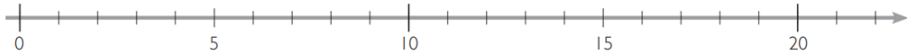

4	14	20	

Stærðfræði
11-20

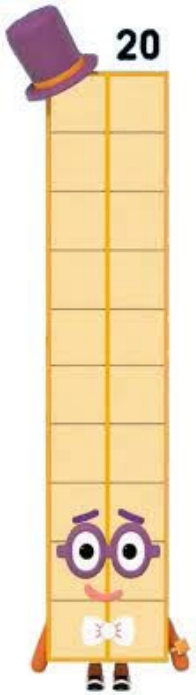

Nafn: _____

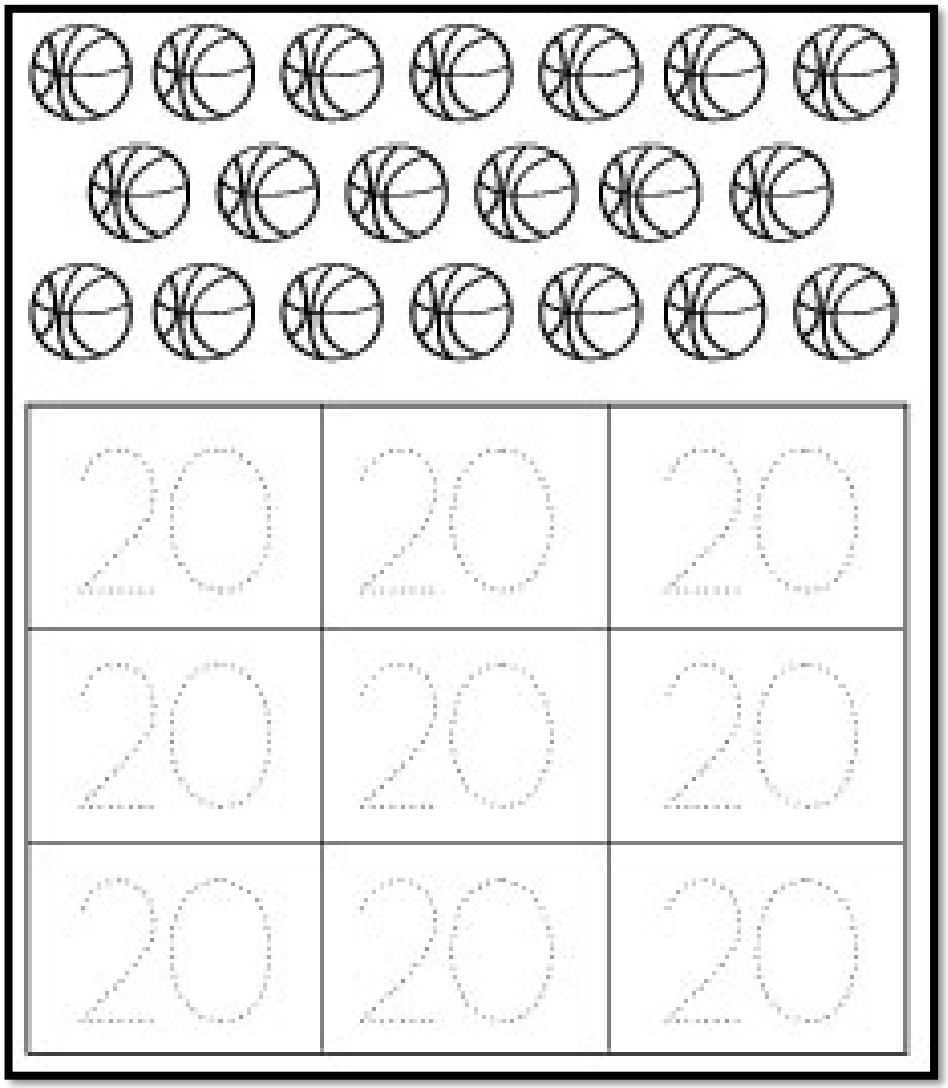

tuttugu

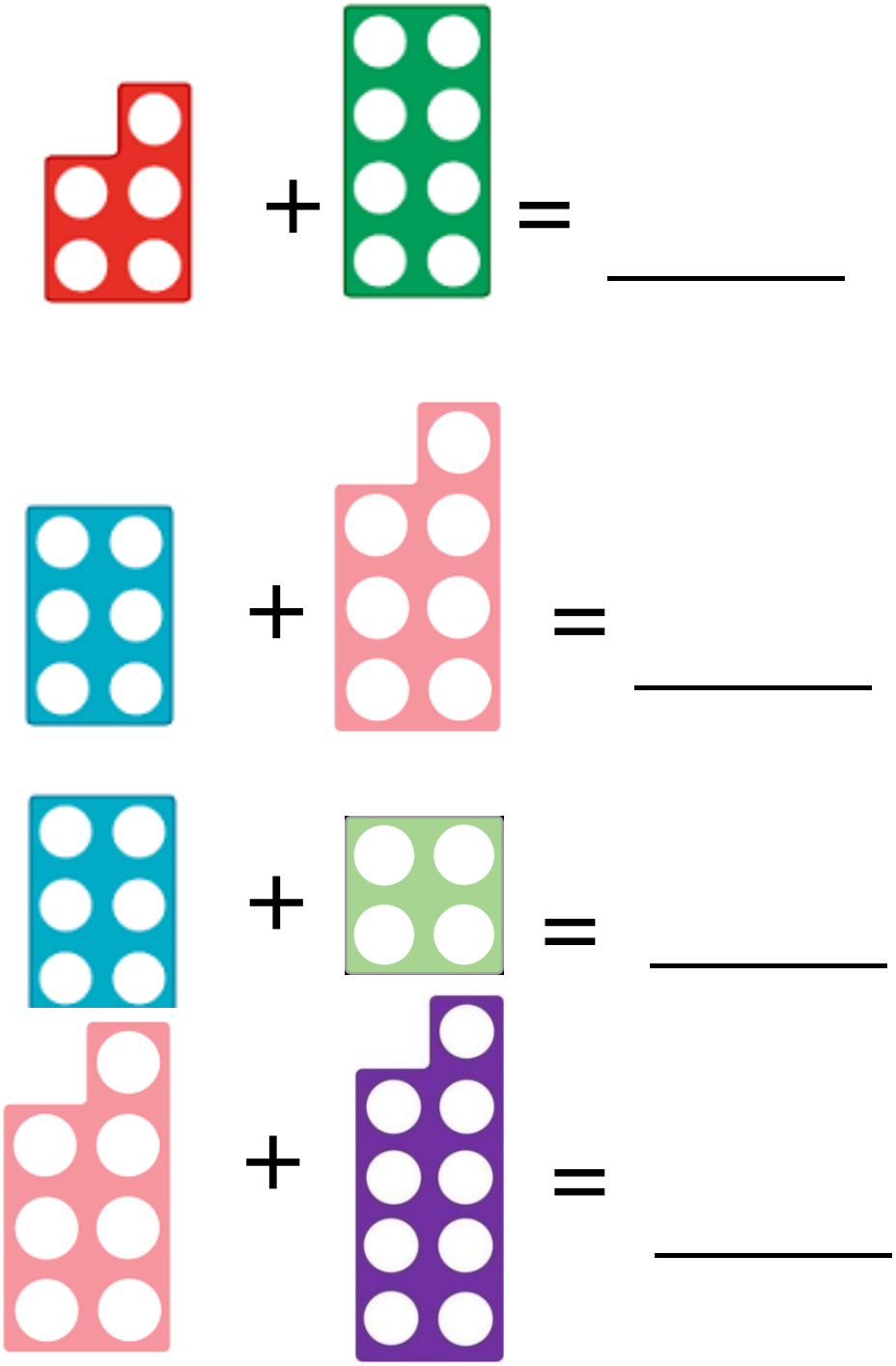

10 + 10 = _____ 7 + 8 = _____

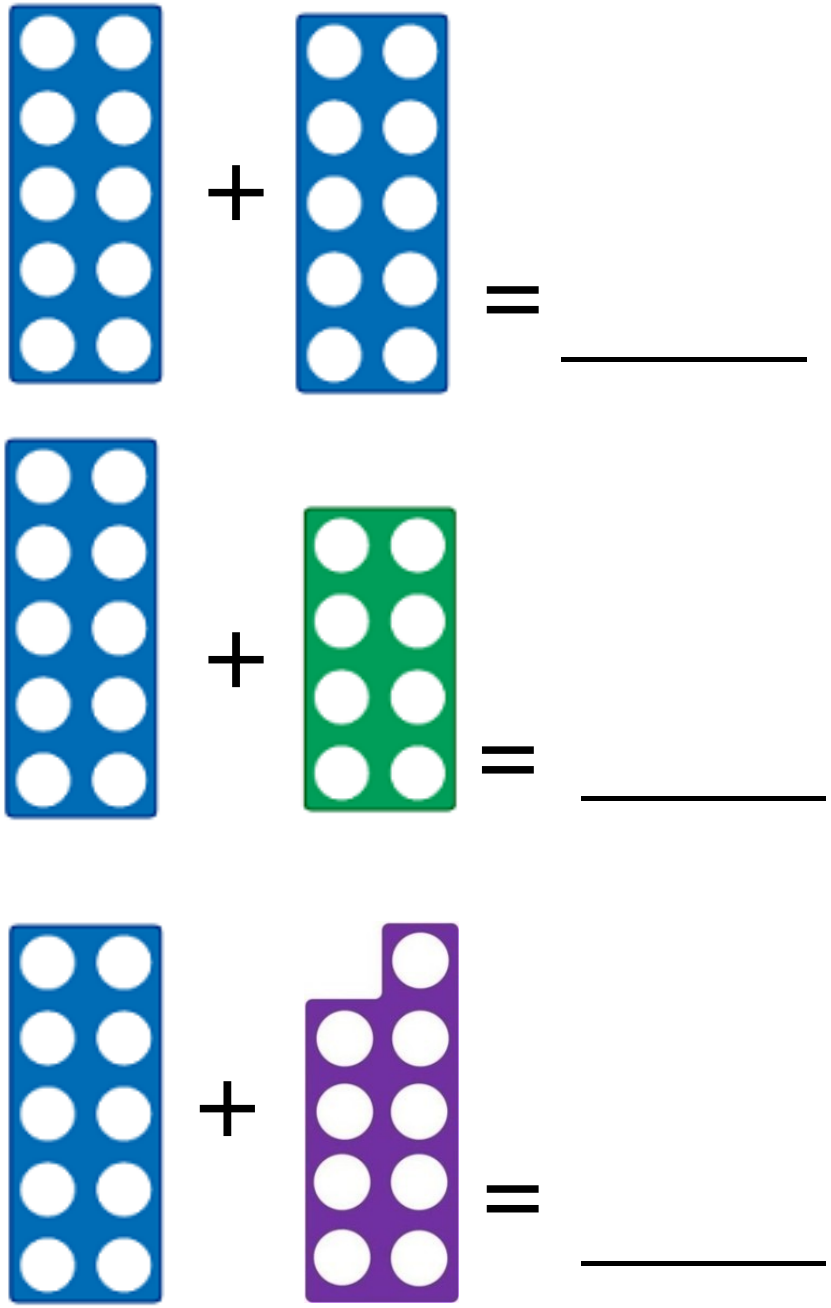

9 + 10 = _____ 9 + 7 = _____

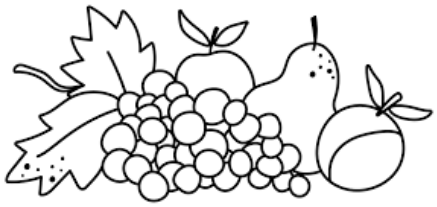

Settu ◯ utan um 20

20				
20	18	15	16	12
11	20	14	20	15
13	10	20	14	20
10	20	12	19	17
13	16	17	11	20

Settu tölurnar sem vantar

	5	
11		13
9		11
	8	
17		19

	18	
	10	
	7	
8		10
	19	

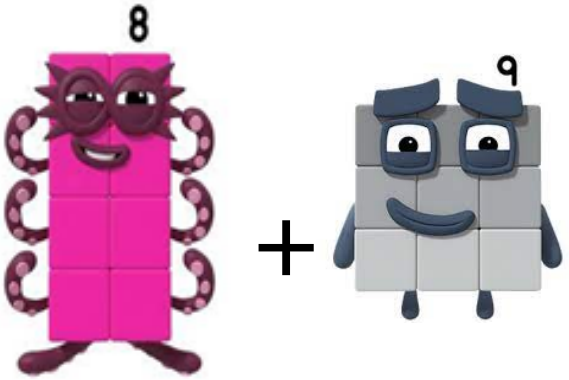

+ =

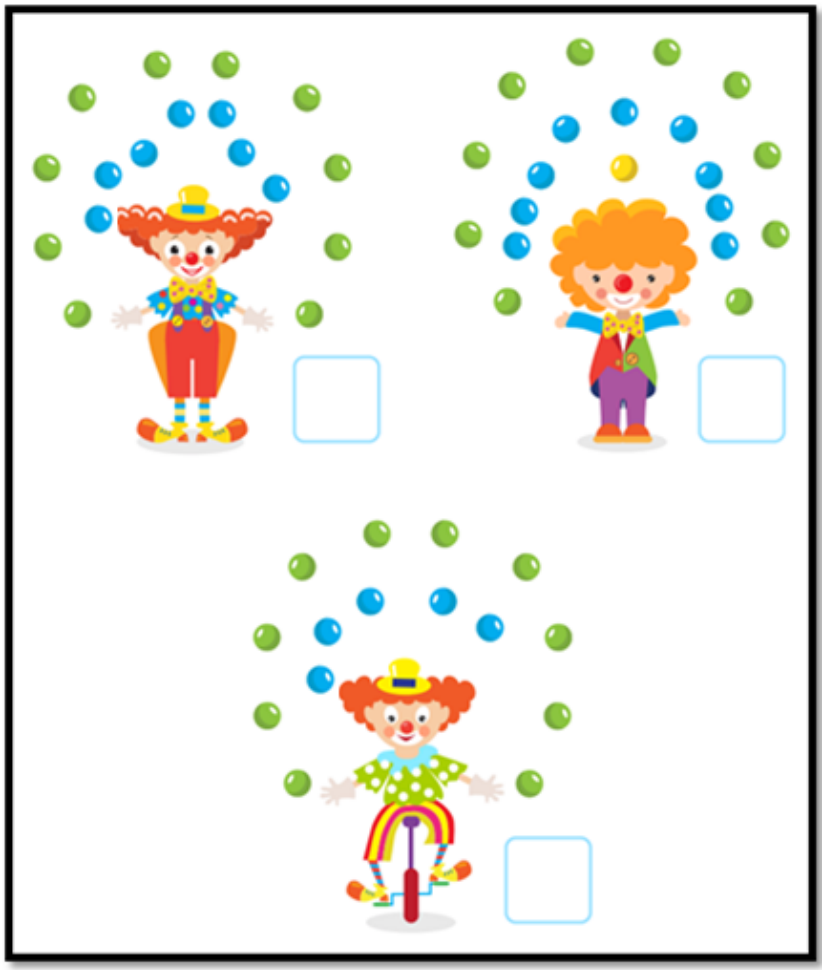

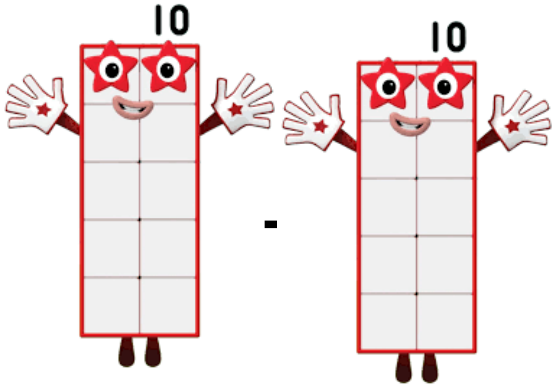

- =