

23 24 25 26 27 28 29 30 31 32 33

Stærðfræði

30



Nafn: _____

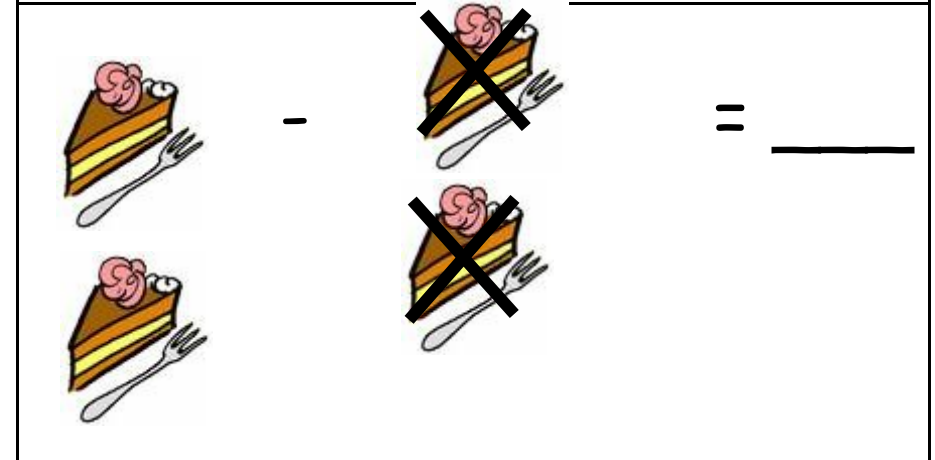


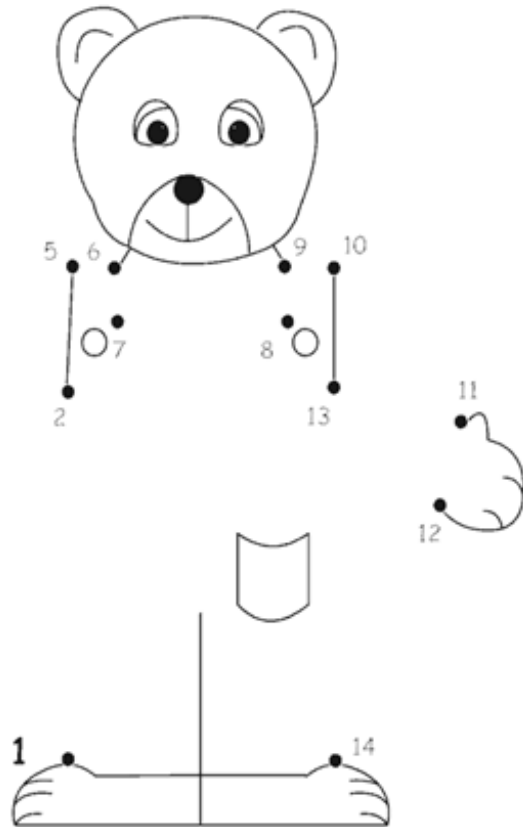
Teiknaðu 1

Teiknaðu 3

Teiknaðu 5

1	3	5	7	9

Ég
elska
stærðfræði



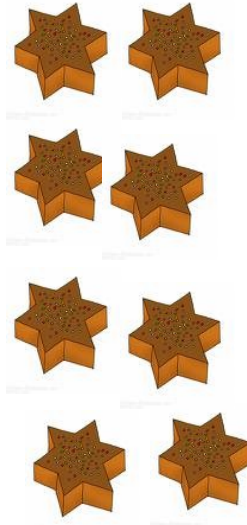
Veiddu 5 piparkökur



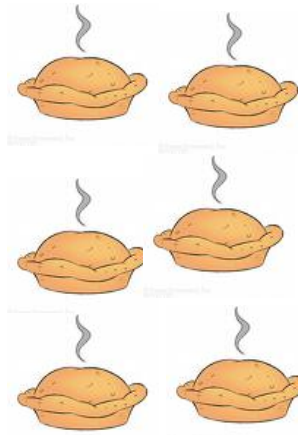
Veiddu 3 kökur



Veiddu 7 múffur



$$8 - 5 = \underline{\quad}$$



$$6 - 3 = \underline{\quad}$$



$$2 - 1 = \underline{\quad}$$