

Stærðfræði

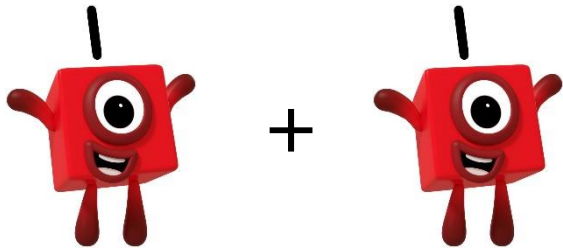



Vinir



Nafn _____

2 - venir

 $1 + 1 = \underline{\hspace{2cm}}$

 $0 + 1 = \underline{\hspace{2cm}}$

0



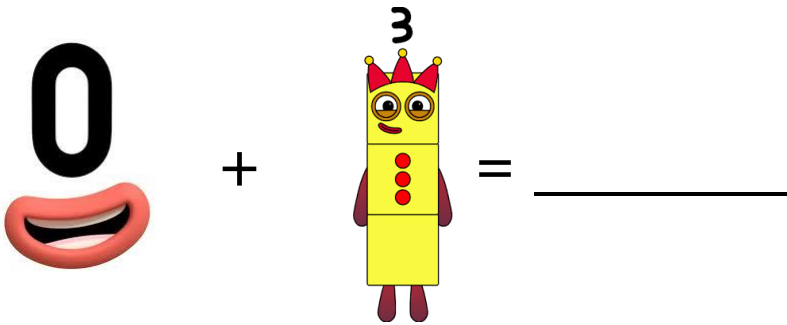
1

2

$0 + 2 = \underline{\hspace{2cm}}$

$1 + 1 = \underline{\hspace{2cm}}$

3 - vinir



3 _____

0 + 3 = _____

1 + 1 + 1 = _____

1 + 2 = _____

4 - vinir

$$0 + 4 = \underline{\hspace{2cm}}$$


$$1 + 1 + 1 + 1 = \underline{\hspace{2cm}}$$






$$1 + 1 = \underline{\hspace{2cm}}$$




$$3 + 1 = \underline{\hspace{2cm}}$$

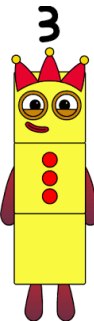

4 _____



5 - vinir

0 +  = _____

 +  +  +  +  + = _____

 +  +  = _____

 +  = _____

 +  = _____

5 _____

6 - vinir

$$0 + \begin{matrix} 6 \\ \text{[purple 2x2 grid]} \end{matrix} = \underline{\hspace{2cm}}$$

$$\begin{matrix} 1 \\ \text{[red 1x1]} \end{matrix} + \begin{matrix} 1 \\ \text{[red 1x1]} \end{matrix} + \begin{matrix} 1 \\ \text{[red 1x1]} \end{matrix} + \begin{matrix} 1 \\ \text{[red 1x1]} \end{matrix} + \begin{matrix} 1 \\ \text{[red 1x1]} \end{matrix} + \begin{matrix} 1 \\ \text{[red 1x1]} \end{matrix} = \underline{\hspace{2cm}}$$

$$\begin{matrix} 1 \\ \text{[red 1x1]} \end{matrix} + \begin{matrix} 5 \\ \text{[blue 1x5 grid]} \end{matrix} = \underline{\hspace{2cm}}$$


$$\begin{matrix} 1 \\ \text{[orange 1x1]} \end{matrix} + \begin{matrix} 4 \\ \text{[green 2x2 grid]} \end{matrix} = \underline{\hspace{2cm}}$$

$$\begin{matrix} 3 \\ \text{[yellow 1x3 grid]} \end{matrix} + \begin{matrix} 3 \\ \text{[yellow 1x3 grid]} \end{matrix} = \underline{\hspace{2cm}}$$



$$5 + 1 = \underline{\hspace{2cm}} \quad 4 + 2 = \underline{\hspace{2cm}}$$



6



7 - vinir

0 +  = _____

 = _____

 +  = _____


 +  = _____

 +  = _____


7 _____

8 - vinir


0 + 8 = _____



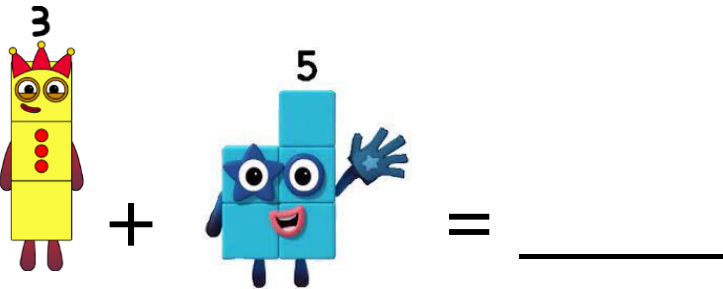
1 + 7 = _____



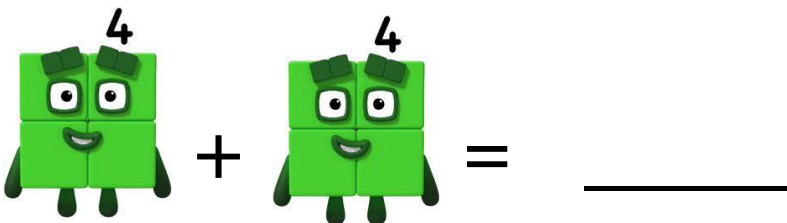
2 + 6 = _____



3 + 5 = _____





4 + 4 = _____





8


9 - vinir

0 +  = _____

1 +  = _____

2 +  = _____

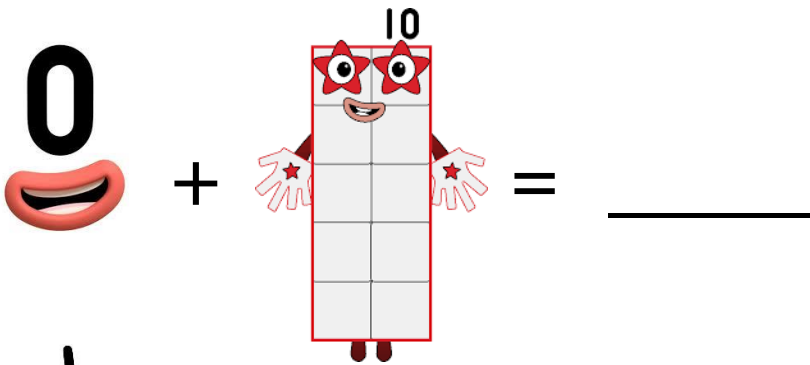
3 +  = _____

4 +  = _____


9

10 - vinir

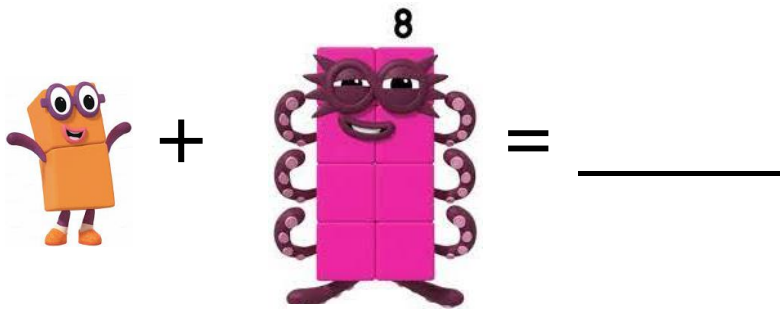
0 + 10 = _____




1 + 9 = _____



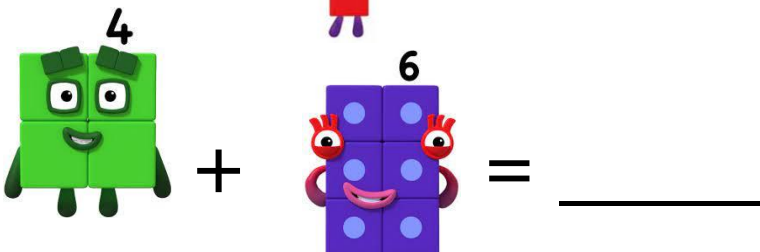
2 + 8 = _____



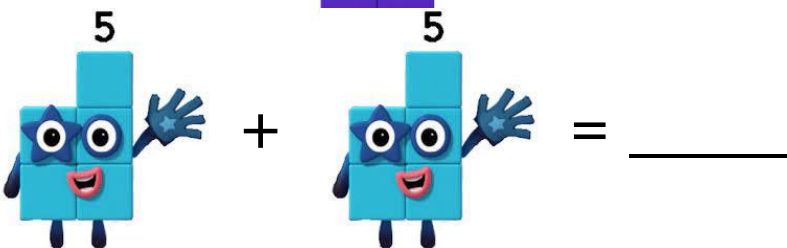
3 + 7 = _____







4 + 6 = _____

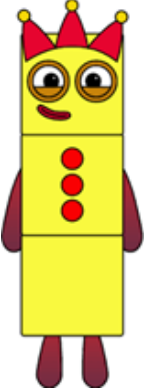




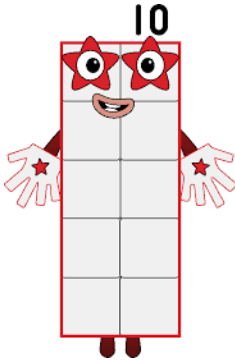
5 + 5 = _____







	1		9
	7		7
	8		4

	3		2
	6		4
	9		5

	3		7
	7		9
	1		4

	1		9
	7		7
	8		10

	3		8
	0		4
	10		9

	3		7
	7		9
	9		2