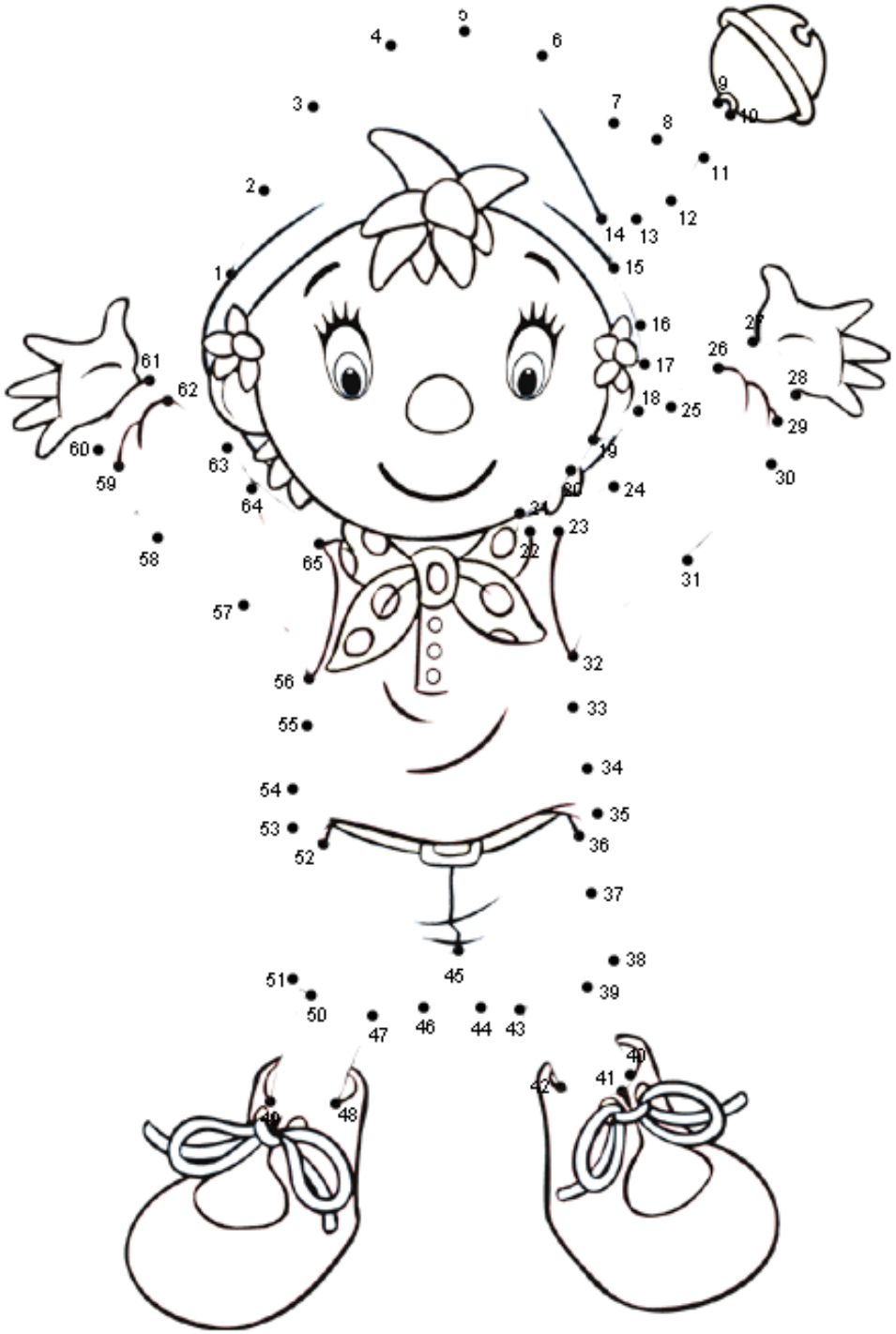

Stærðfræði

31

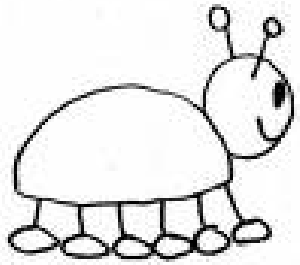

Nafn: _____

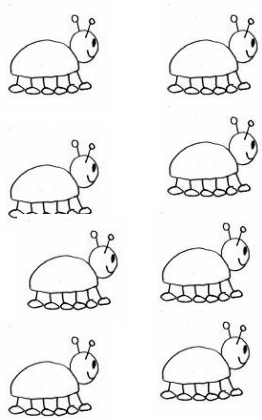

- 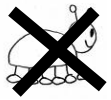 = _____

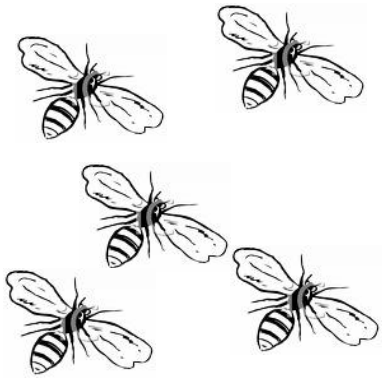

- 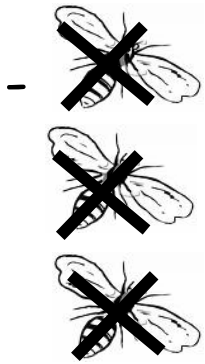 = _____

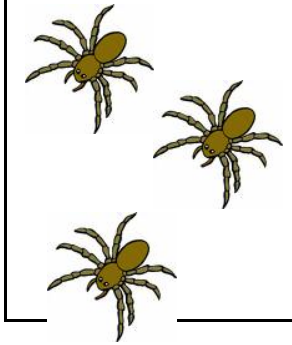

- 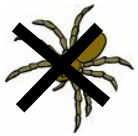 = _____

Teiknaðu 2

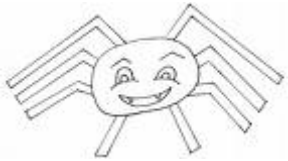

Teiknaðu 4

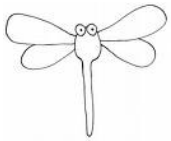

Teiknaðu 6

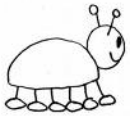

2	4	6	8	10

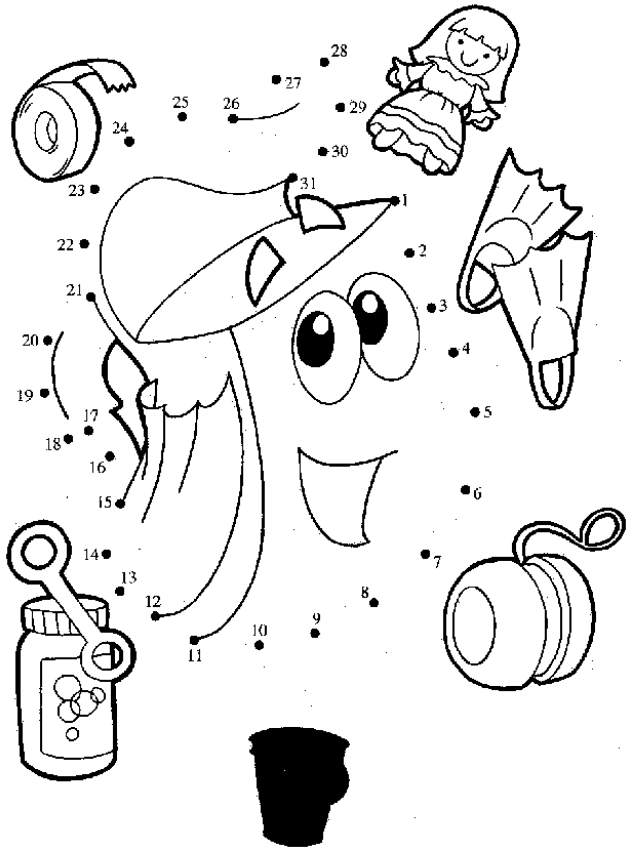

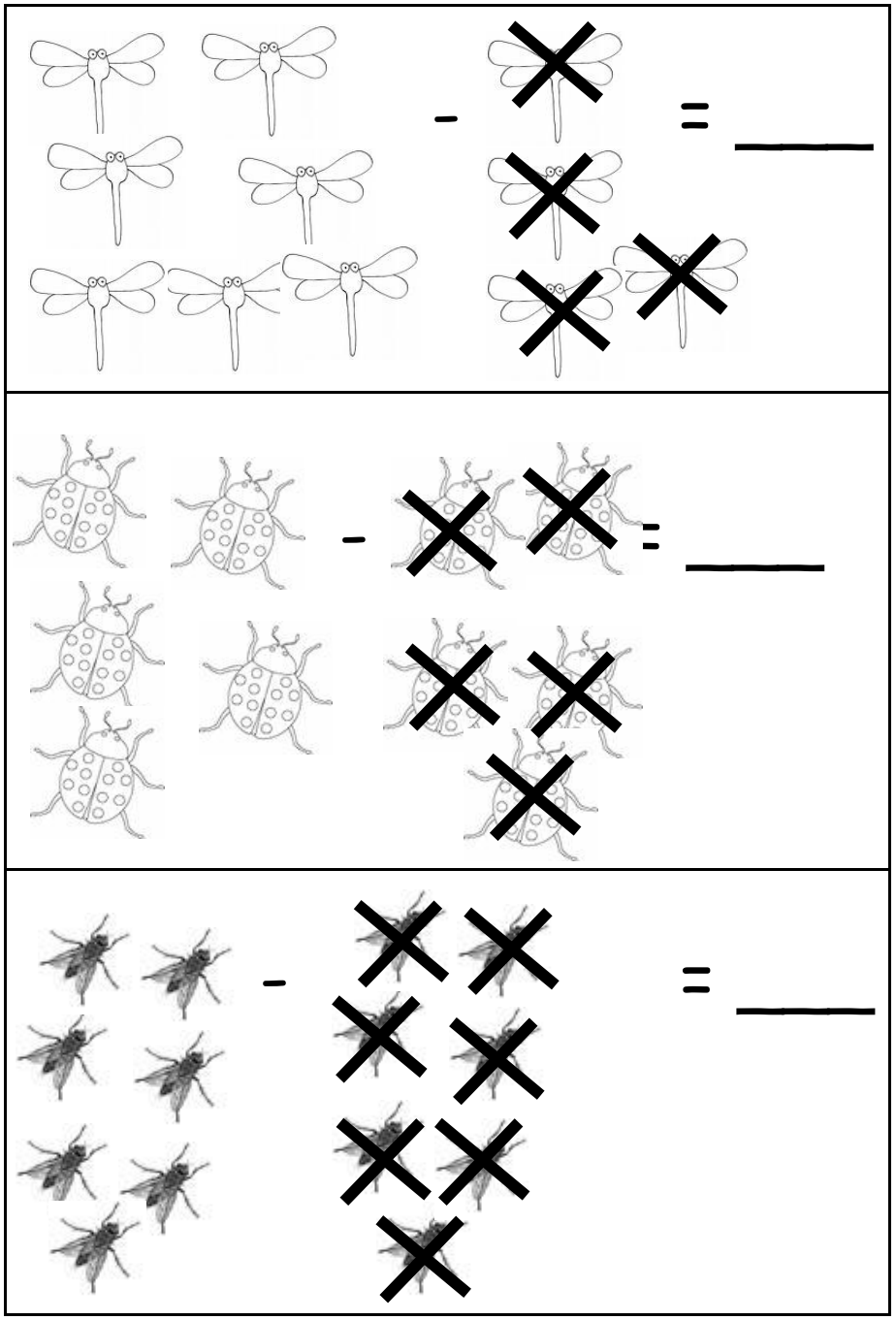

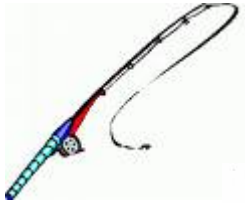

Veiddu 10 bjöllur

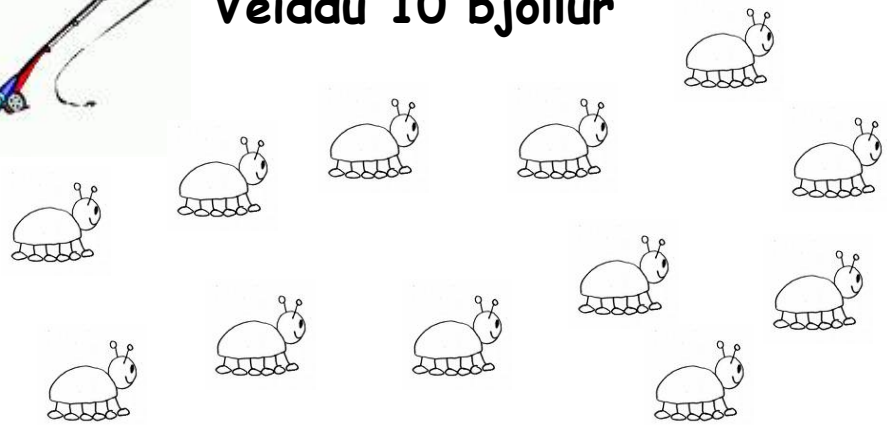

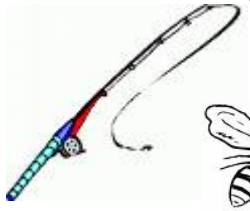

Veiddu 8 flugur

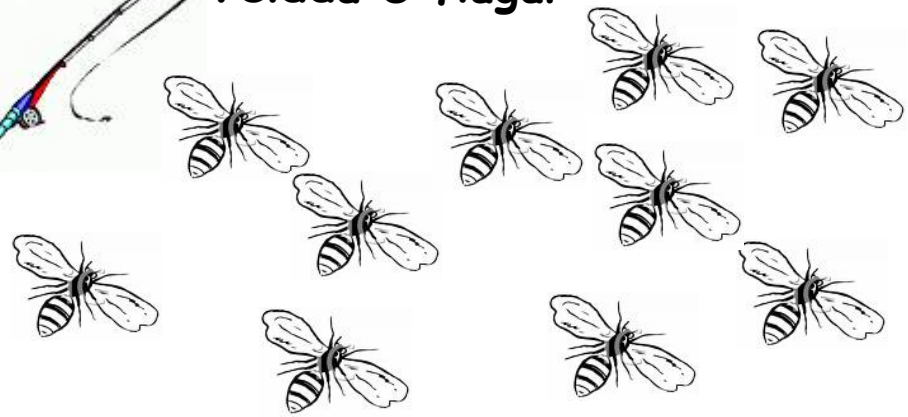

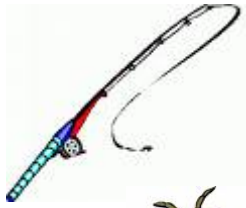

Veiddu 6 kóngulær

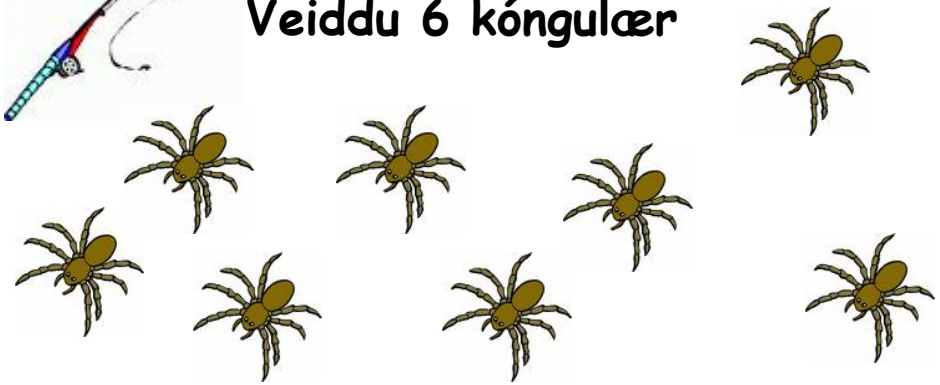

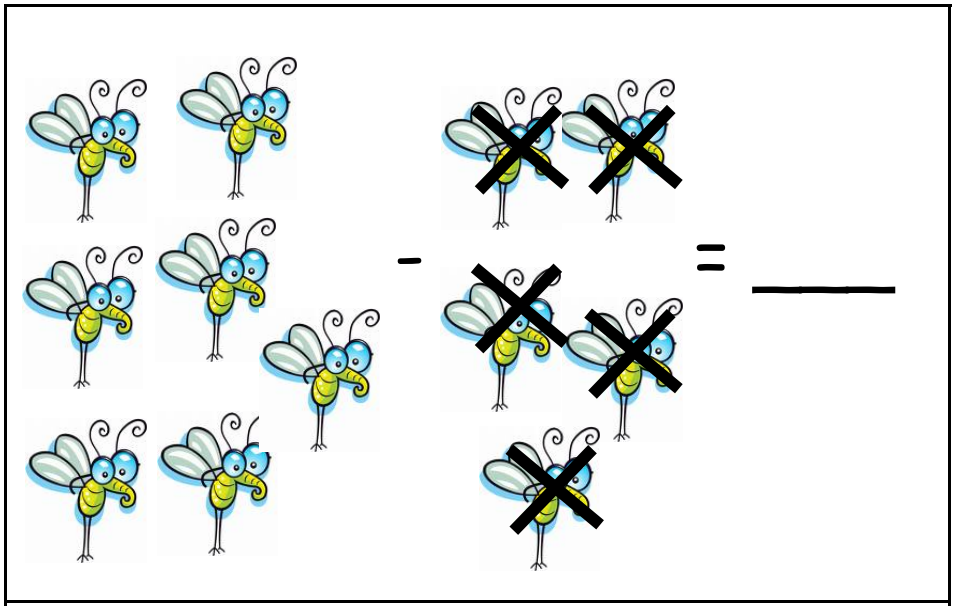

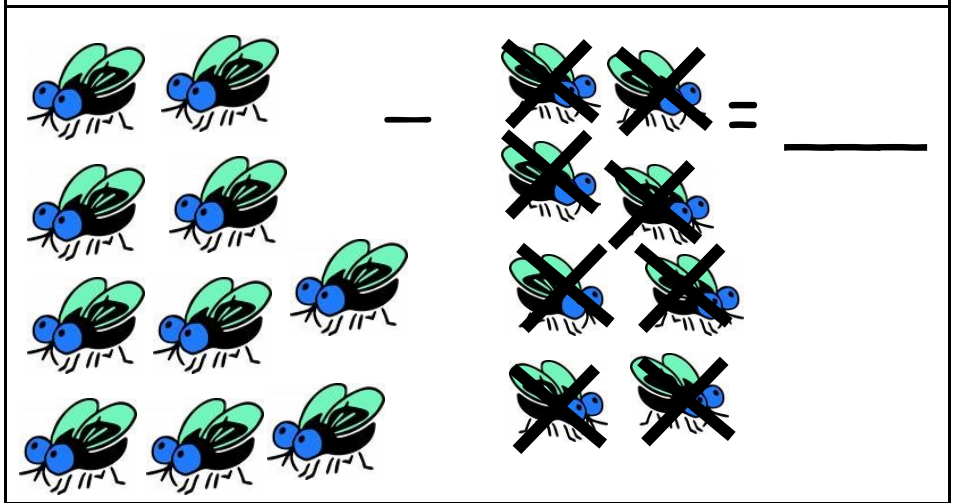

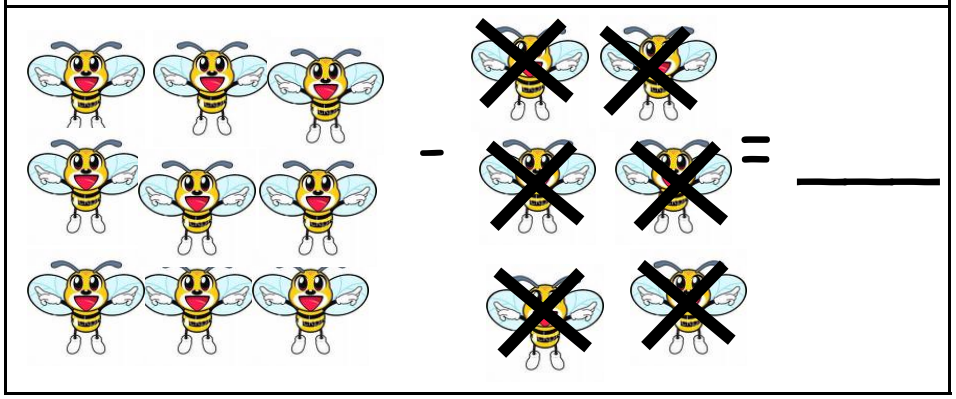