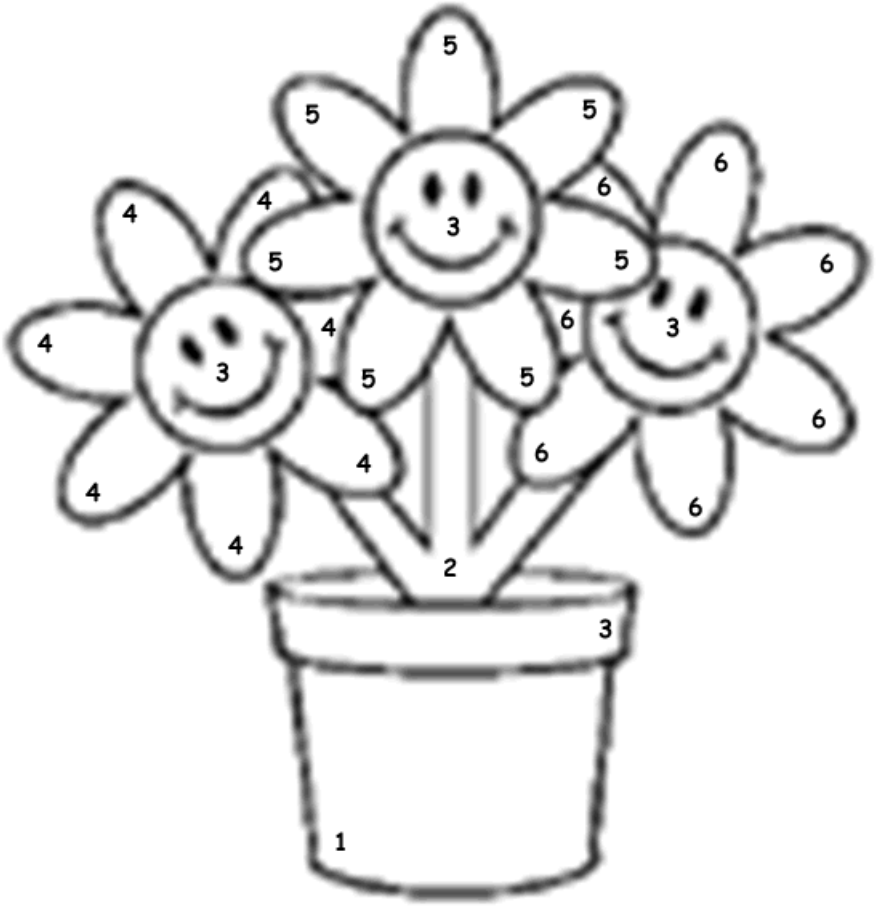

1 = Brúnn	2 = Grænn
3 = Gulur	4 = Blár
5 = Rauður	6 = Fjólublár

Stærðfræði

15

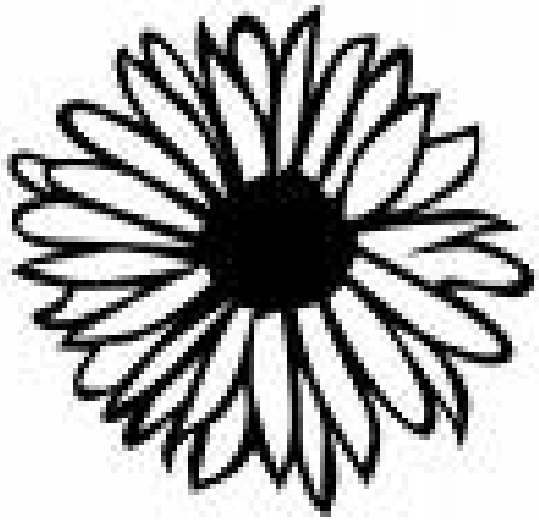

Nafn: _____

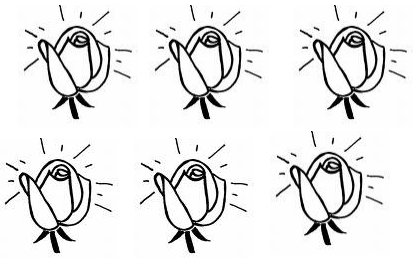

1 2 3 4 5 6 7 8

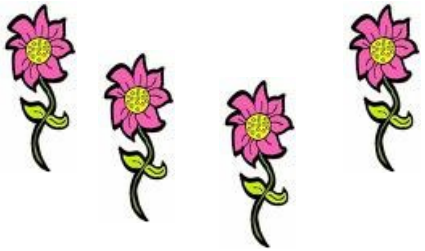

1 2 3 4 5 6 7 8

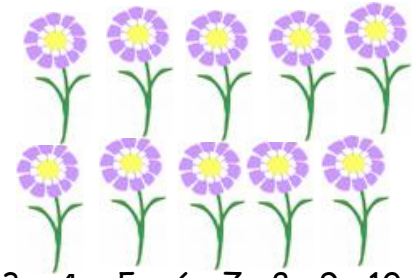

3 4 5 6 7 8 9 10

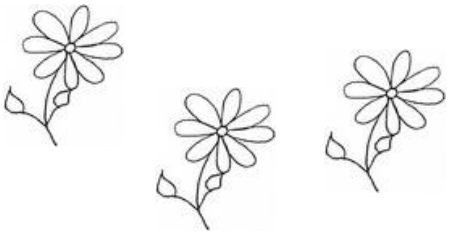

1 2 3 4 5 6 7 8

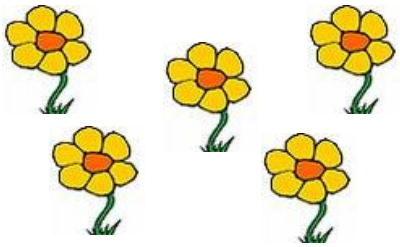

1 2 3 4 5 6 7 8

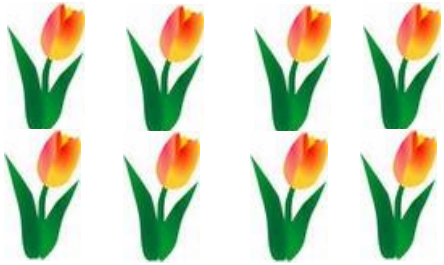

1 2 3 4 5 6 7 8

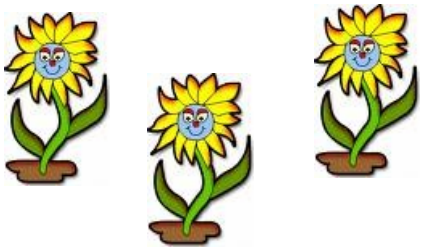

1 2 3 4 5 6 7 8

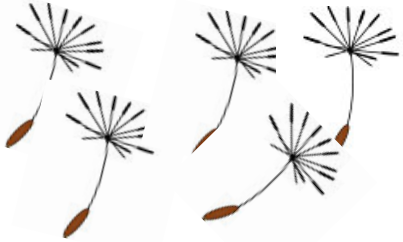

2 3 4 5 6 7 8 9

Hvað margar rósir?

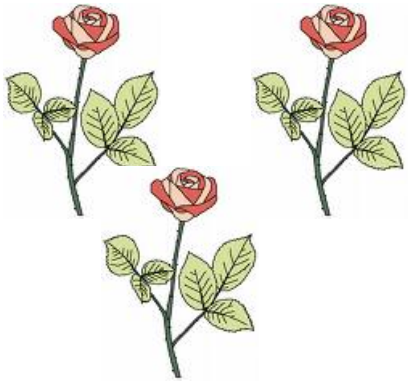

Hvað margar sóleyjar?

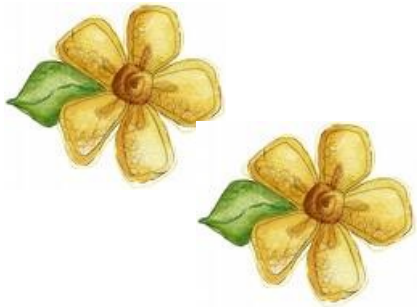

Hvað margir álfar?

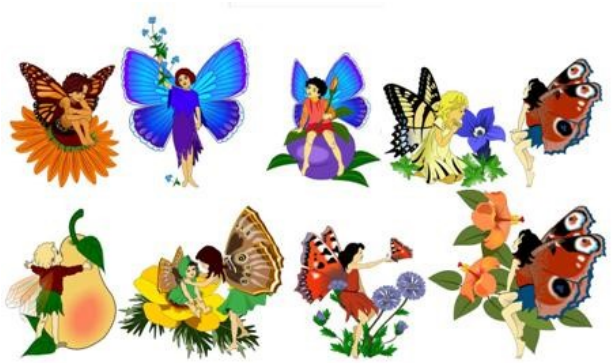

Hvað mörg blóm?

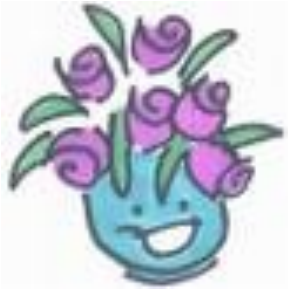

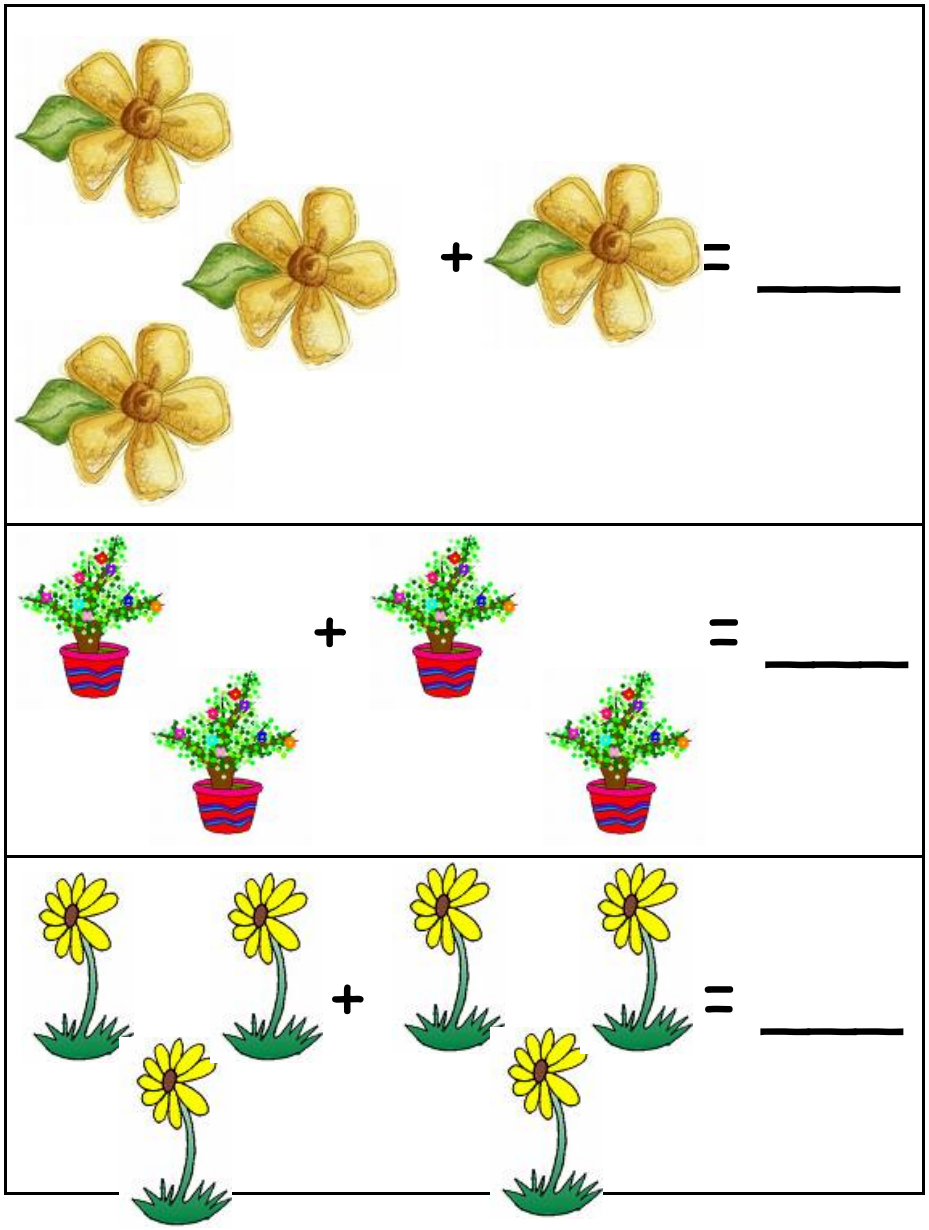

Paraðu saman tölu og mynd

7

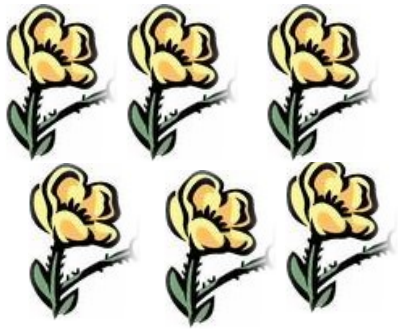

8

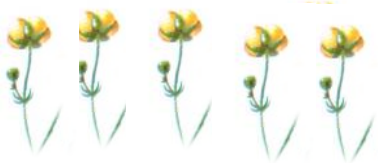

6

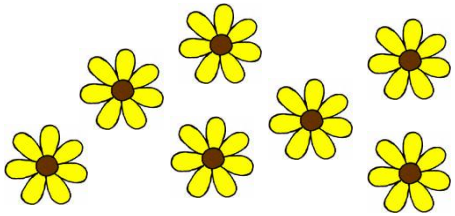

5

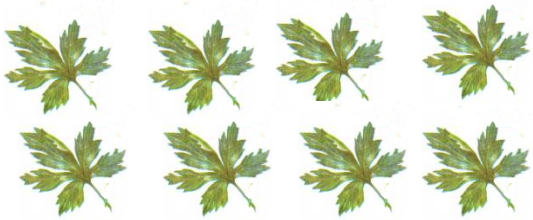

4

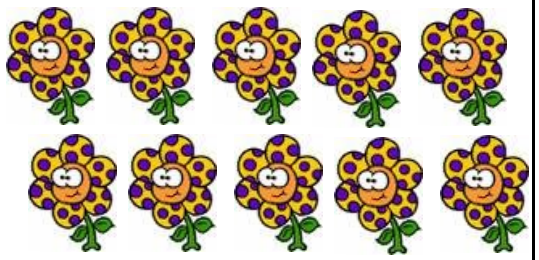

10

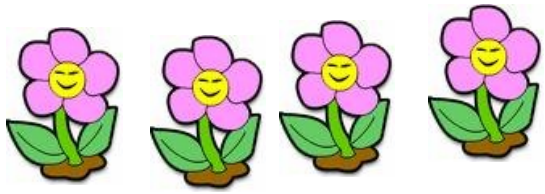

9

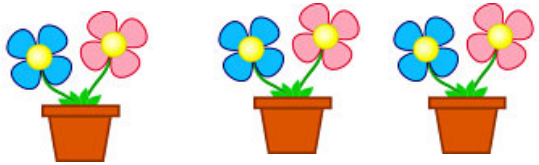

3

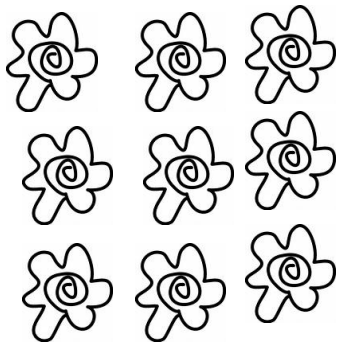