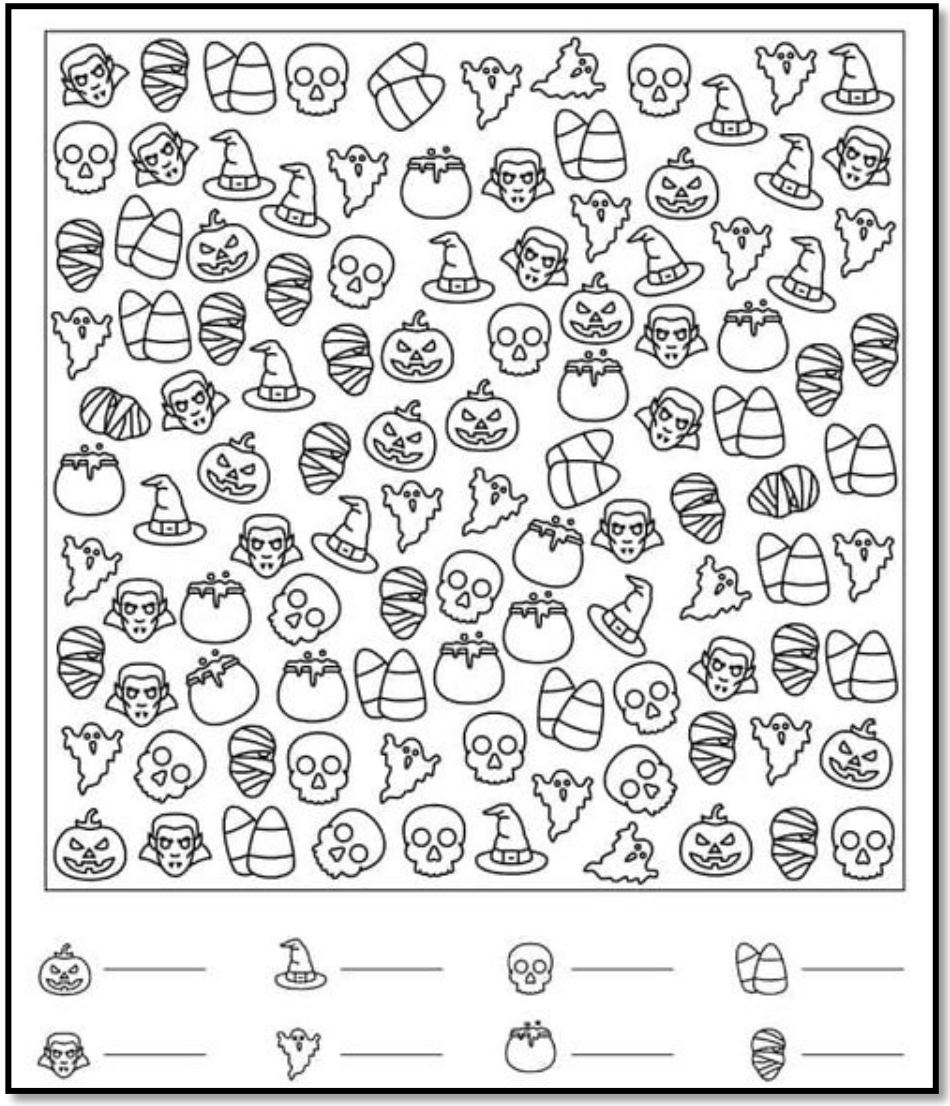

Hrekkjavaka

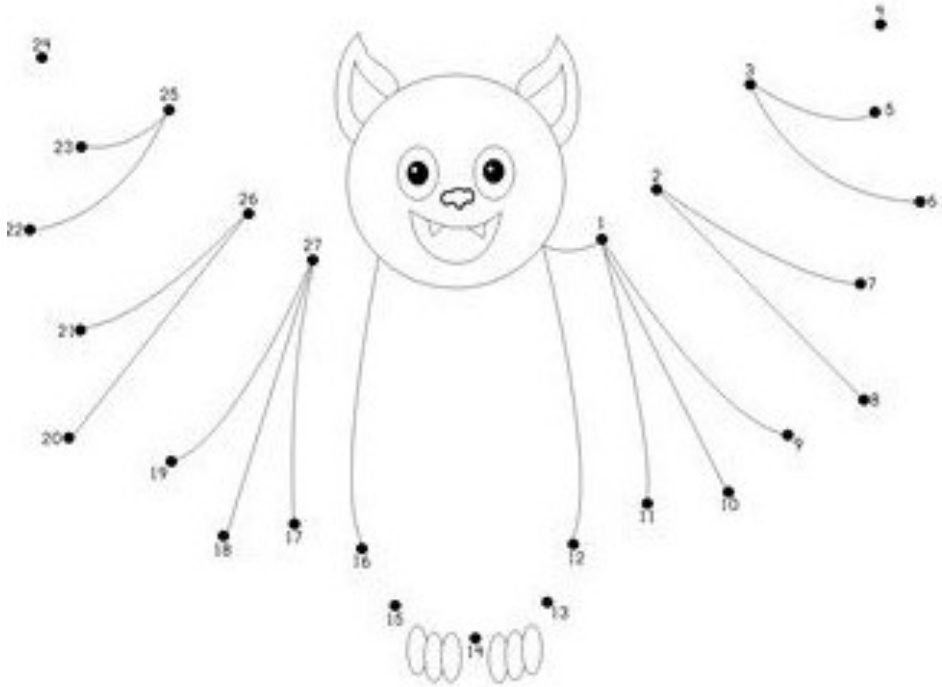

Nafn: _____

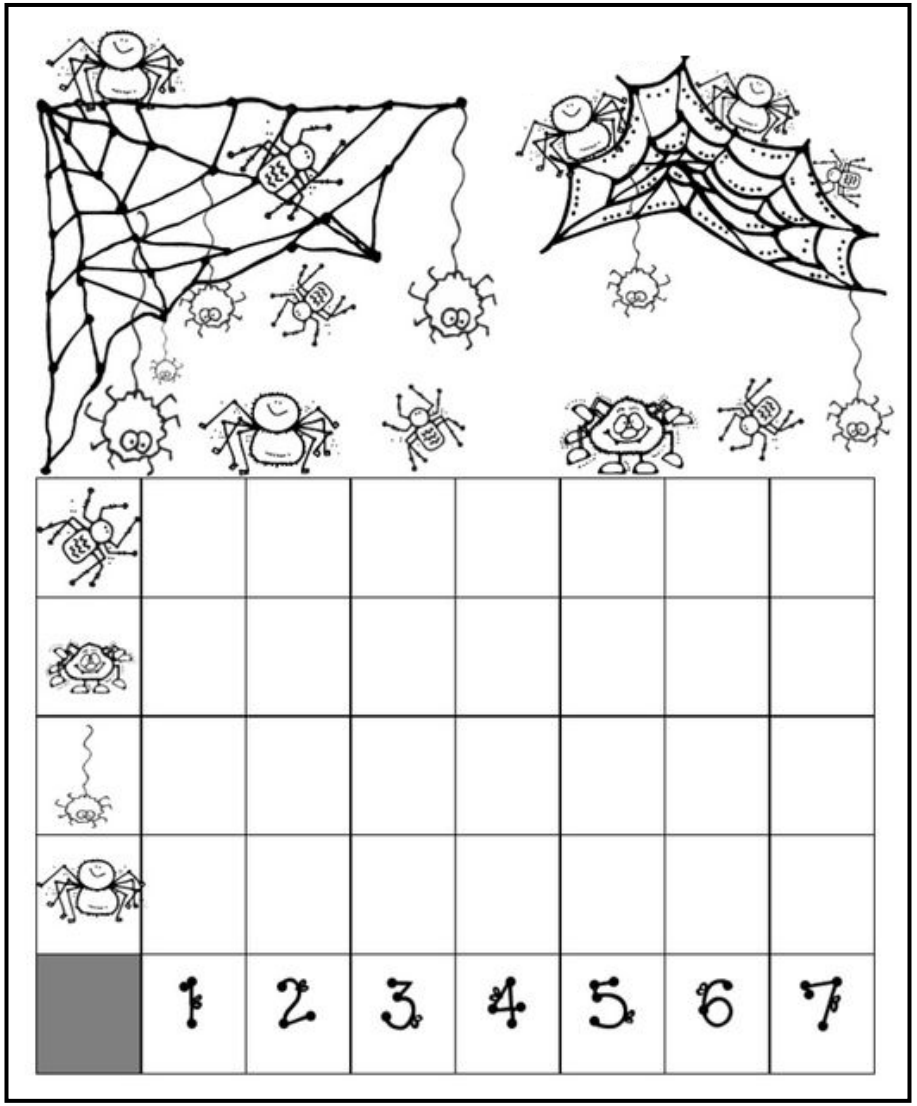
1
2
3
4
5
6
7

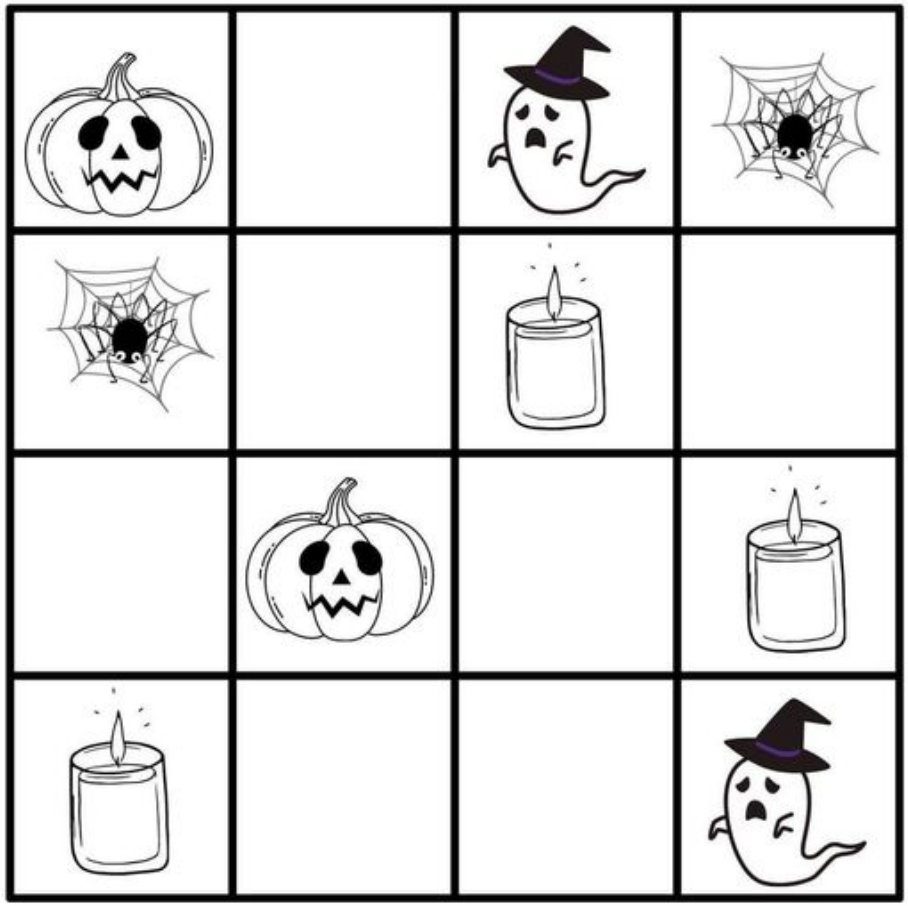

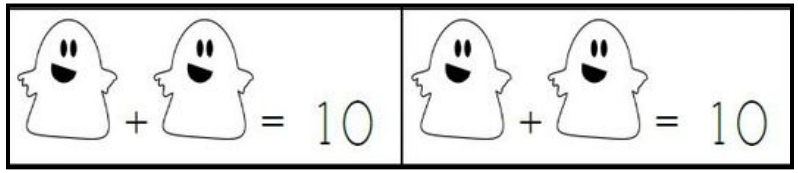
+ = 10
+ = 10

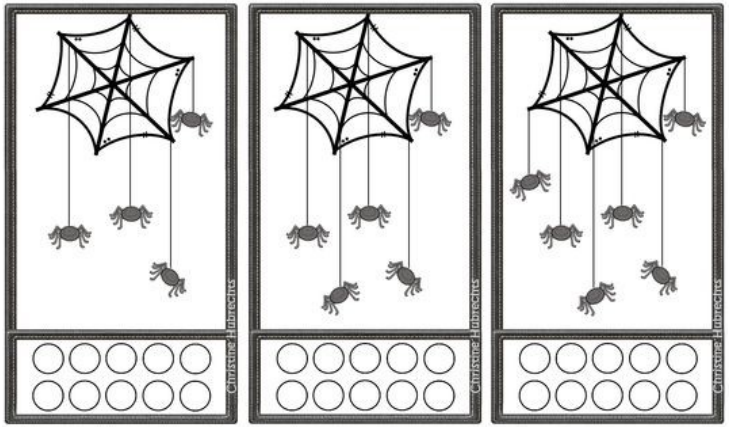
Christine Fabreches
Christine Fabreches
Christine Fabreches

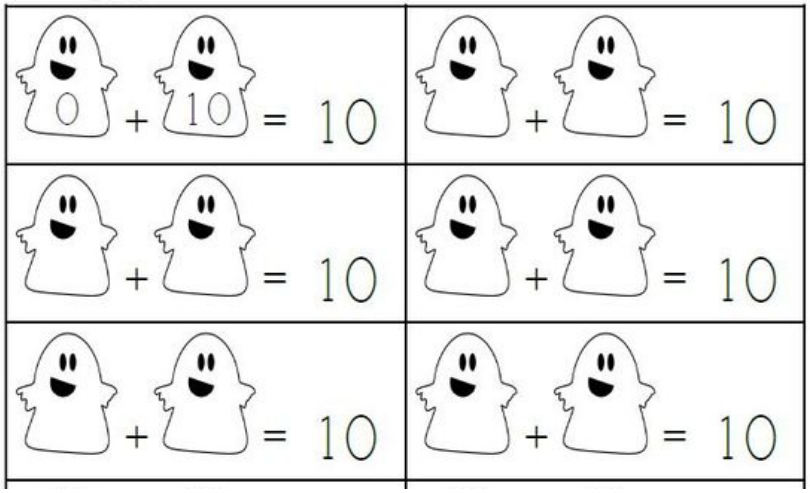

Hvað margir kubbar

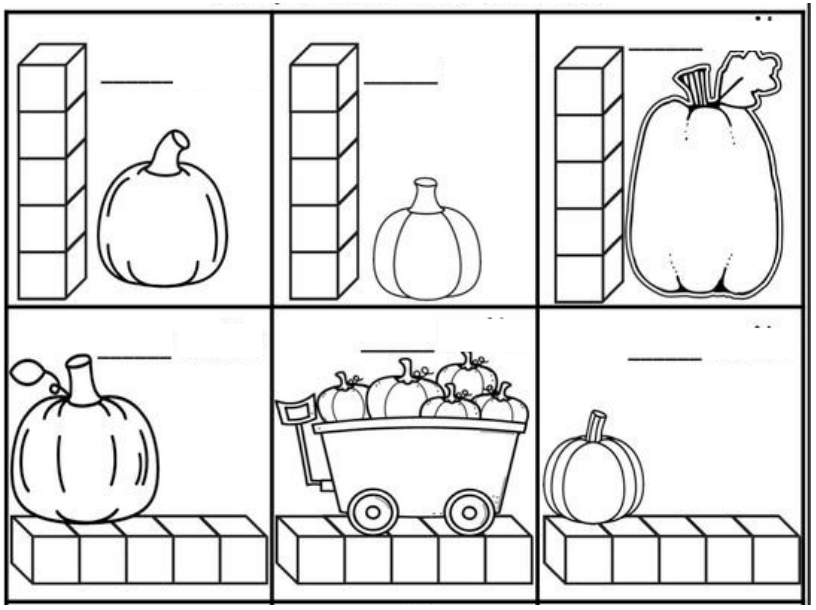

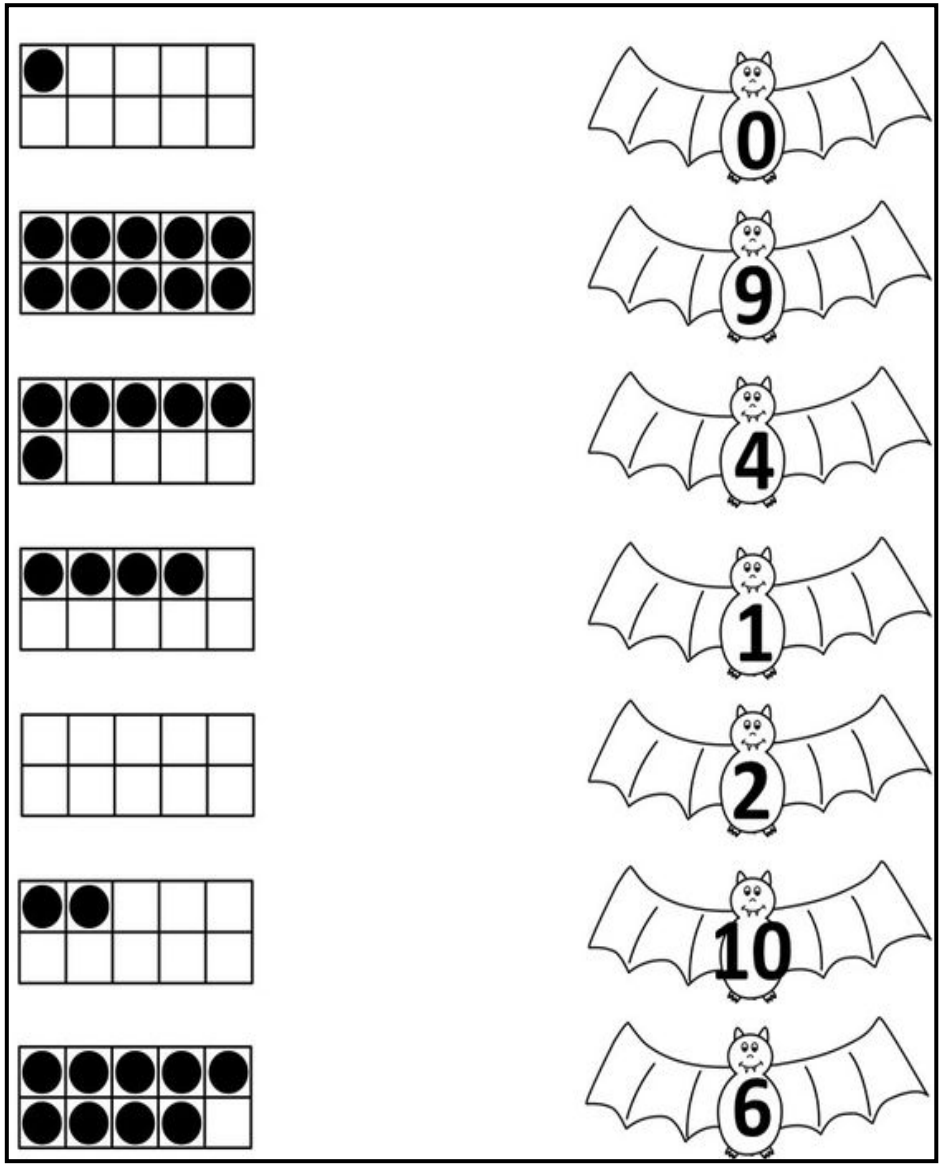

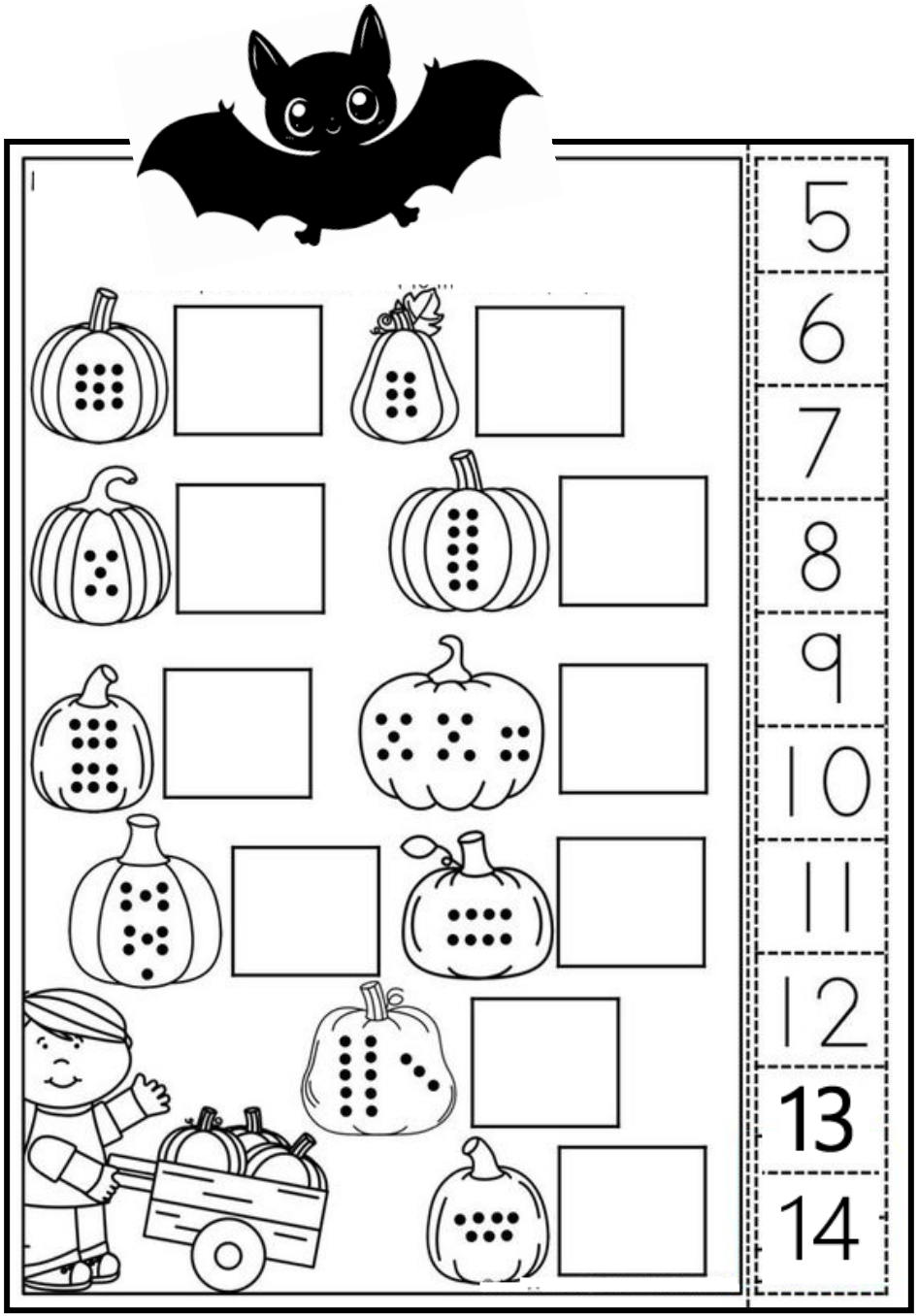
5
6
7
8
9
10
11
12
13
14

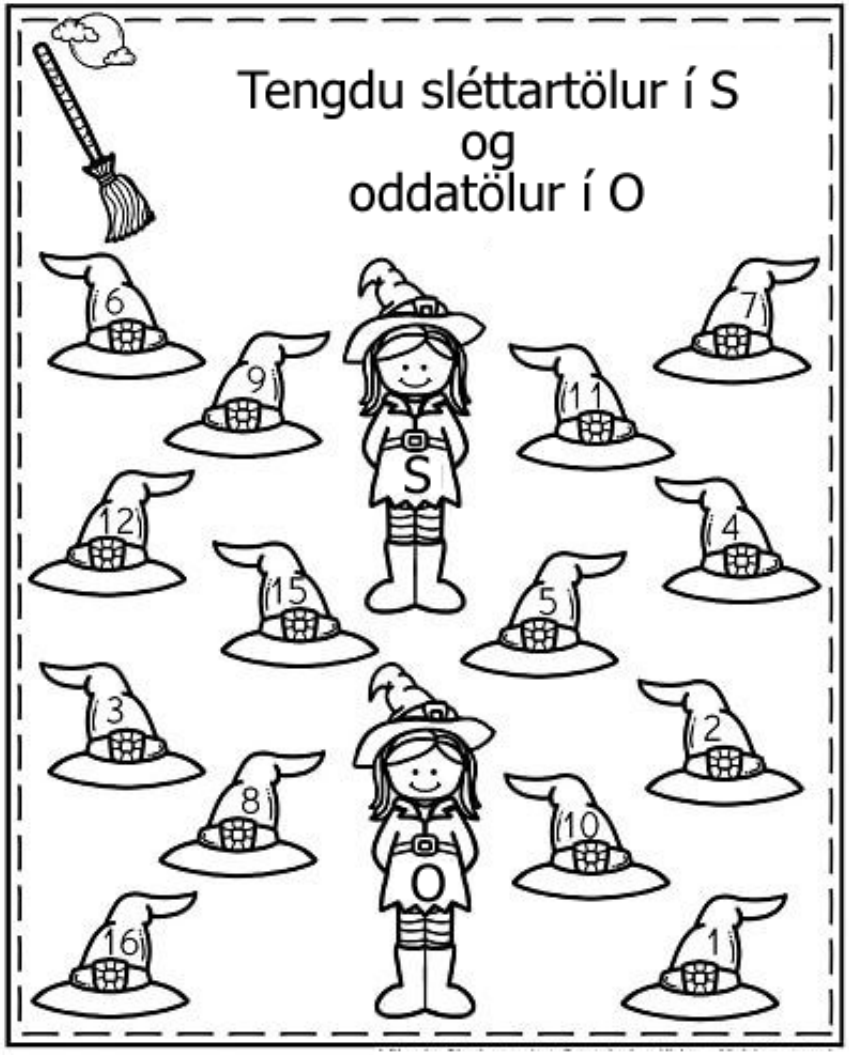
Tengdu sléttartölur í S
og
oddatölur í O
6
7
9
11
S
12
4
15
5
3
2
8
10
O
16
1

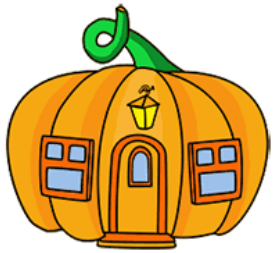