Stærðfræði

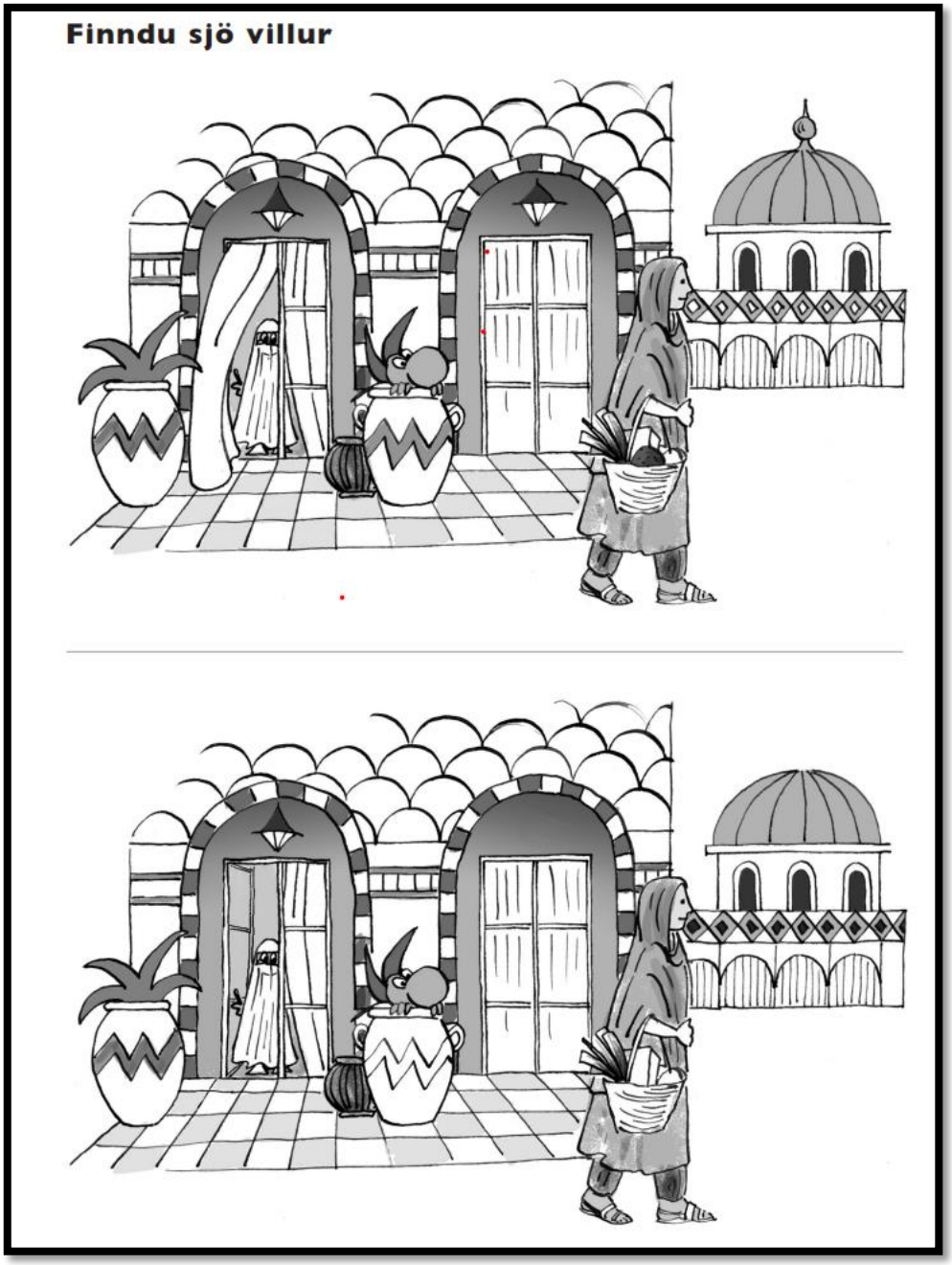

Nafn: _____

Flokkaðu myndirnar

Dragið strik.

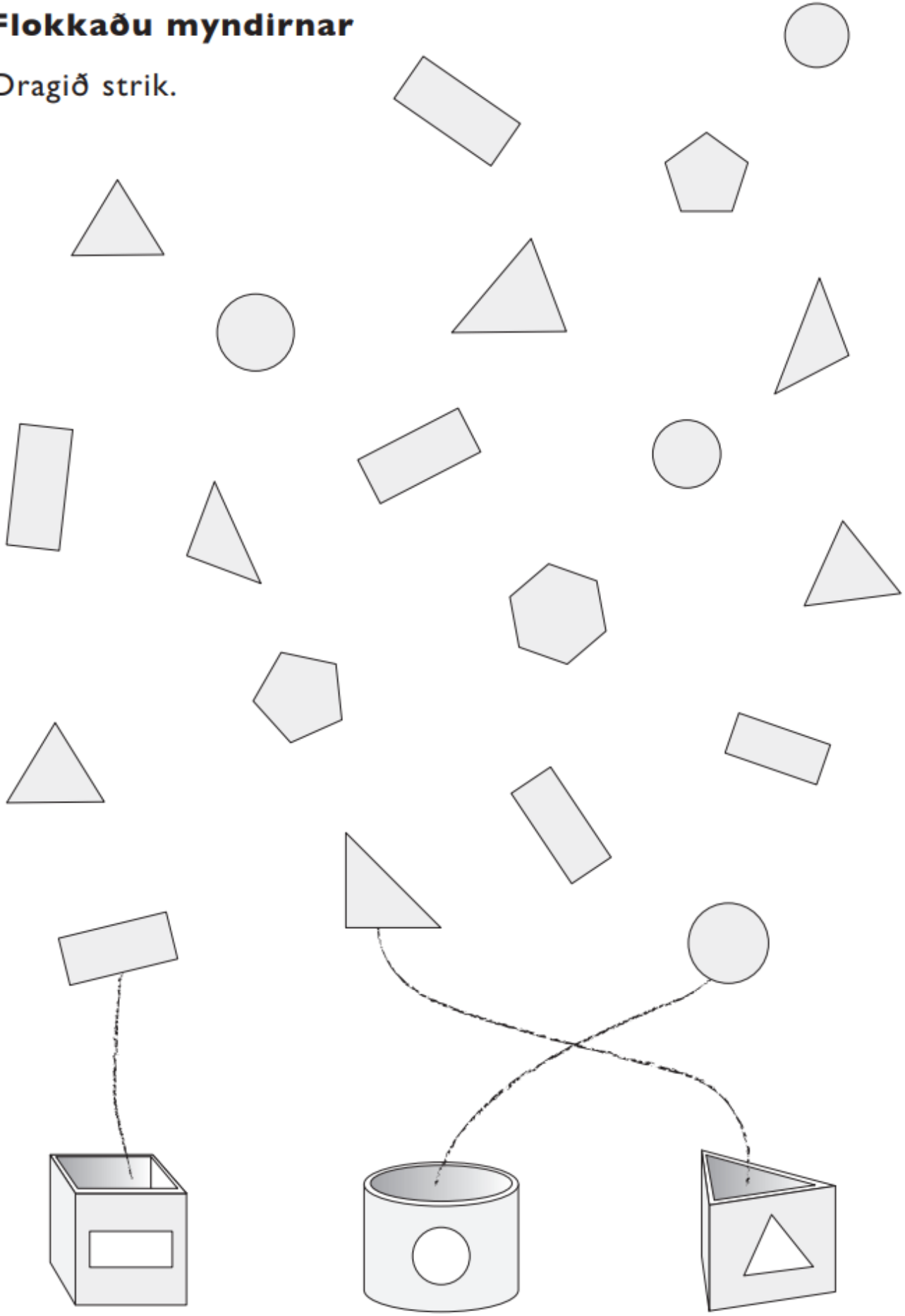

Skrifaðu tölurnar sem vantar

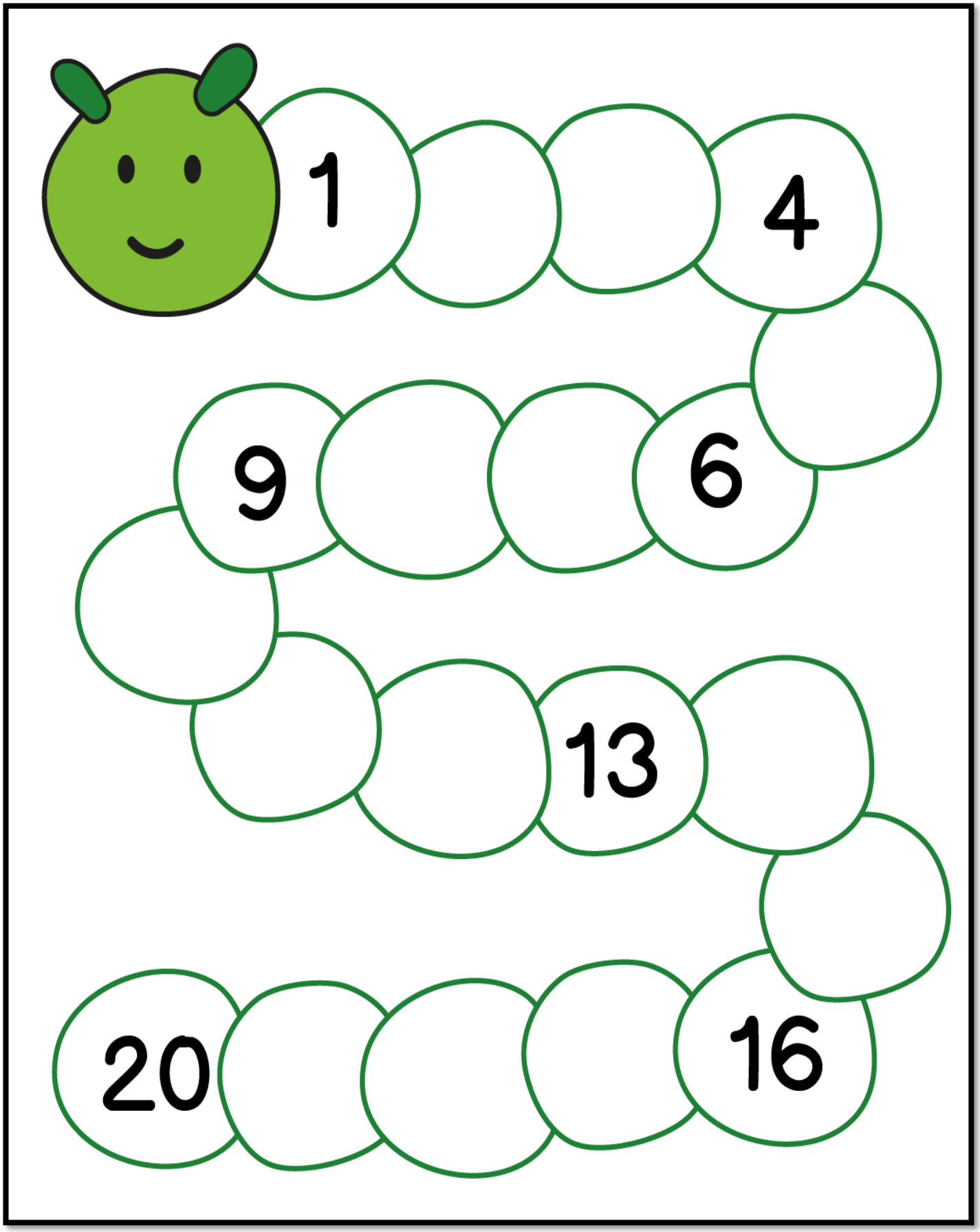

Haltu áfram með mynstrið

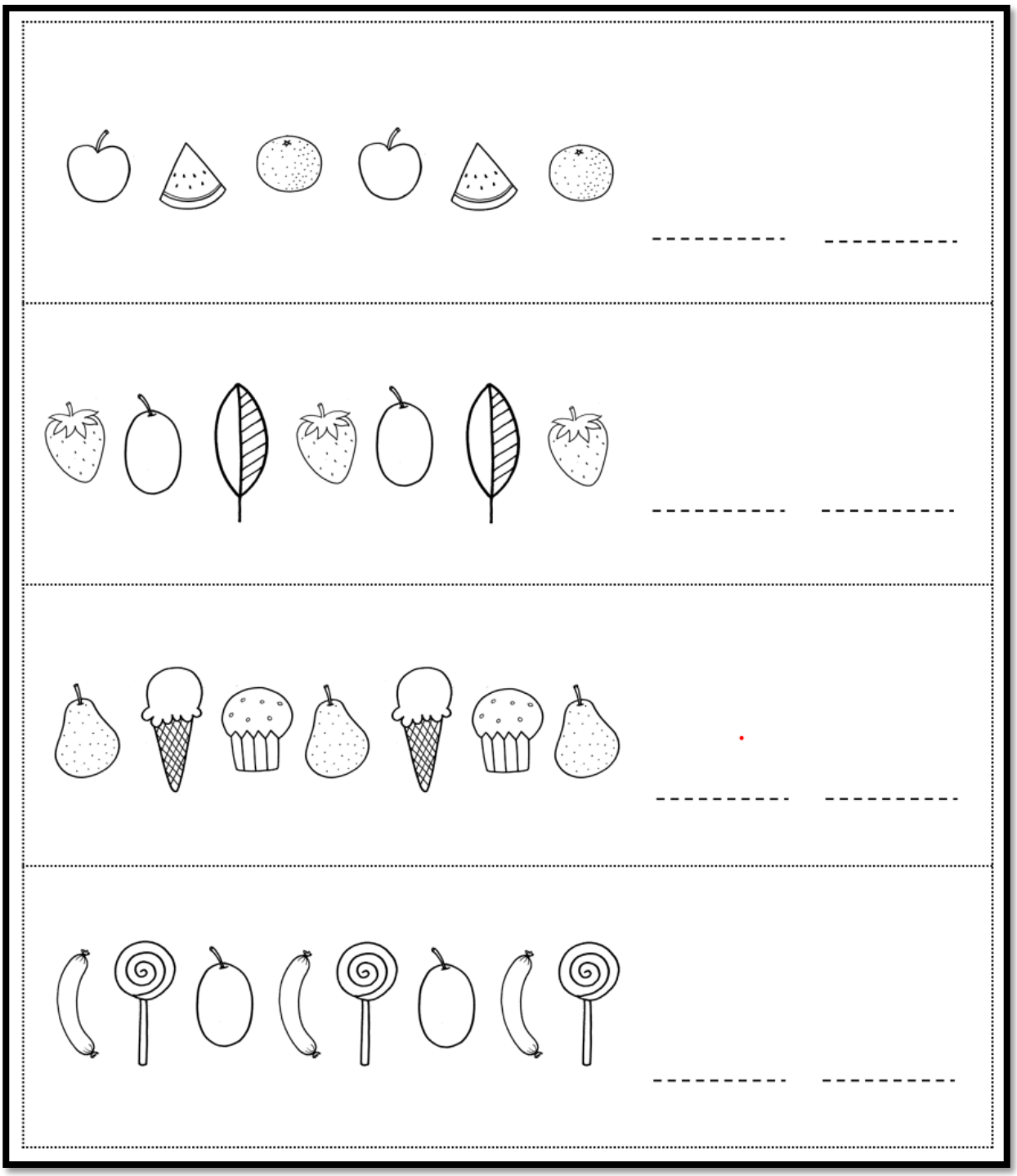

Húfur og bakpokar

Dragið strik.

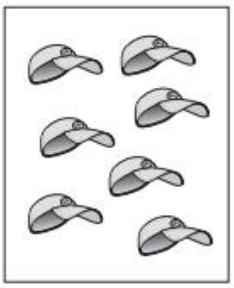

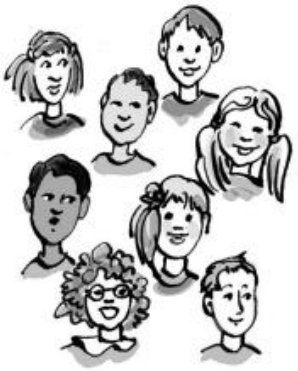

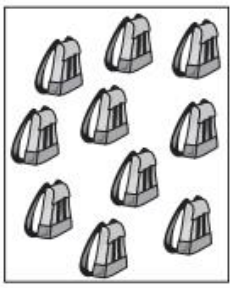

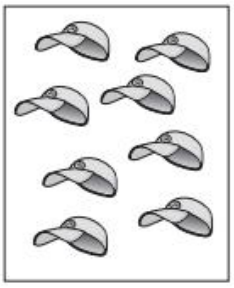

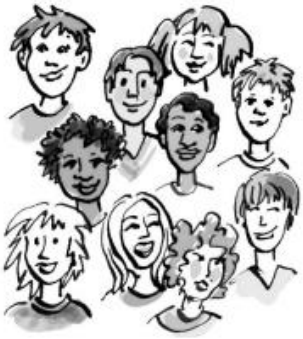

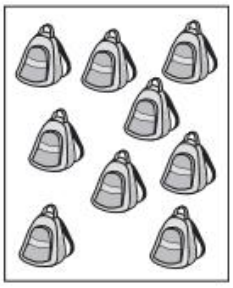

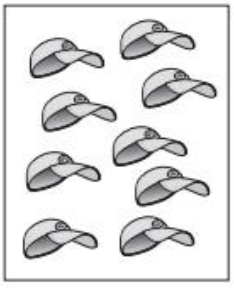

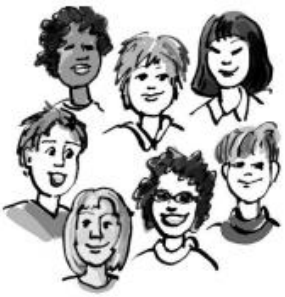

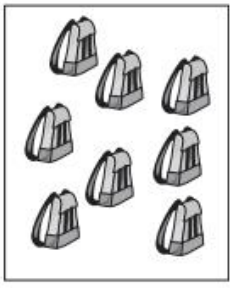

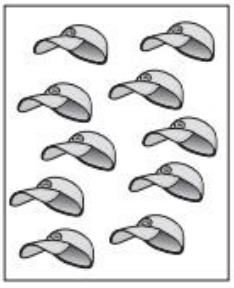

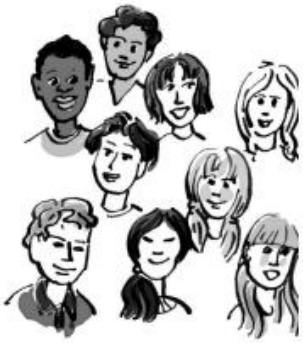

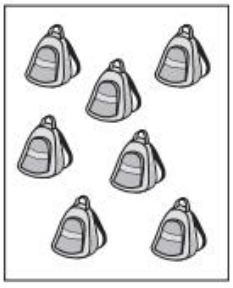

17 8 13

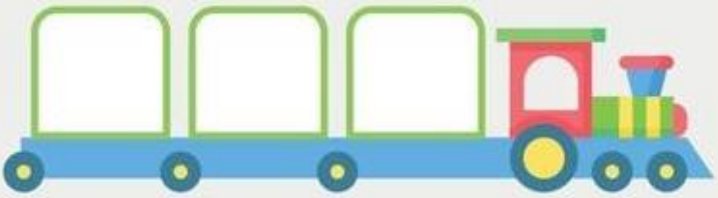

16 18 5

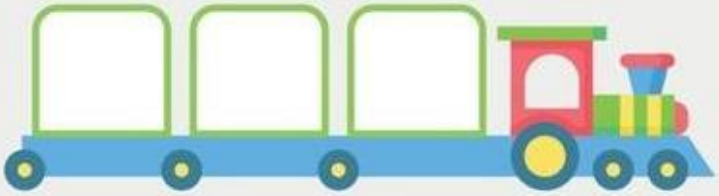

14 9 12

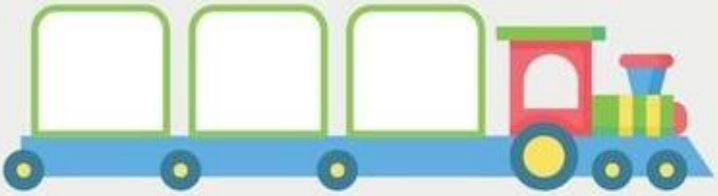

15 3 4

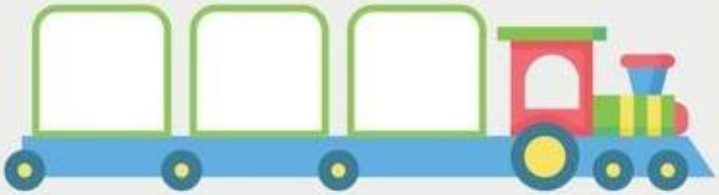

20 2 12

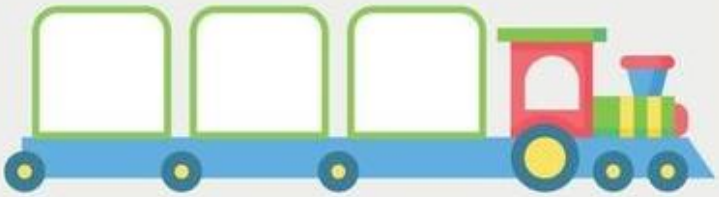

Teiknaðu blóm í vasana

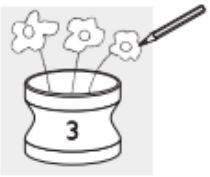

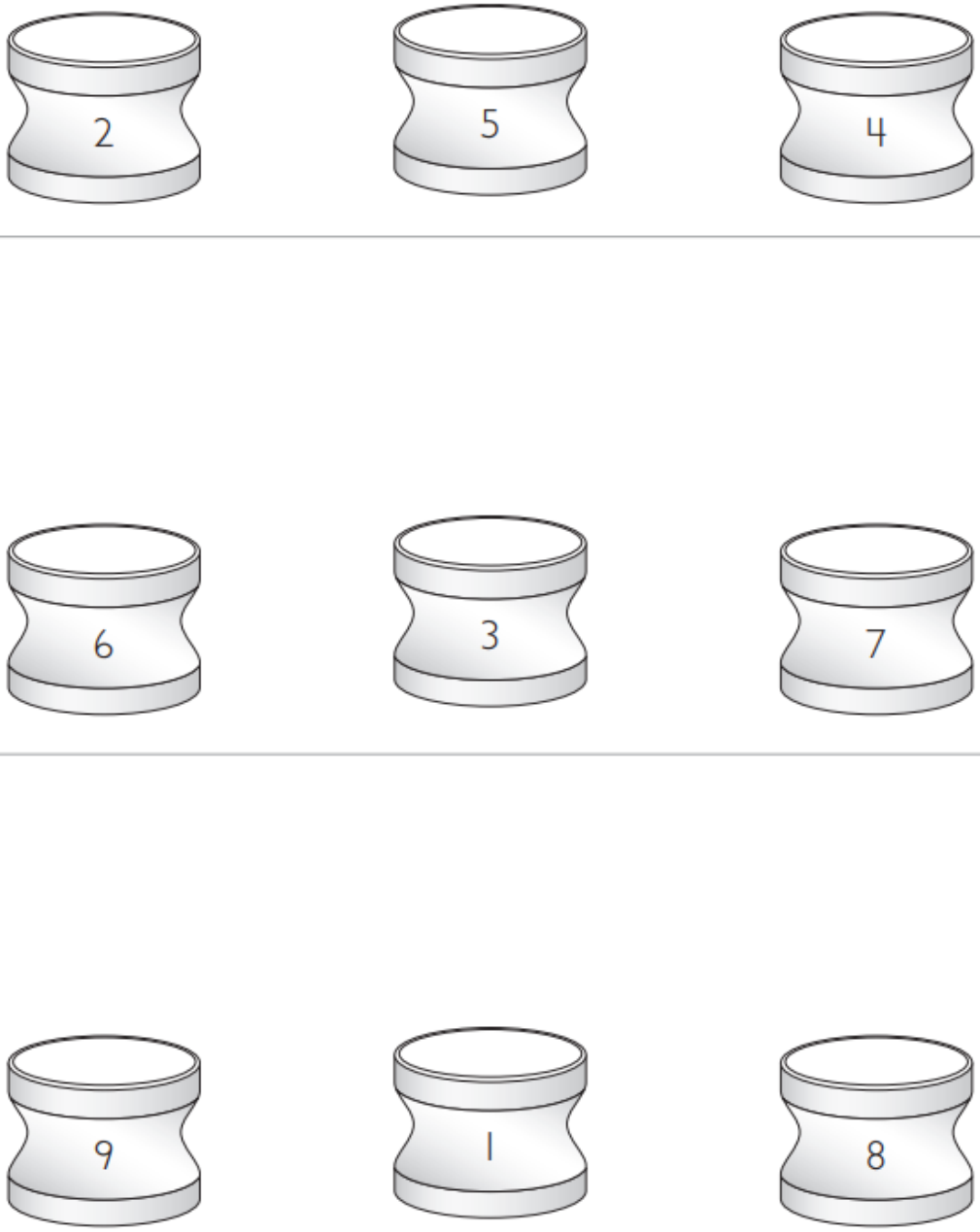

Teiknaðu 2 ferninga

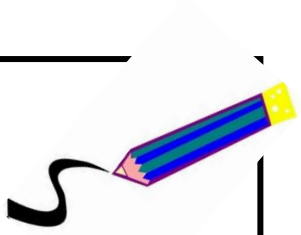

1 2 3 4 5 6 7 8 9 10

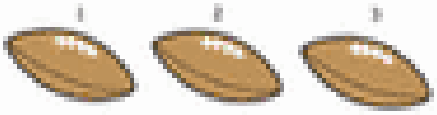

3 – 2 = _____

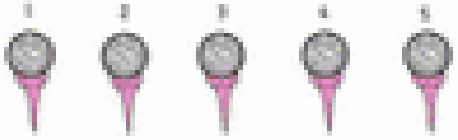

5 – 1 = _____

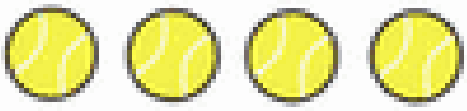

4 – 3 = _____

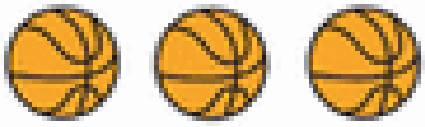

3 – 3 = _____

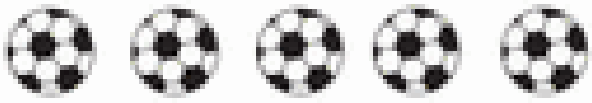

5 – 3 = _____

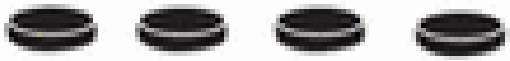

4 – 1 = _____

Teiknaðu 1 hring

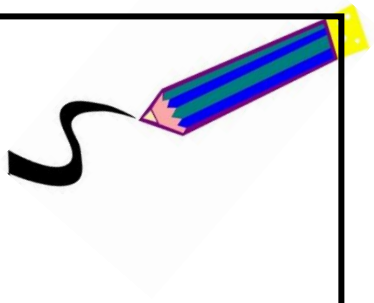

17 5 13 17 4 13 13

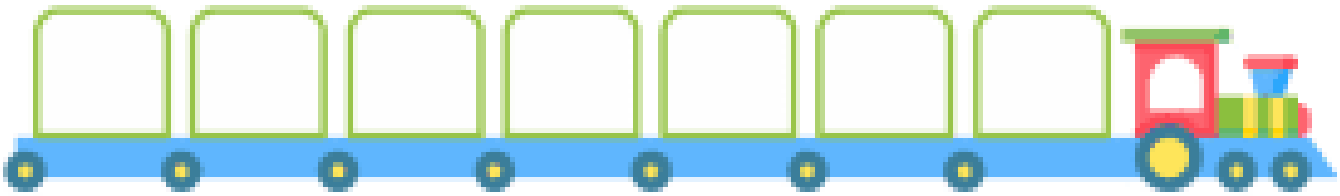

14 6 20 12 8 15 11

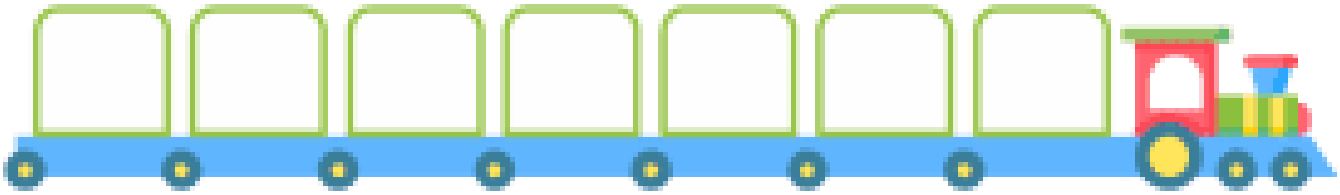

15 7 17 11 4 19 13

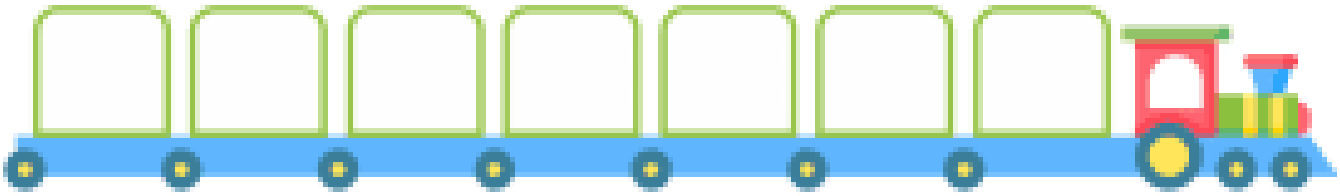

Teiknaðu 1 þríhyrning

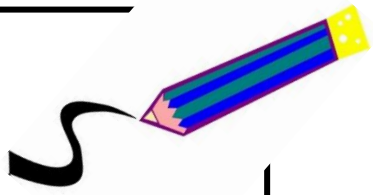

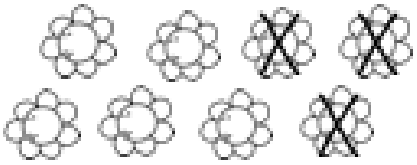 8 – 3 = __	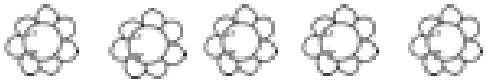 5 – 4 = __
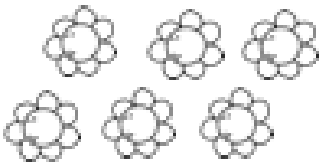 6 – 4 = __	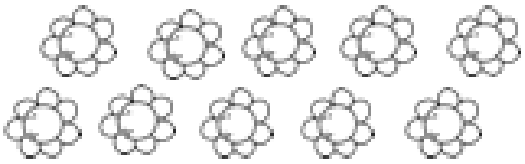 10 – 2 = __
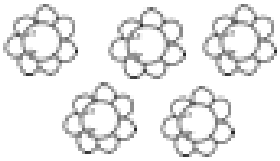 5 – 3 = __	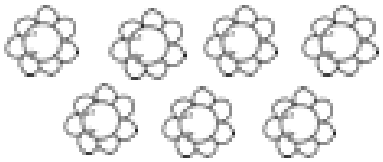 7 – 5 = __
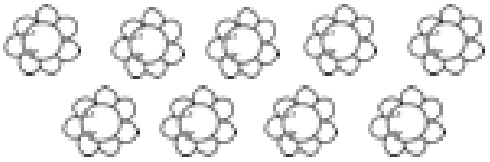 9 – 2 = __	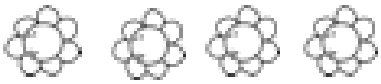 4 – 3 = __

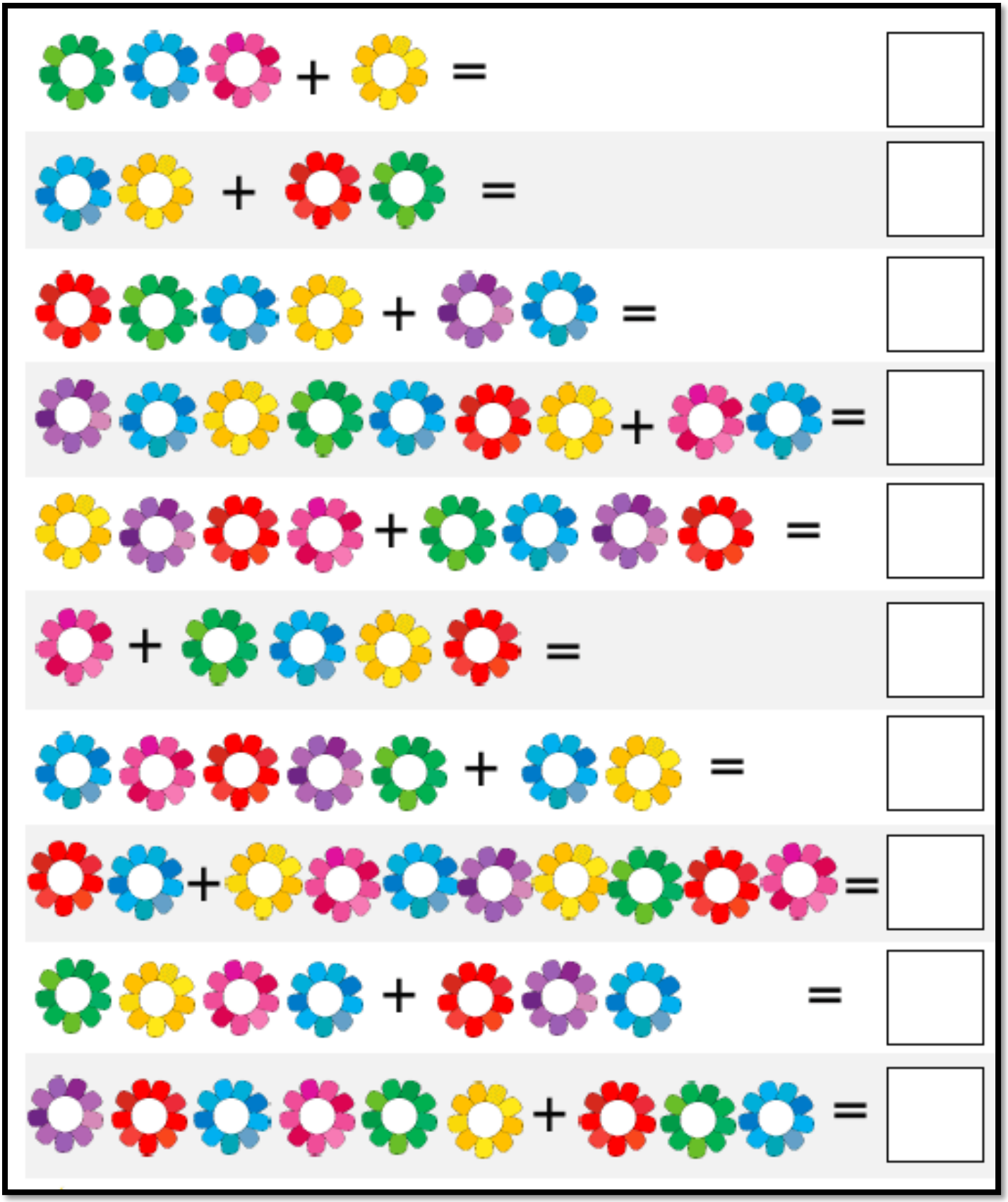

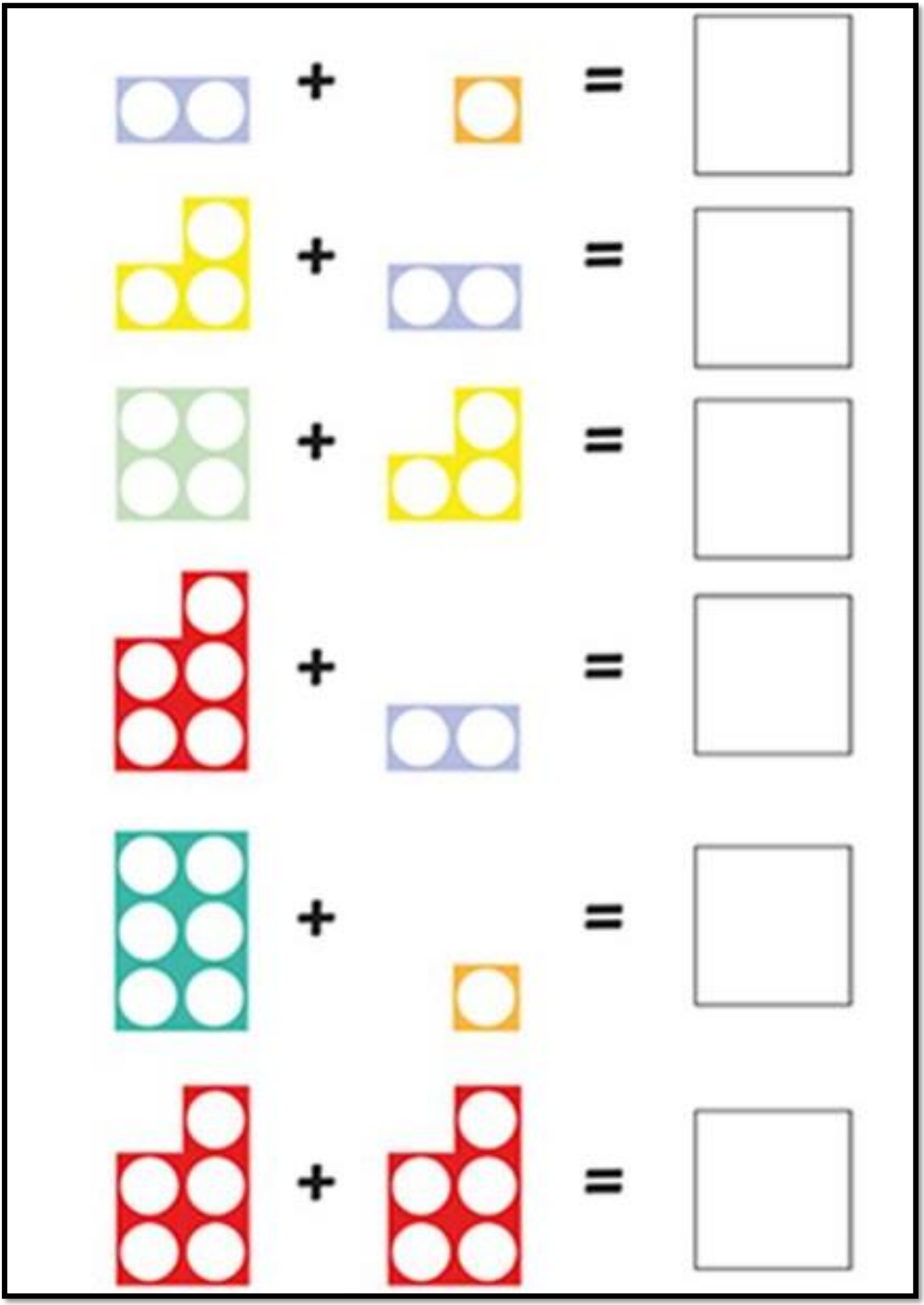

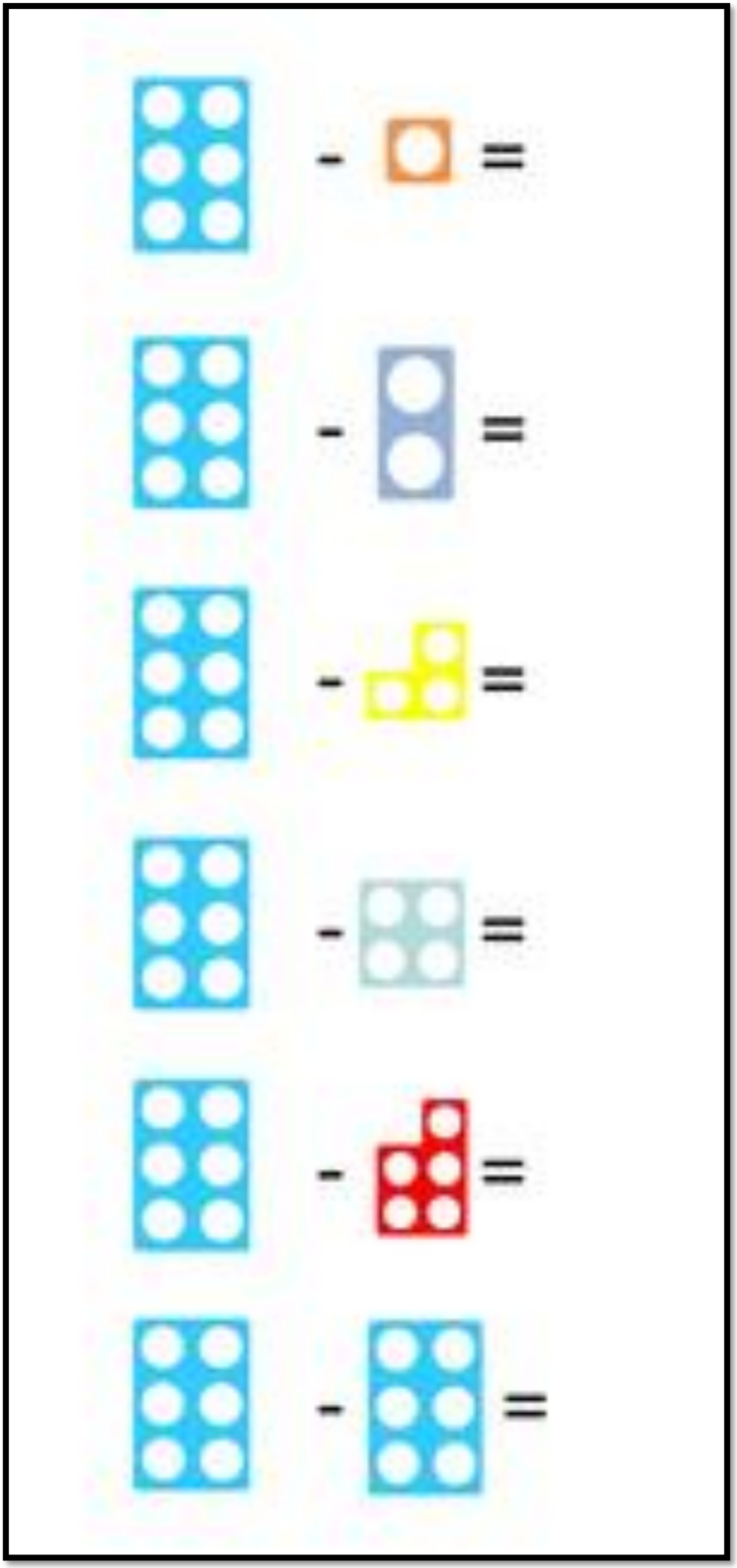

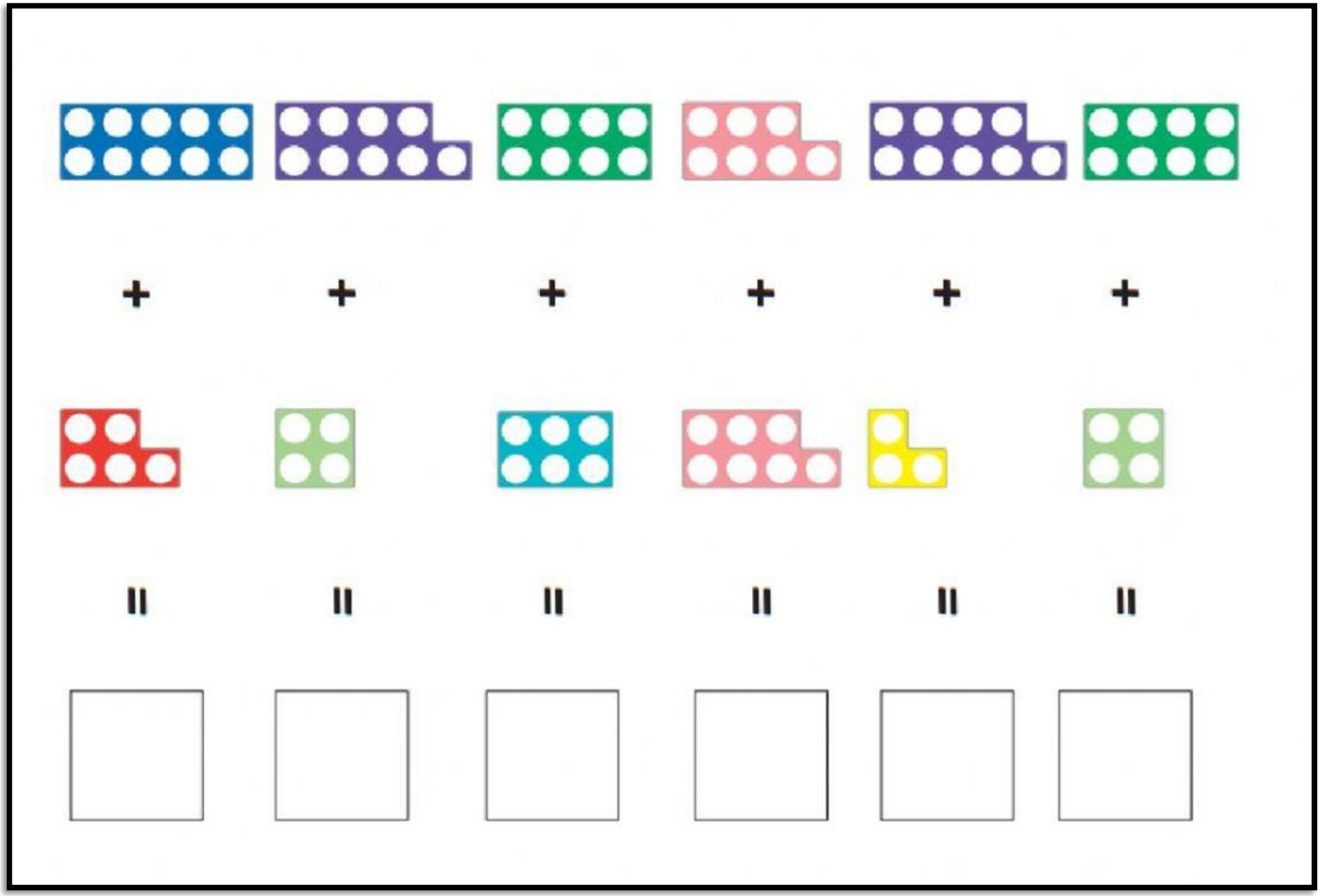

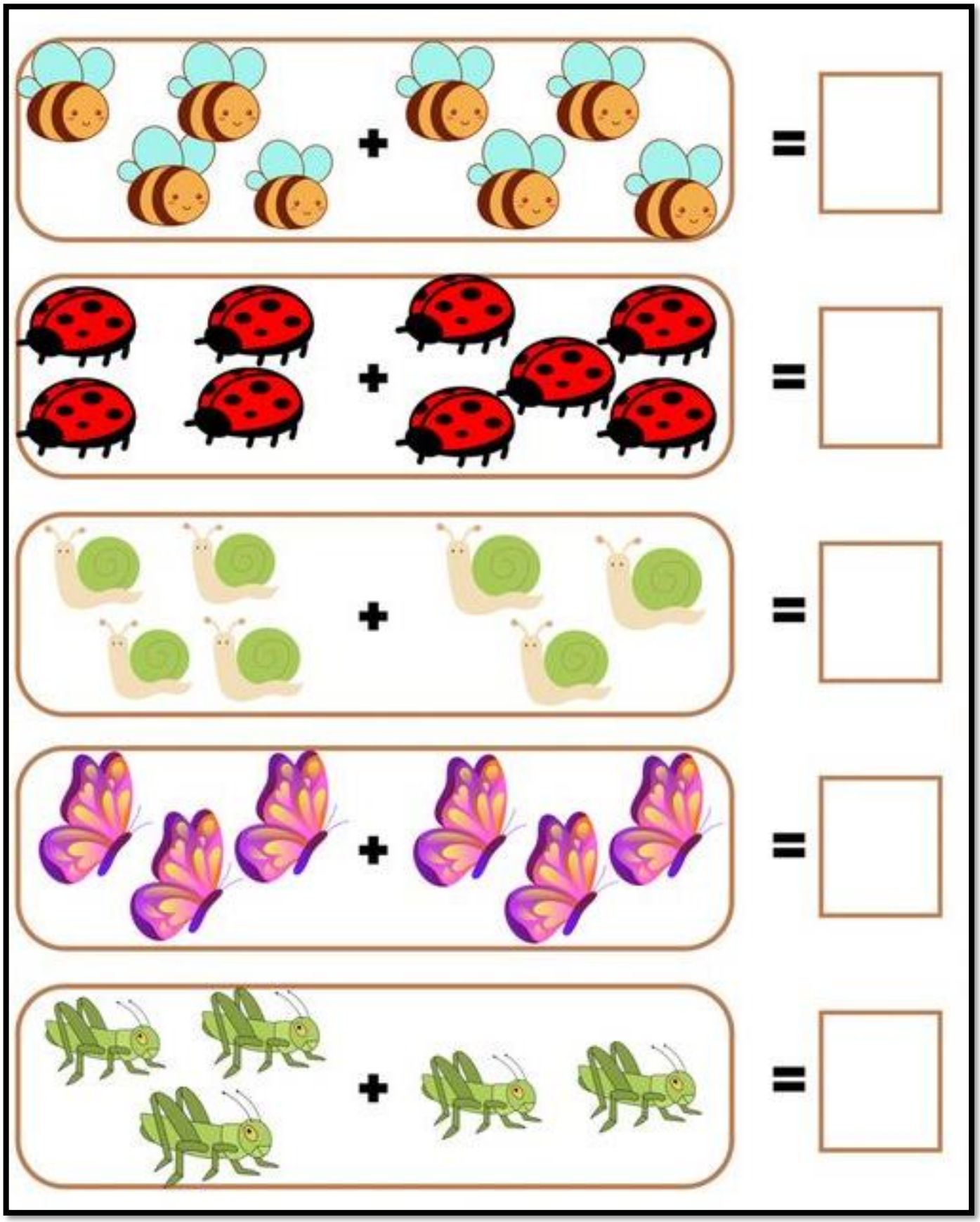

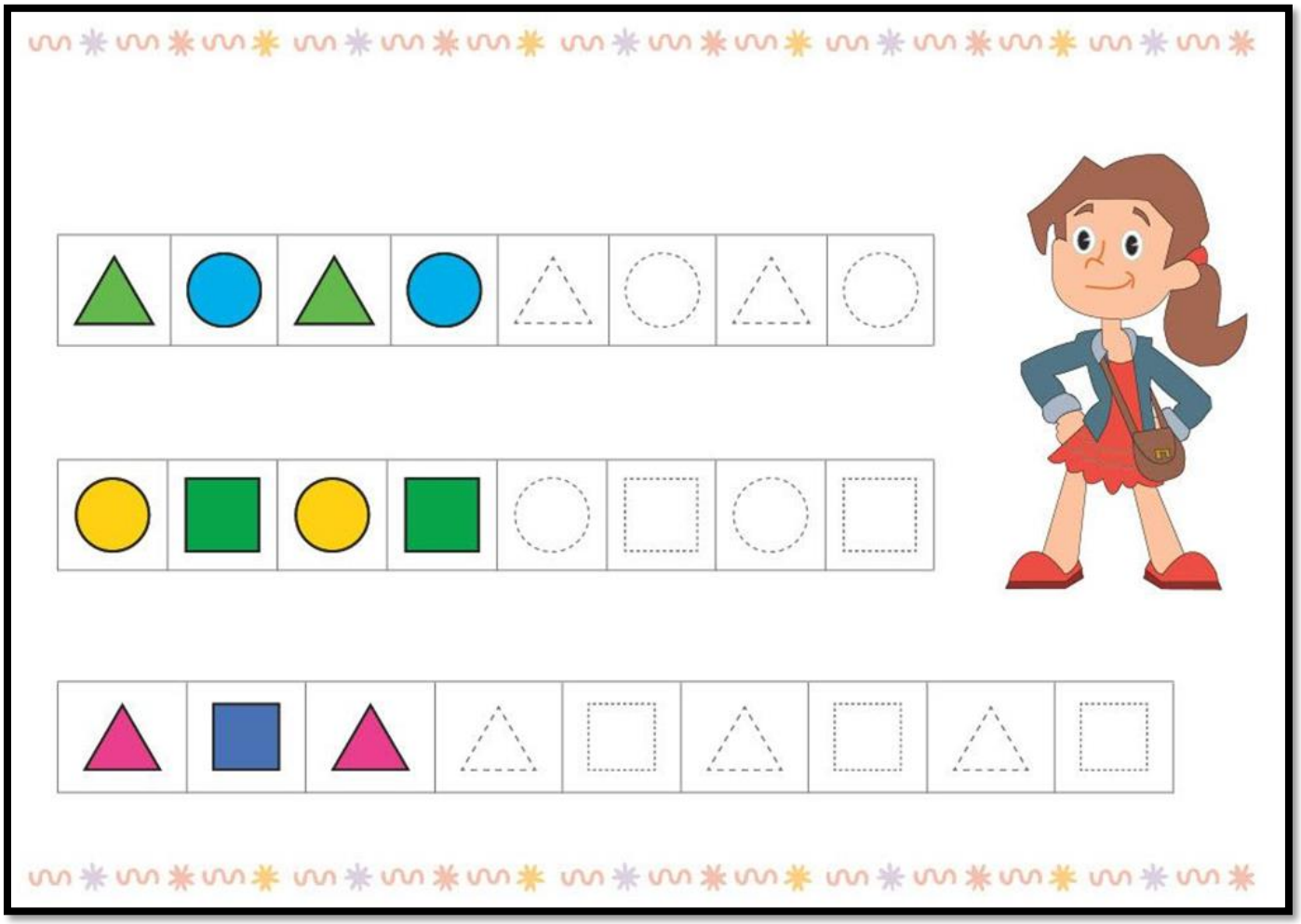

Hæfniviðmið

- Skrifa tölurnar 1 – 20
- Tengir saman fjölda og tölustafi
- Raðað misháum tölum í rétta röð
- Samlagningar dæmi 0 – 20
- Leyst frádrátt 0 – 10
- Þekki ferning, hring og þríhyrning
- Haldið áfram með einföld mynstur
- Flokkað mismunandi lit og lögun