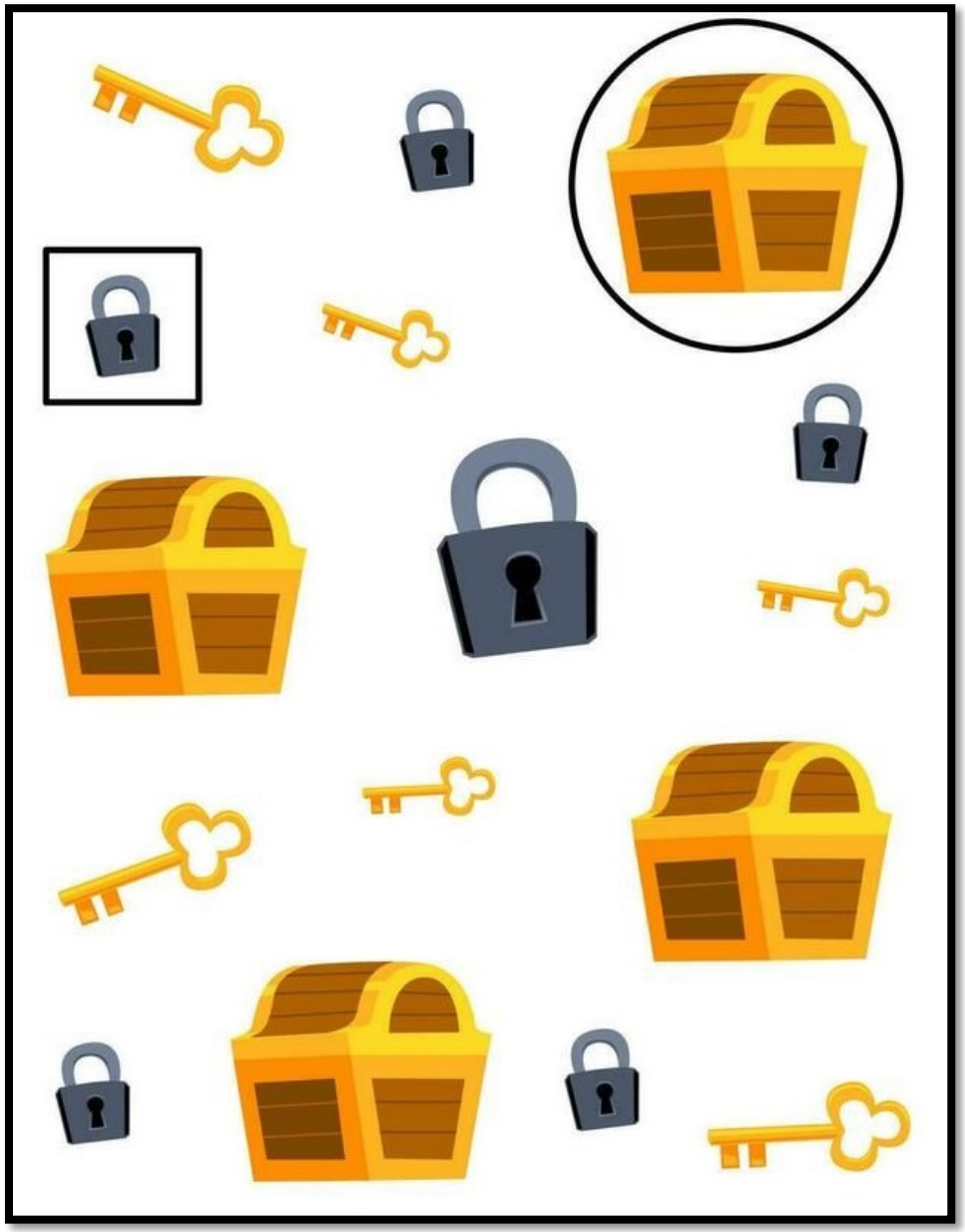

Finndu sömu stærð af lykli og lás

Stærðfræði
73

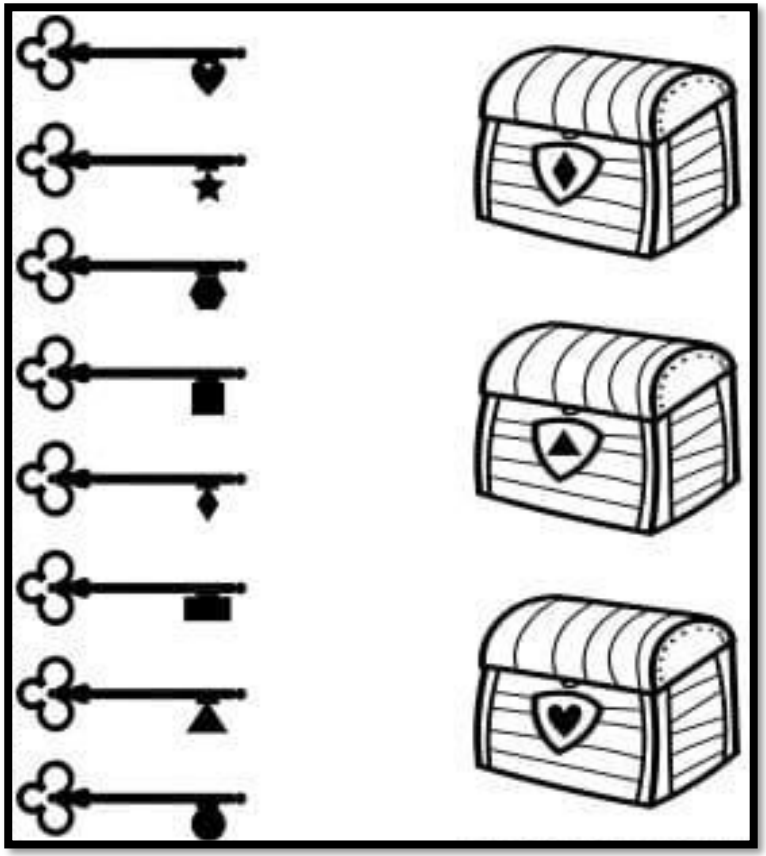

Nafn: _____

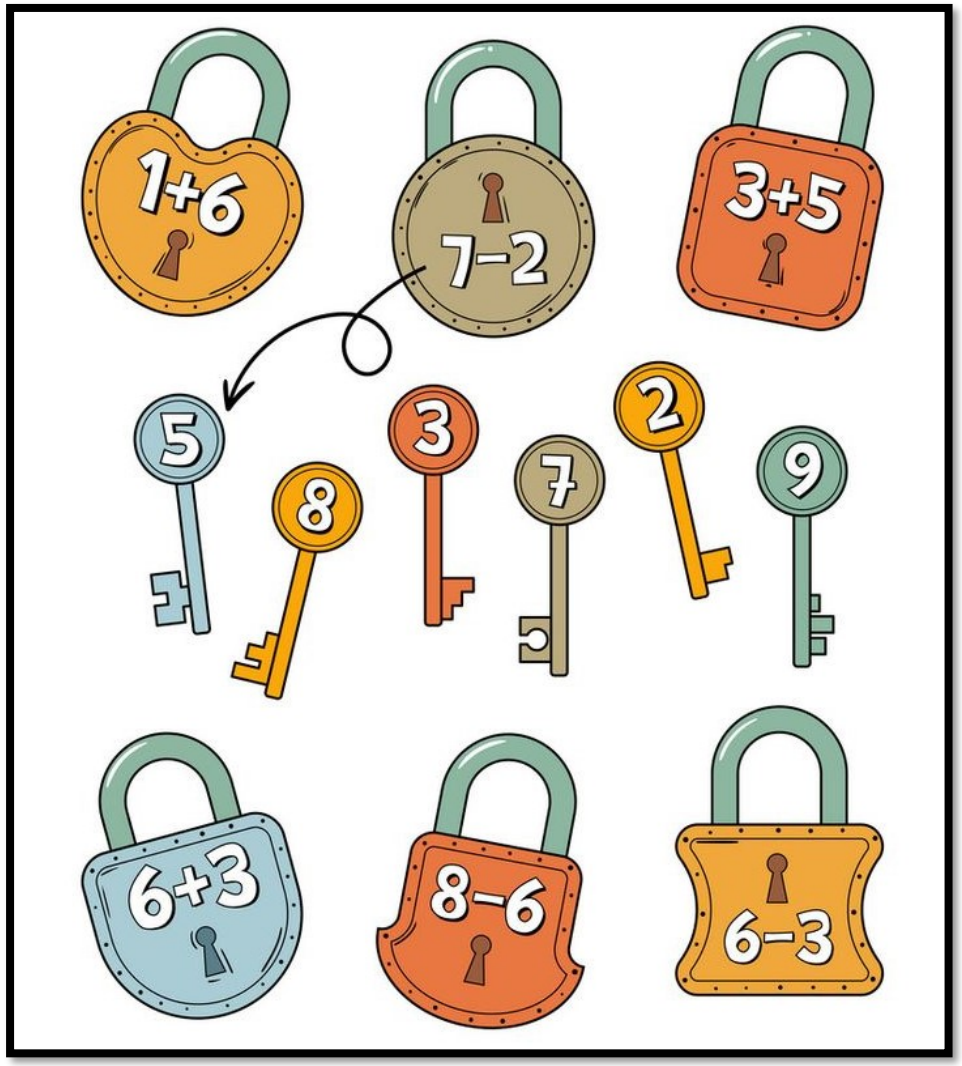
1+6
7−2
3+5
5
8
3
7
2
9
6+3
8−6
6−3

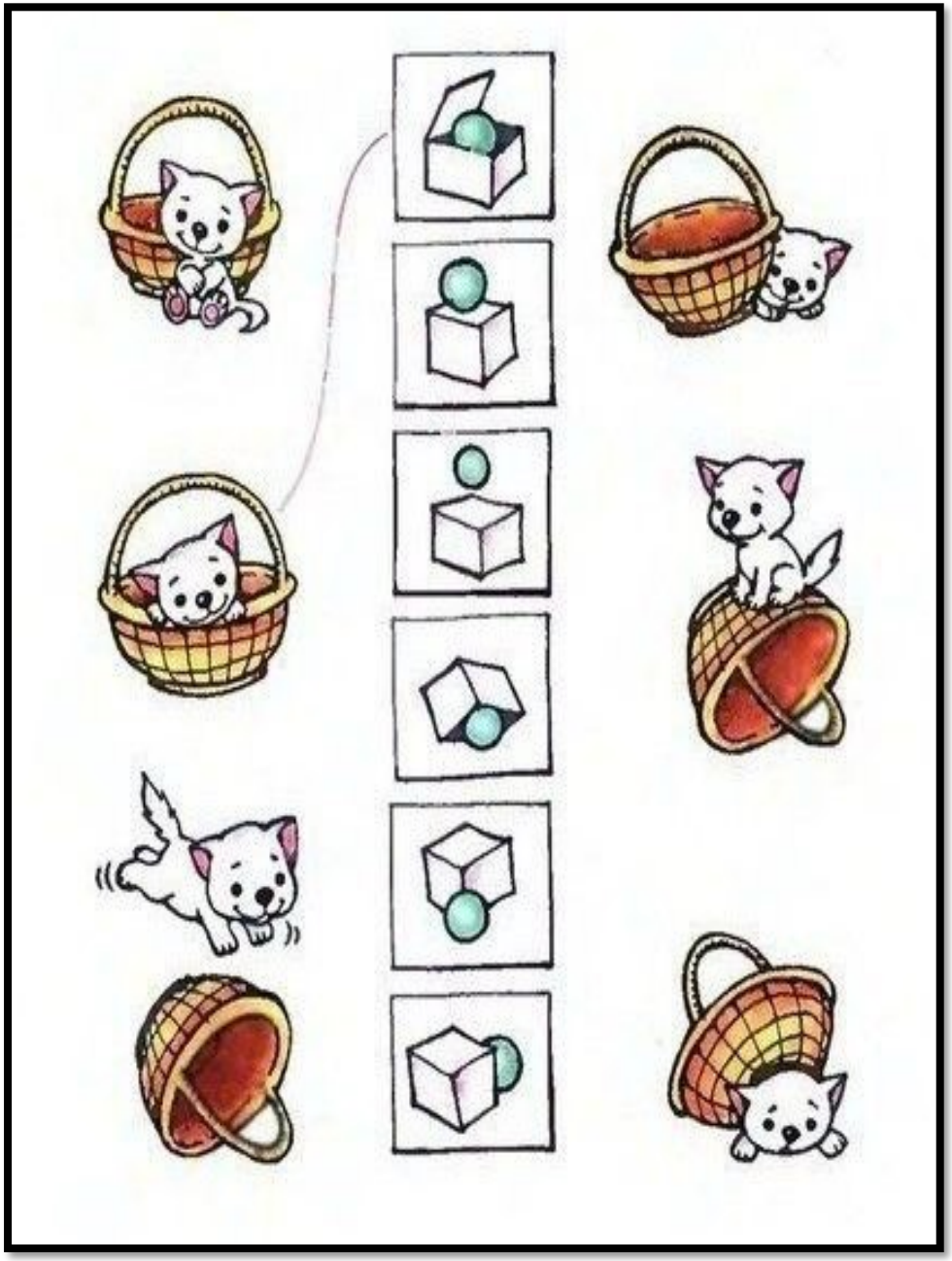

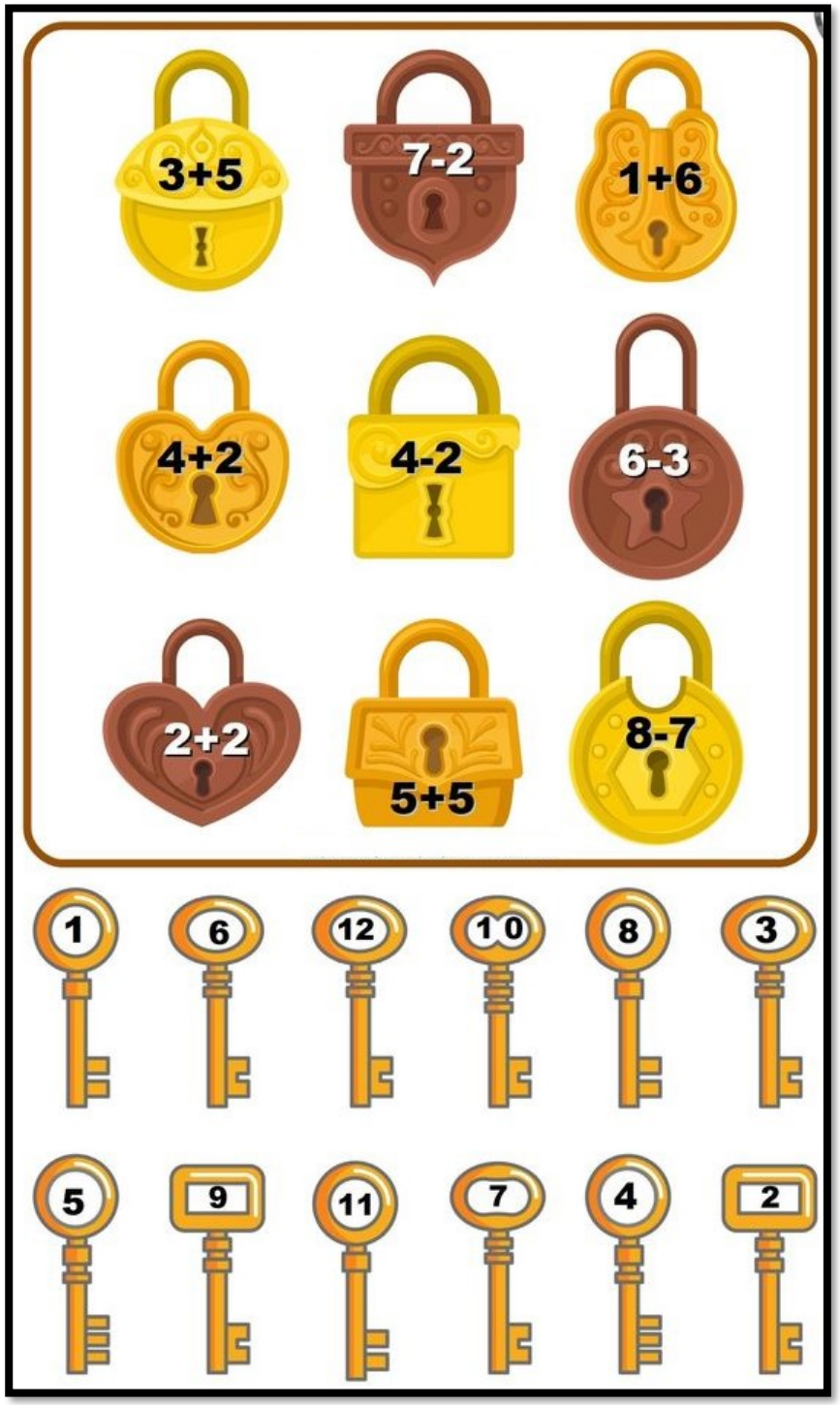
3+5
7-2
1+6
4+2
4-2
6-3
2+2
5+5
8-7
1
6
12
10
8
3
5
9
11
7
4
2

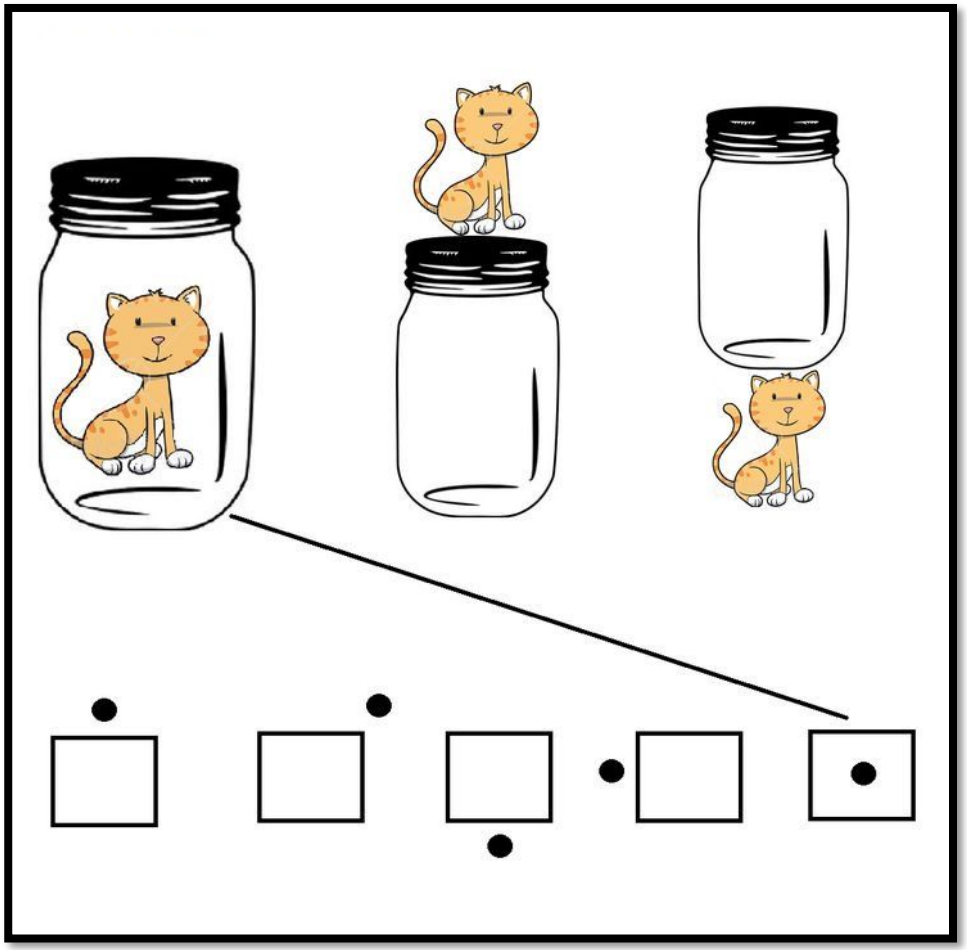

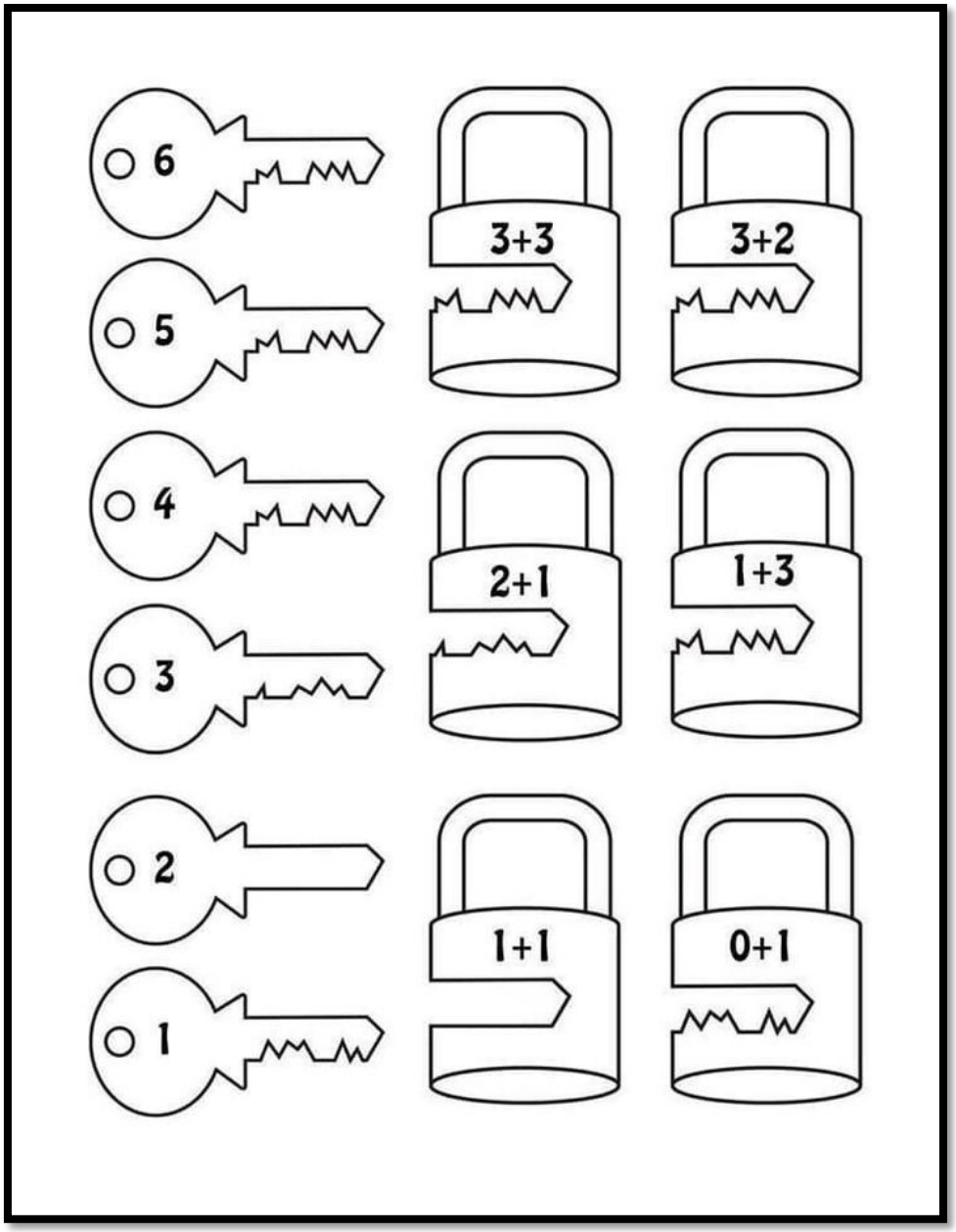
6
5
4
3
2
1

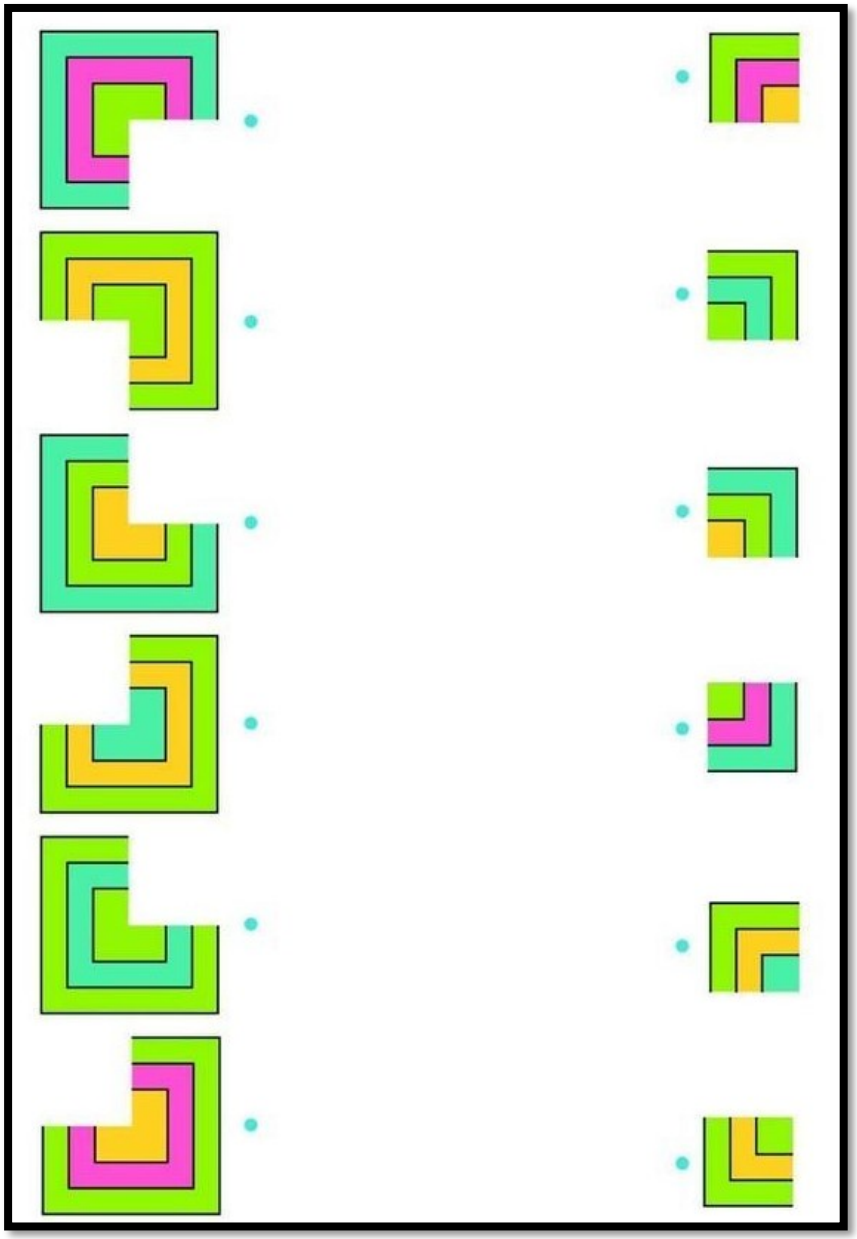

3+3
3+2
2+1
1+3
1+1
0+1