







Stærðfræði







80

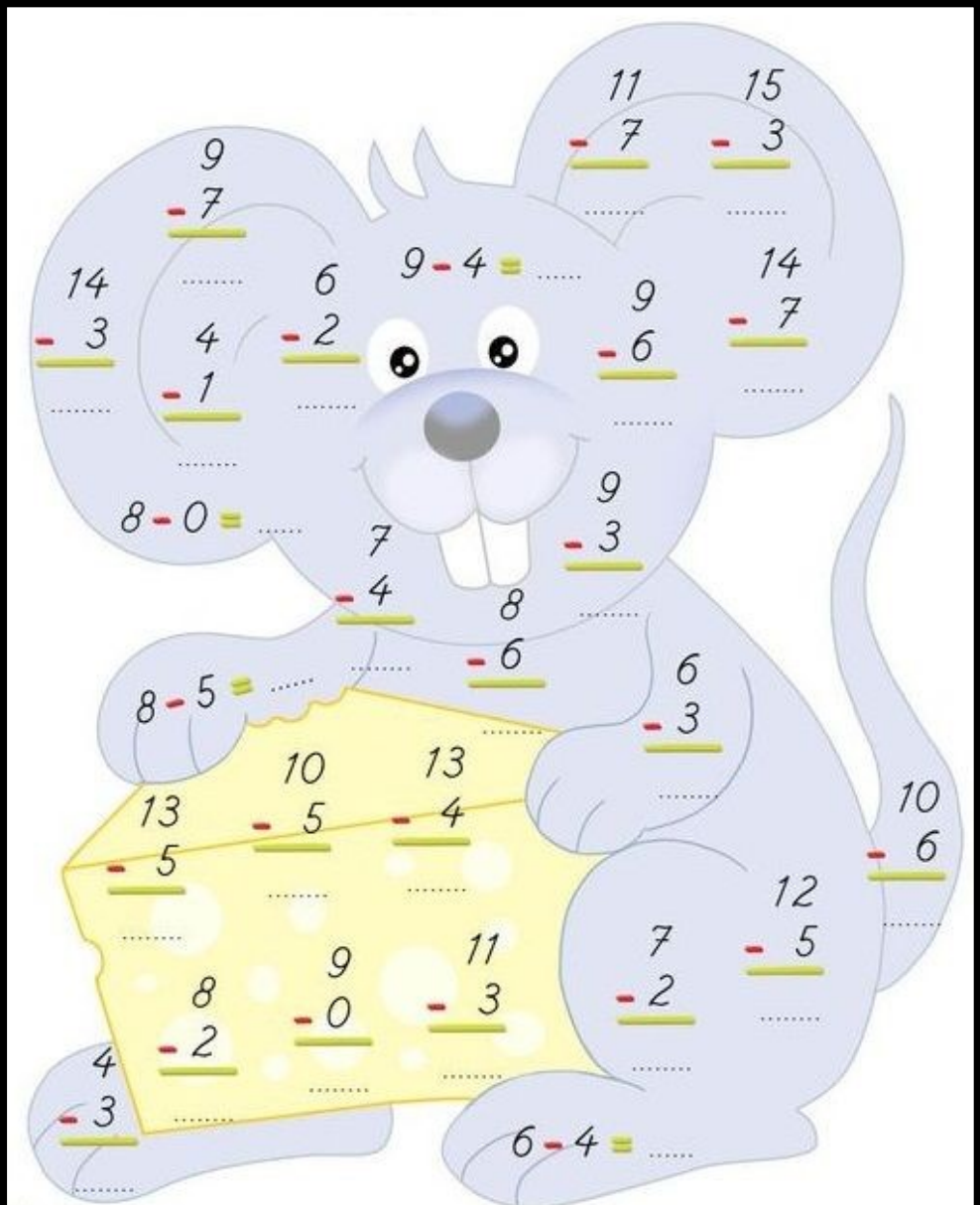
Finndu dótið sem þau eru að leita að
og
merktu við

	<input type="text"/>		<input type="text"/>		<input type="text"/>
	<input type="text"/>		<input type="text"/>		<input type="text"/>



Nafn: _____



$0 + _ = 10$  10 1 0	$1 + _ = 10$  8 9 10
$2 + _ = 10$  7 9 8	$3 + _ = 10$  6 8 7
$4 + _ = 10$  6 5 7	$5 + _ = 10$  6 5 4





Subtraction problems on the rabbit and cheese:

- Top left ear: $9 - 7 = \dots$
- Top right ear: $11 - 7 = \dots$ and $15 - 3 = \dots$
- Left side of head: $14 - 3 = \dots$
- Inside left ear: $4 - 1 = \dots$
- Between ears: $6 - 2 = \dots$ and $9 - 4 = \dots$
- Right side of head: $9 - 6 = \dots$ and $14 - 7 = \dots$
- Bottom of head: $8 - 0 = \dots$
- Left side of face: $7 - 4 = \dots$
- Right side of face: $9 - 3 = \dots$
- Left paw: $8 - 5 = \dots$
- Right paw: $8 - 6 = \dots$
- Top of cheese: $10 - 5 = \dots$ and $13 - 4 = \dots$
- Left side of cheese: $13 - 5 = \dots$
- Right side of cheese: $6 - 3 = \dots$
- Bottom of cheese: $8 - 2 = \dots$, $9 - 0 = \dots$, and $11 - 3 = \dots$
- Bottom left of rabbit: $4 - 3 = \dots$
- Bottom right of rabbit: $7 - 2 = \dots$, $12 - 5 = \dots$, and $10 - 6 = \dots$
- Bottom of rabbit: $6 - 4 = \dots$

Hvað er í pakkanum



Finndu dýrin sem þau eru
að leita að
og merktu við



8	9	10
$0 + 8$	$1 + 8$	$1 + 9$
$\square + 7$	$\square + 7$	$2 + \square$
$2 + \square$	$3 + \square$	$\square + 7$
$\square + 5$	$\square + 5$	$\square + 6$
$4 + \square$	$\square + 4$	$5 + \square$
$\square + 3$	$6 + \square$	$6 + \square$
$6 + \square$	$\square + 2$	$\square + 3$
$\square + 1$	$8 + \square$	$8 + \square$